What Time Is It?

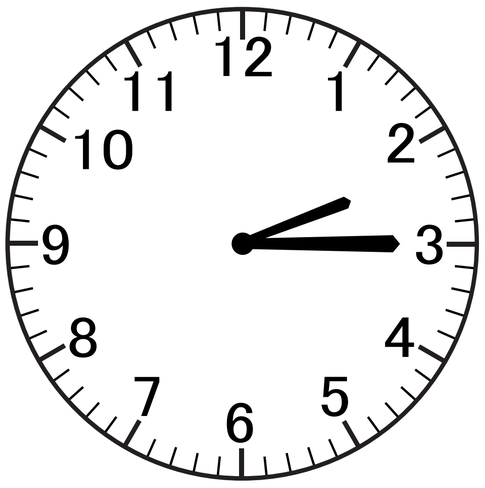

Look at each clock and cross out the correct time from the choices.

- 2.15
- 2.45
- 2.30

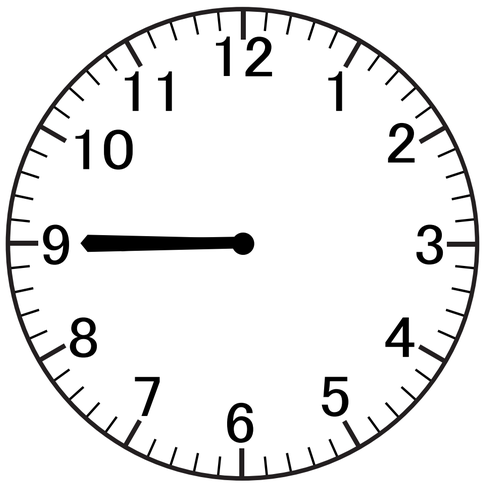

- 9.45
- 9.30
- 9.15

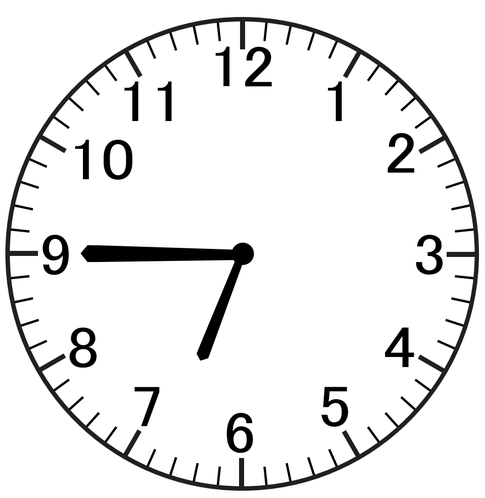

- 6.30
- 6.45
- 6.15

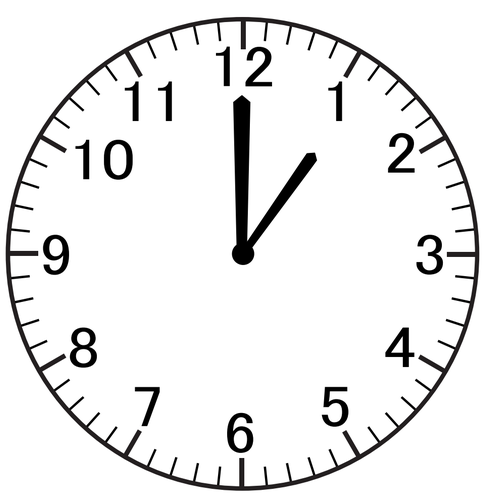

- 1.00
- 1.30
- 1.45

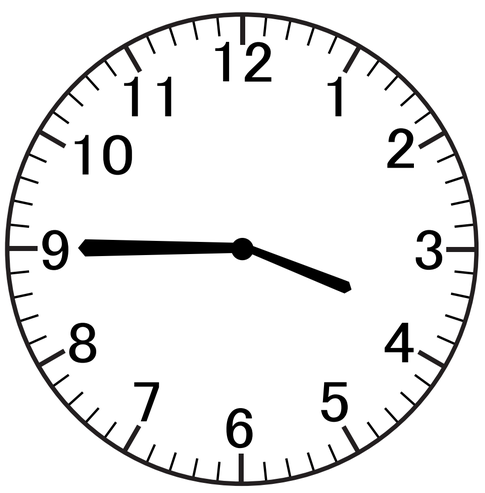

- 3.15
- 3.30
- 3.45

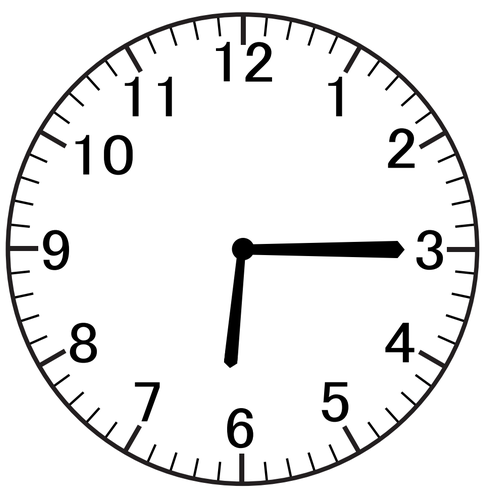

- 6.15
- 6.30
- 6.45