Non Standard Units

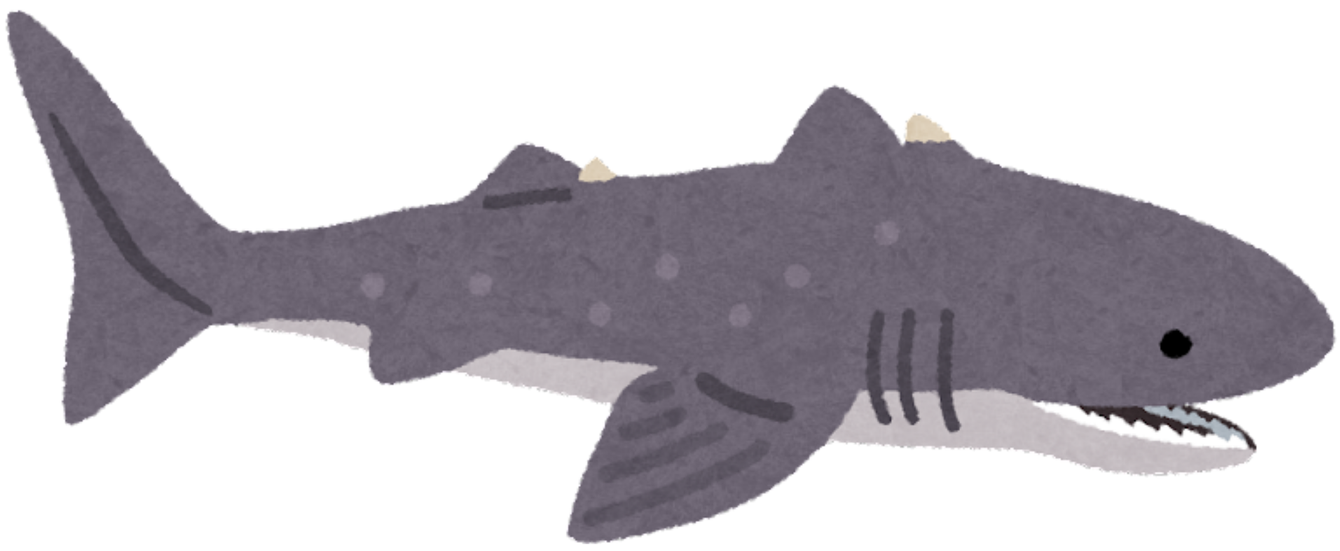

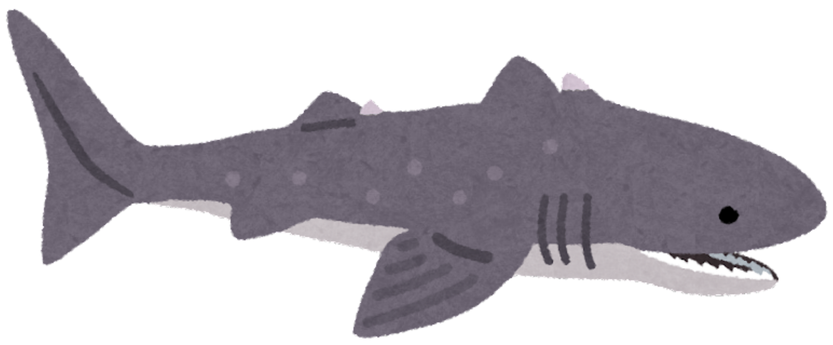

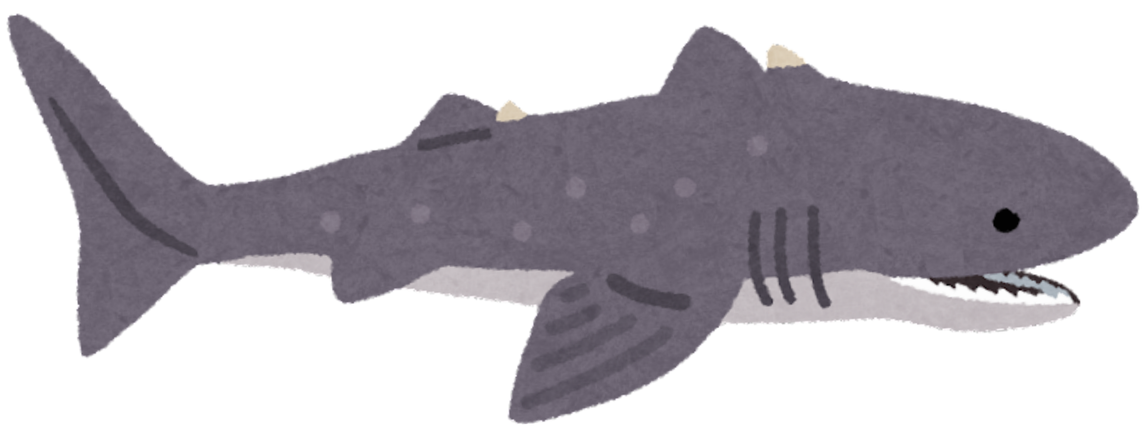

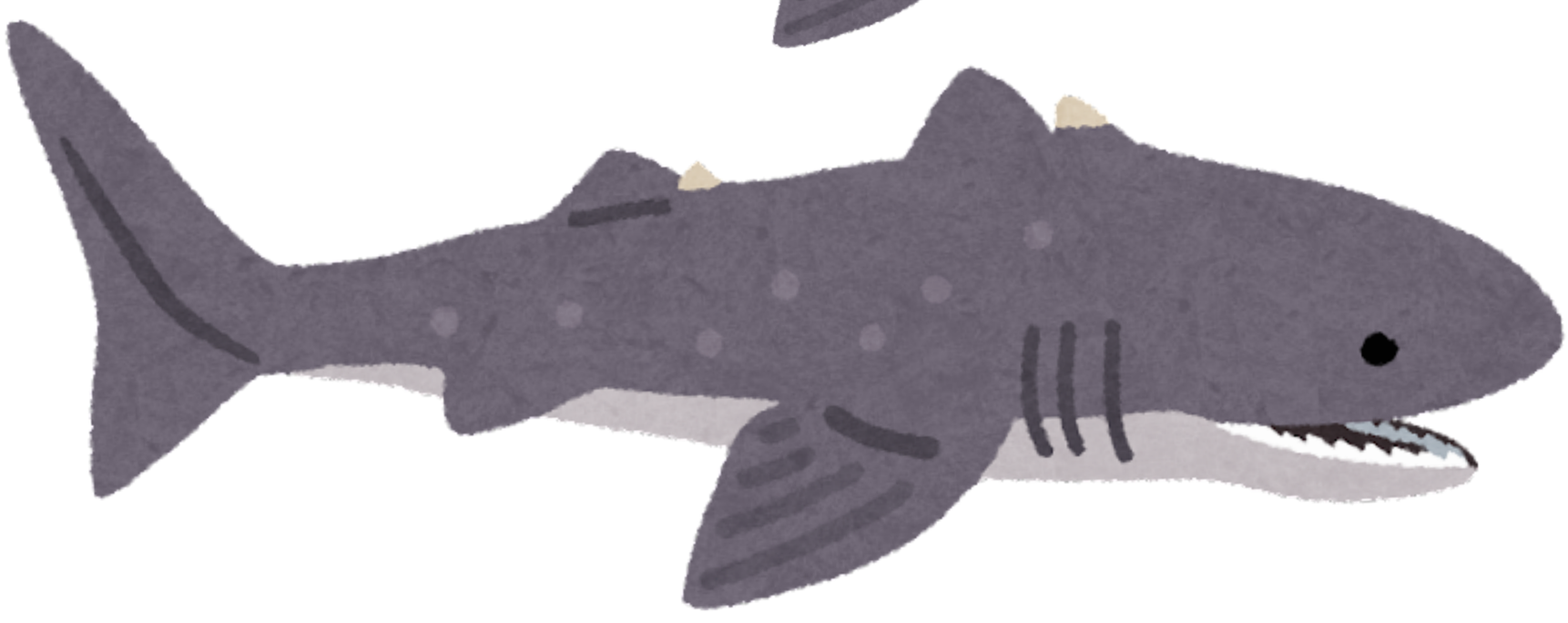

Cut out the number blocks, measure the length of each shark, and write the number in the box.

1	2	3	4	5	6	7	8	9	10