Adding Doubles +1

Count the animals, add them together, and write the answer in the box.

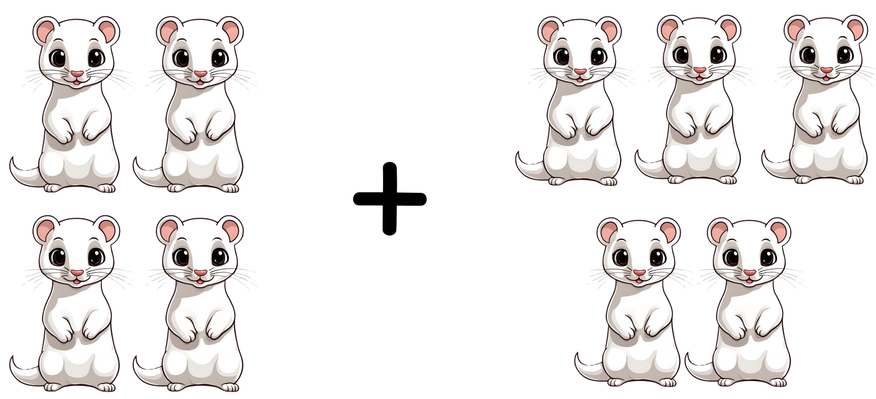

__ + __ = __

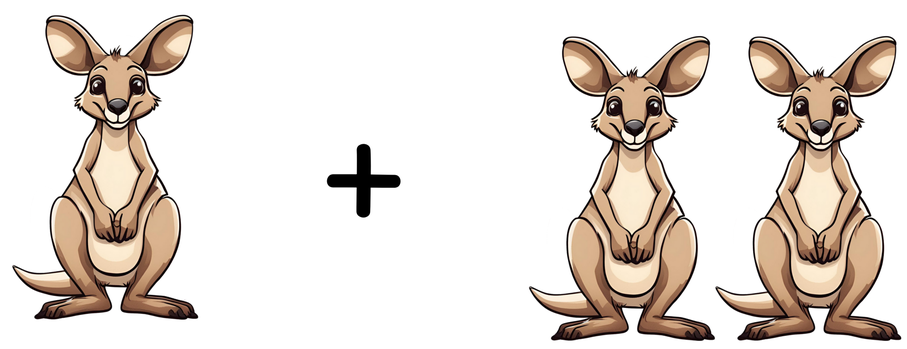

__ + __ = __

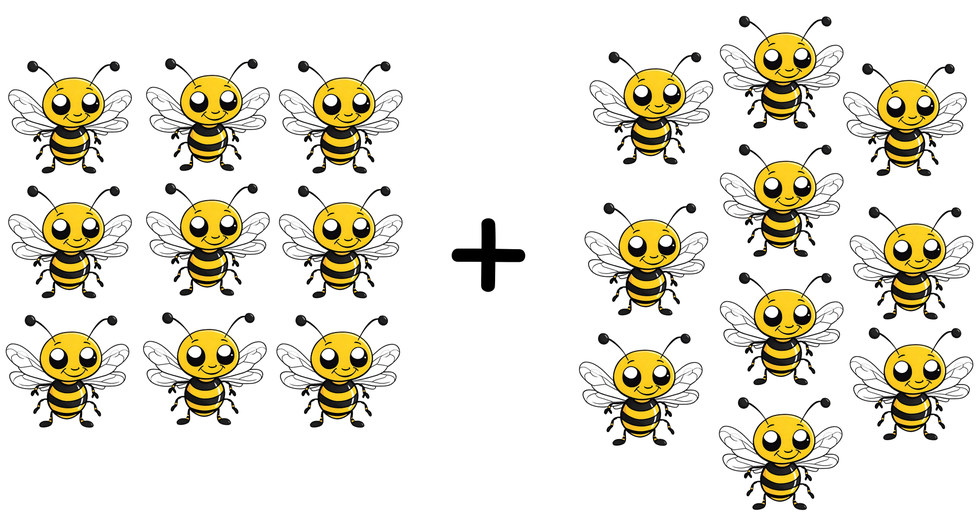

__ + __ = __

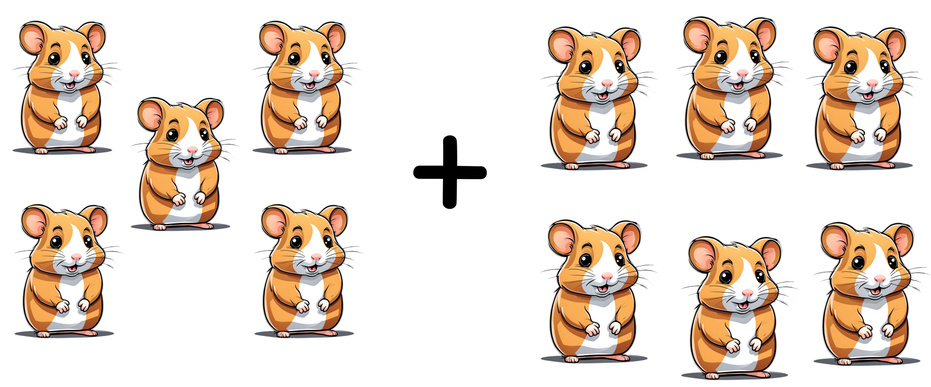

__ + __ = __

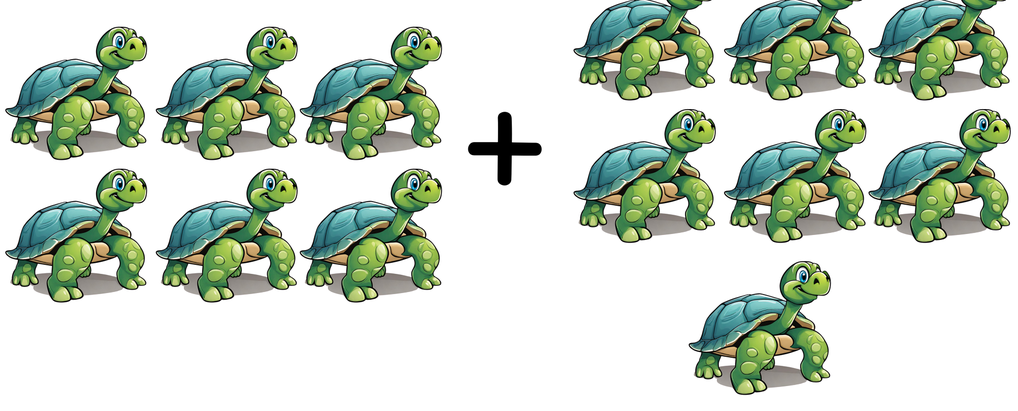

__ + __ = __

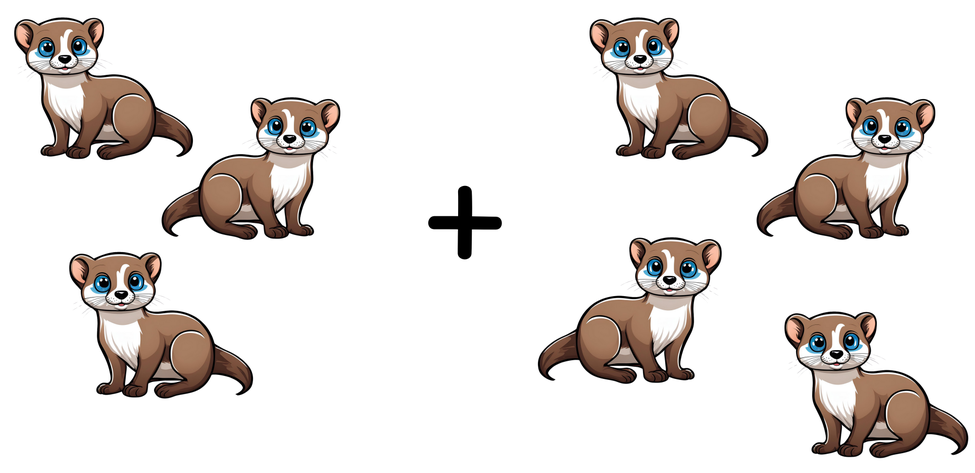

__ + __ = __