Adding Doubles +1

Count the animals, add them together, and write the answer in the box.

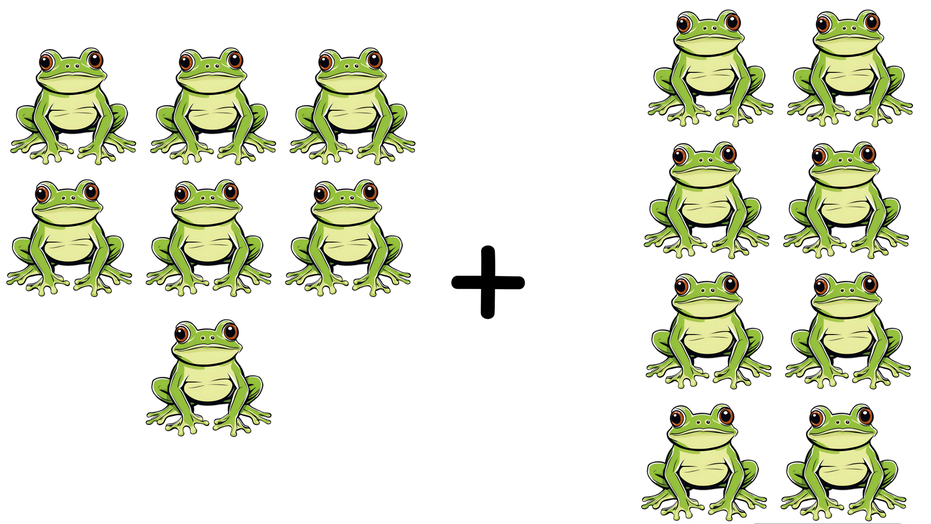

7 + 8 = ☐

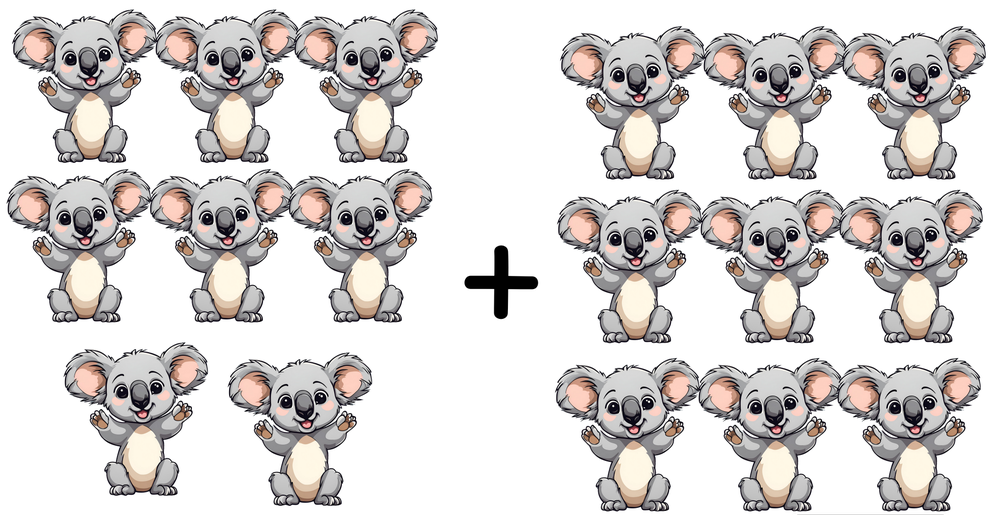

8 + 9 = ☐

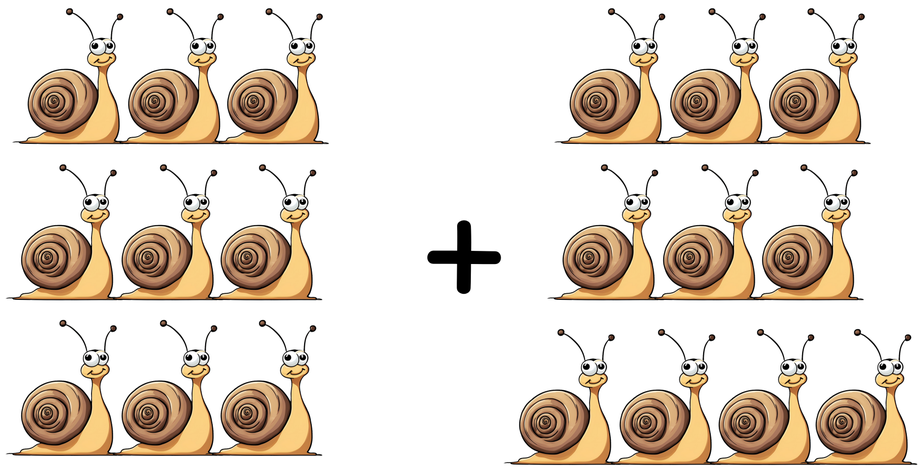

9 + 10 = ☐

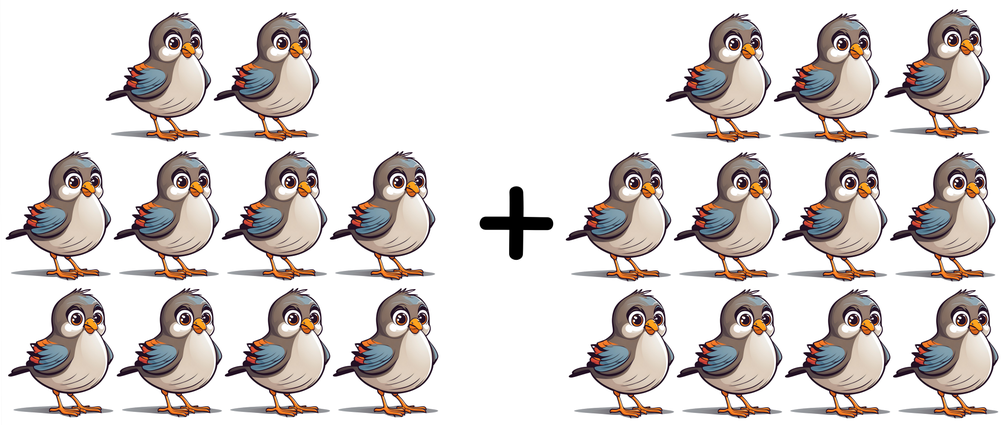

10 + 11 = ☐

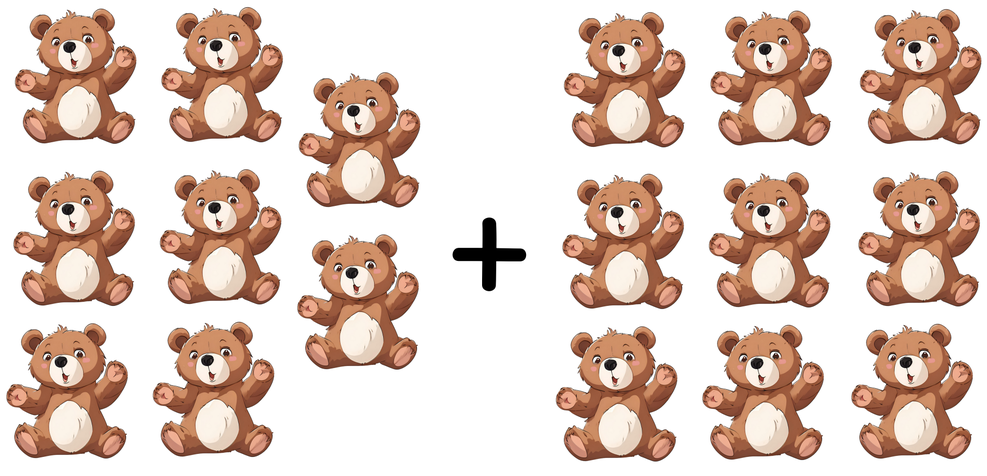

☐ + ☐ = ☐

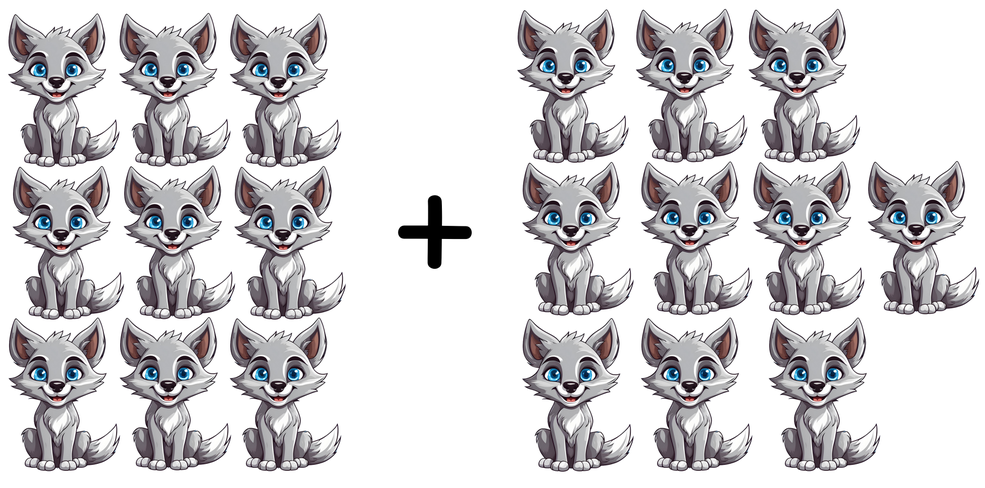

☐ + ☐ = ☐