



Adding Doubles + 1


Count the animals, add them together, and write the answer in the box.




$$\boxed{1} + \boxed{2} = \boxed{}$$




$$\boxed{2} + \boxed{3} = \boxed{}$$




$$\boxed{3} + \boxed{4} = \boxed{}$$



$$\boxed{4} + \boxed{5} = \boxed{}$$



$$\boxed{5} + \boxed{6} = \boxed{}$$



$$\boxed{6} + \boxed{7} = \boxed{}$$

