Subtraction

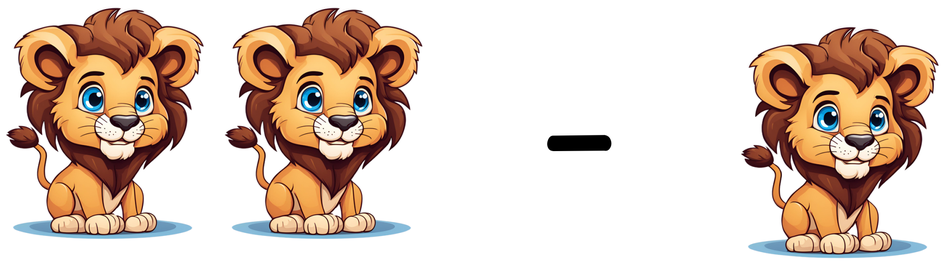

Count the animals. Then, write the subtraction sentence in the boxes using the numbers you see.

2 - 1 = 1

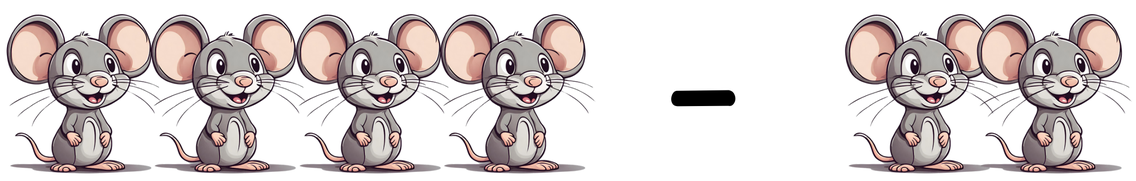

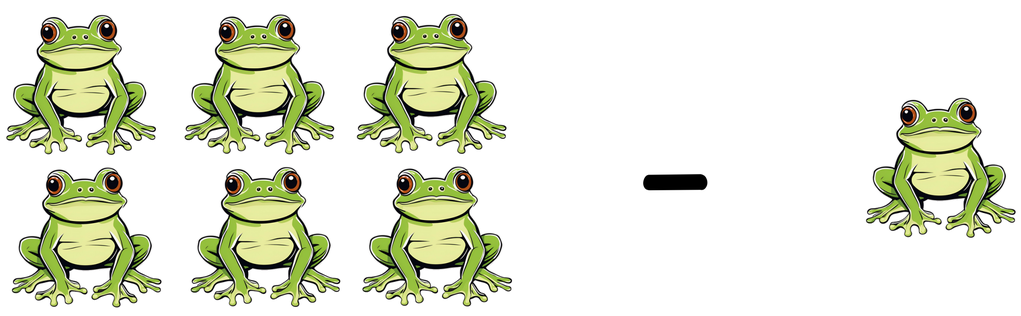

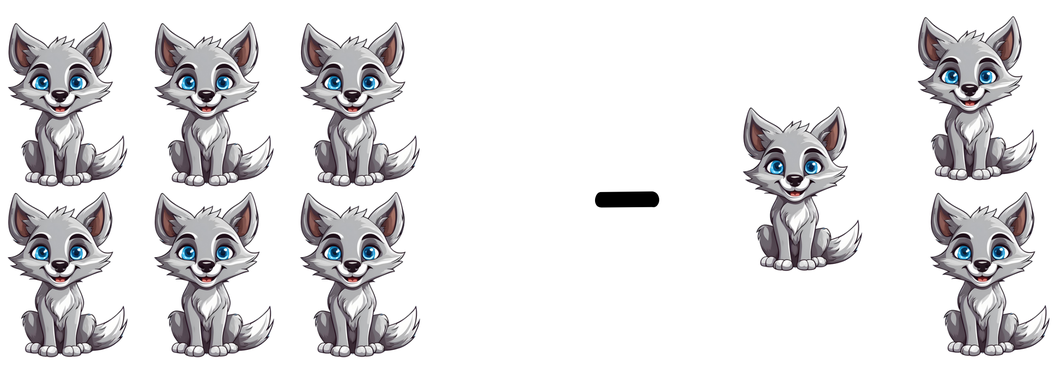

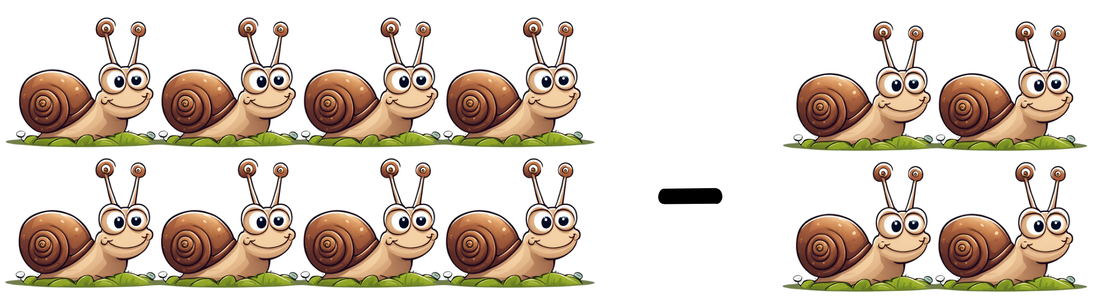

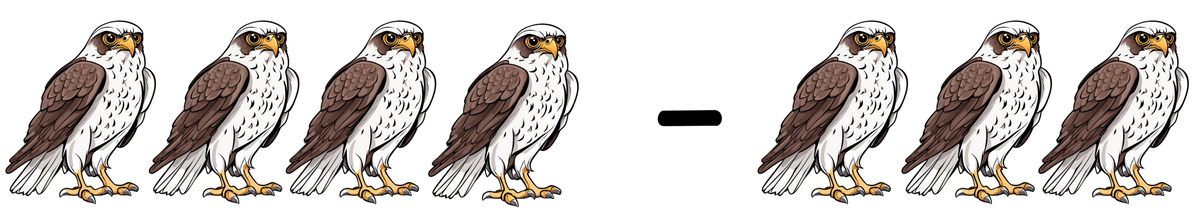

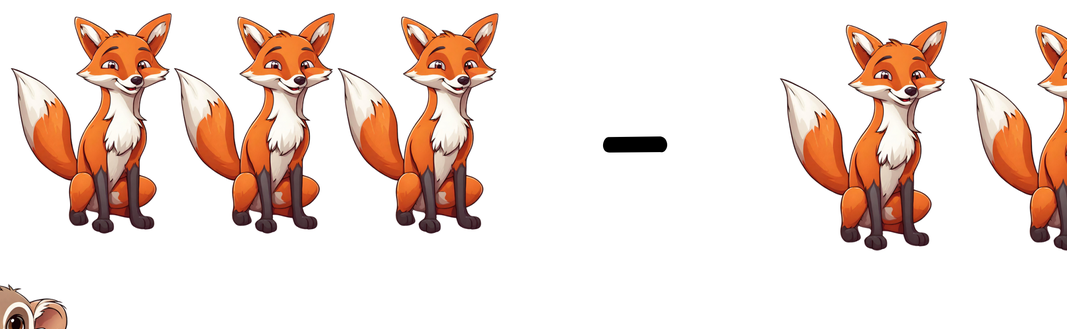