Subtraction

Count the animals and write the total in the first box, then write the result in the last box.

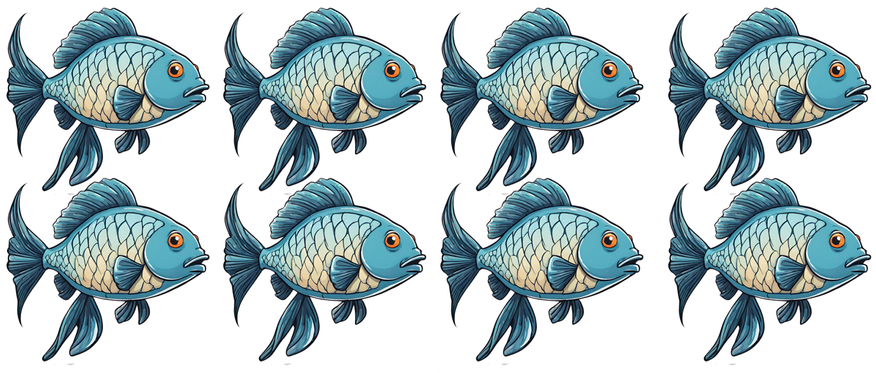

☐ - 7 = ☐

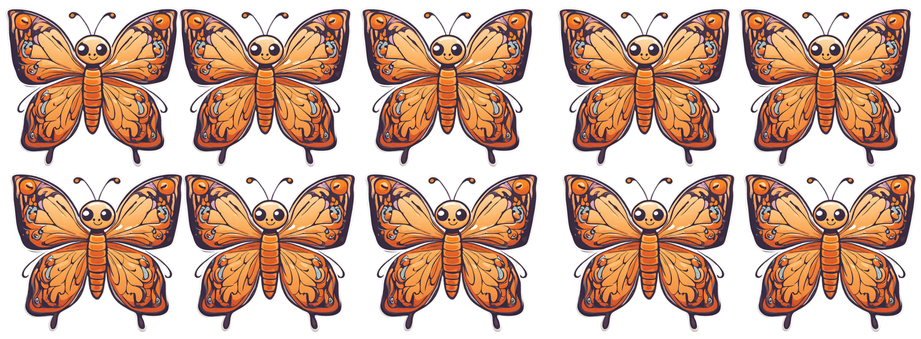

☐ - 6 = ☐

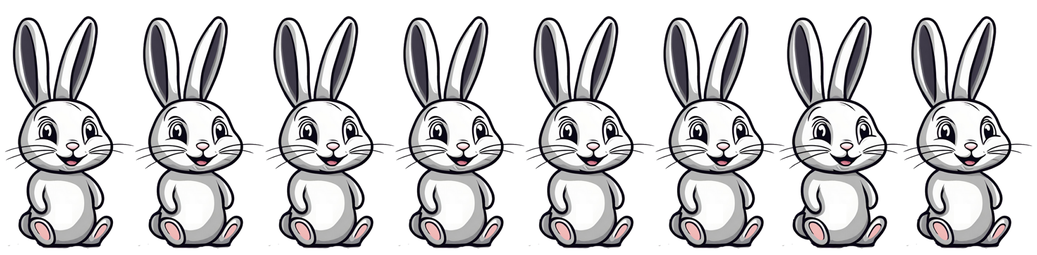

☐ - 1 = ☐

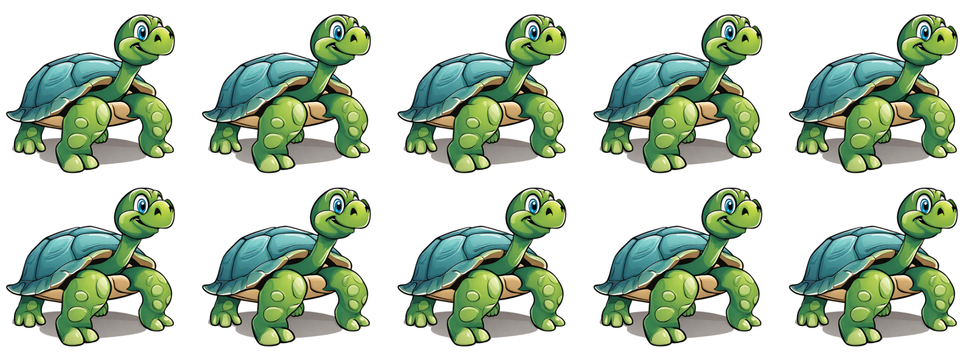

☐ - 3 = ☐

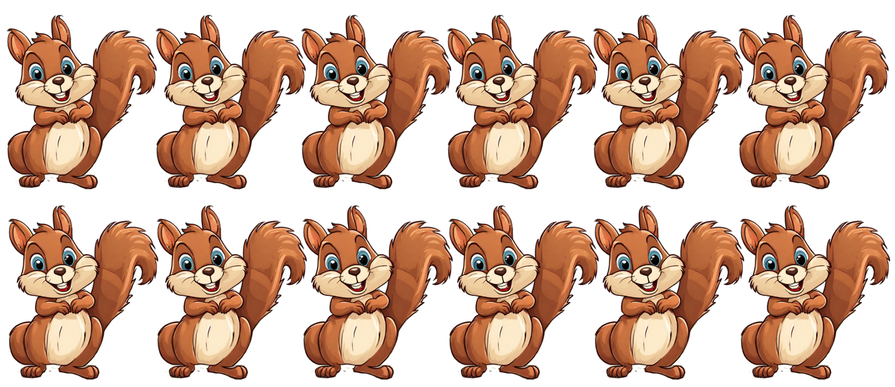

☐ - 9 = ☐

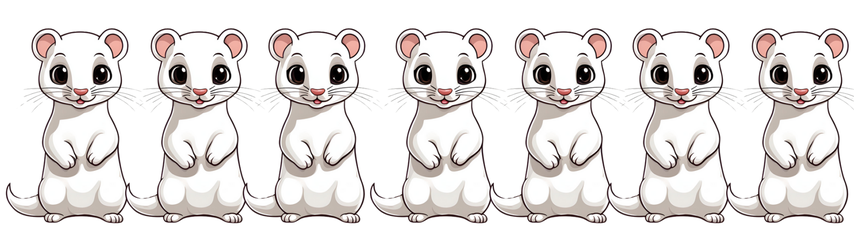

☐ - 2 = ☐