Subtraction

Count the animals, subtract the number shown, and write the result in the box.

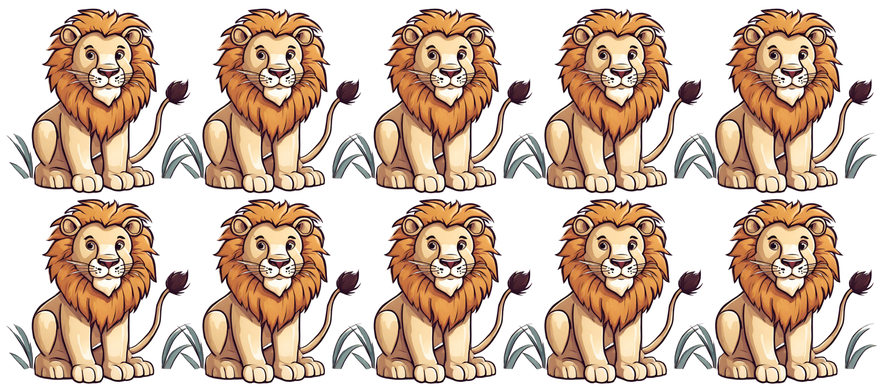

- 6 = ☐

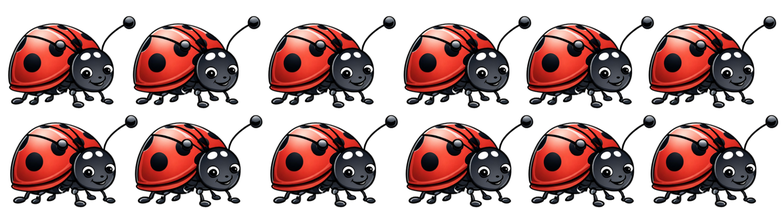

- 9 = ☐

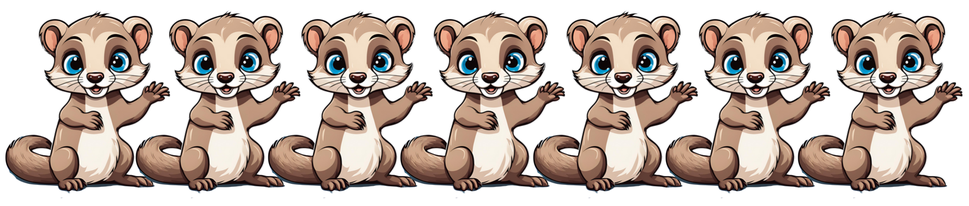

- 4 = ☐

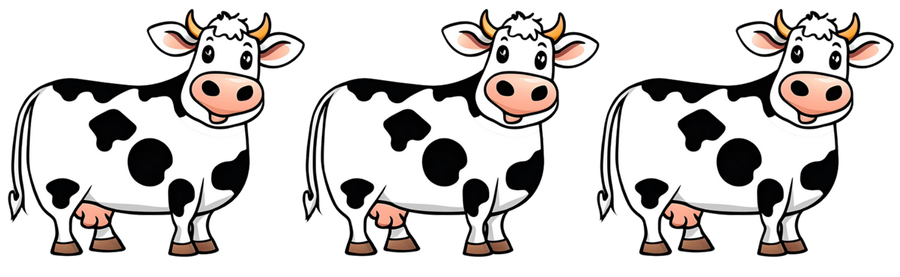

- 2 = ☐

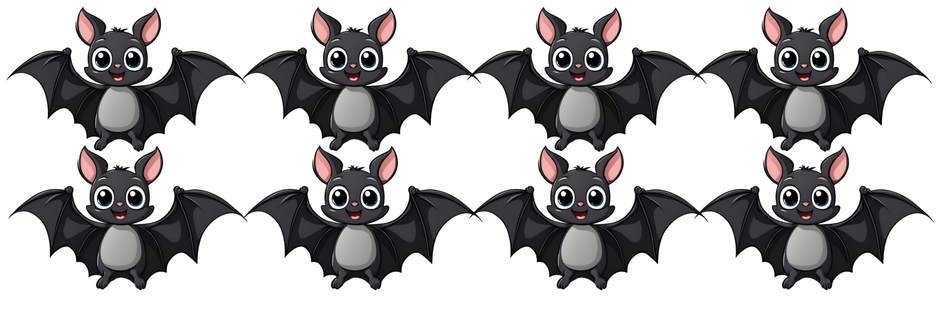

- 7 = ☐

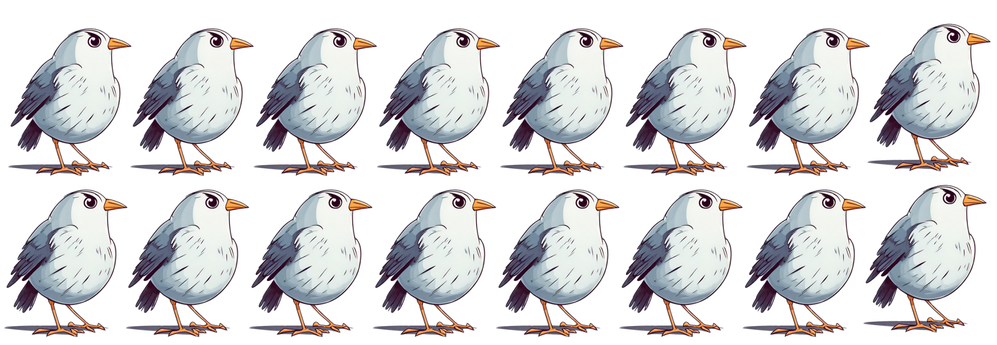

- 5 = ☐

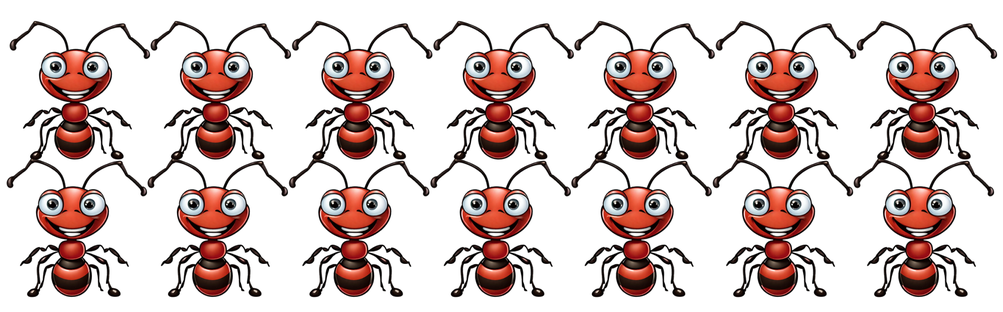

- 3 = ☐

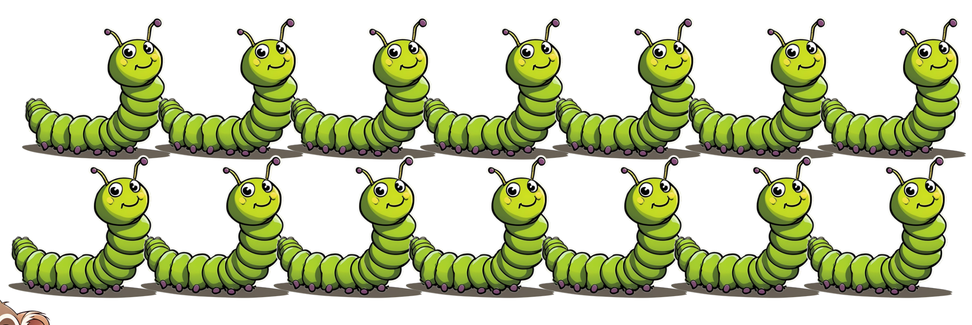

- 8 = ☐