Subtracting with Number Lines

Draw the hops on the number line and solve the math sentence. The animals show where to start!

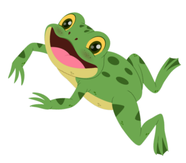

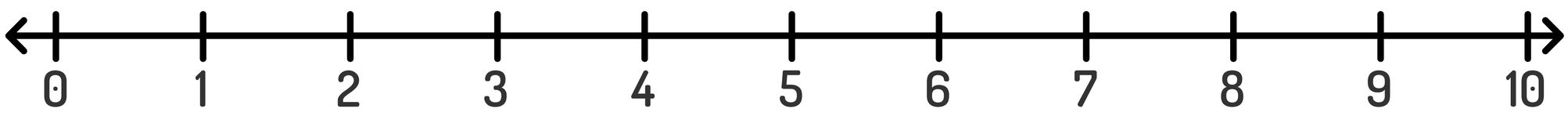

3 - 2 = ☐

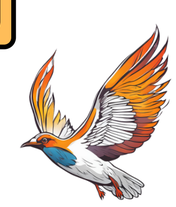

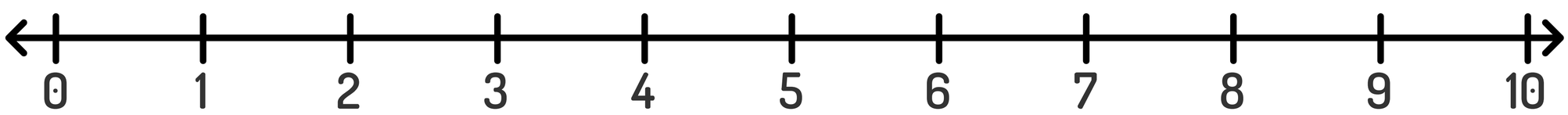

6 - 5 = ☐

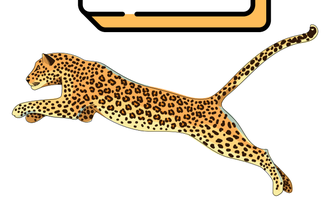

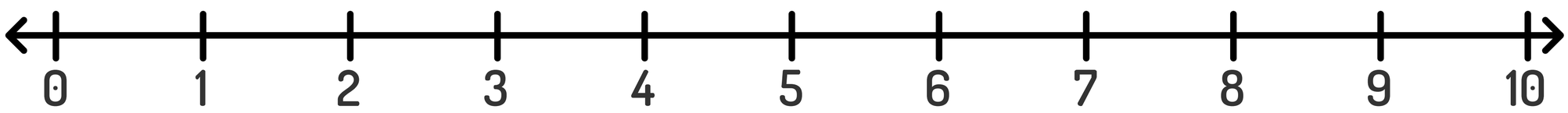

5 - 3 = ☐

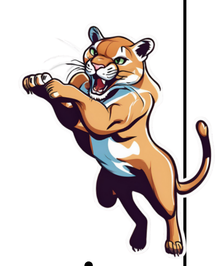

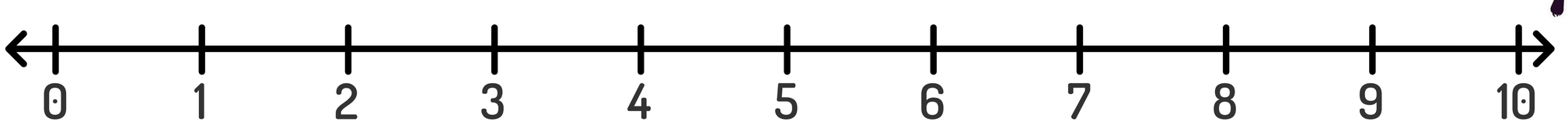

10 - 9 = ☐

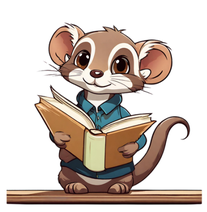

Subtracting with Number Lines

Draw the hops on the number line and solve the math sentence. The animals show where to start!

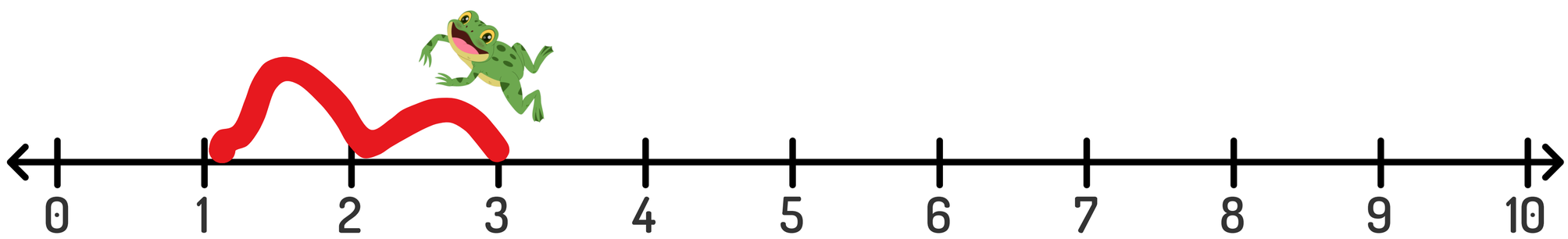

3 - 2 = 1

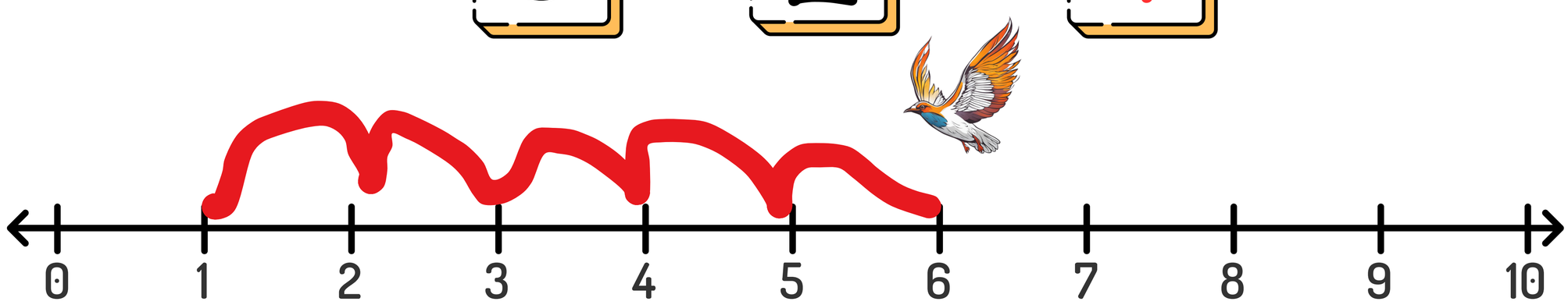

6 - 5 = 1

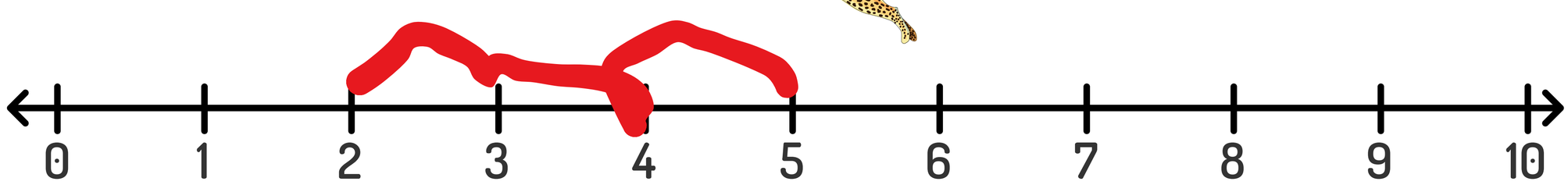

5 - 3 = 2

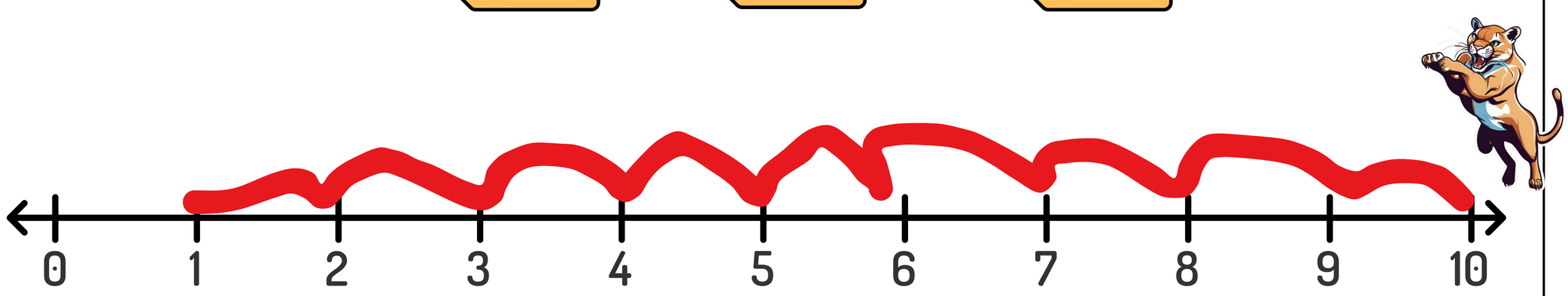

10 - 9 = 1