Vertical Addition

Add the numbers in each column, write the sum below the line.

$$\begin{array}{r} 5 \\ +\ 7 \\ \hline \end{array}$$

$$\begin{array}{r} 7 \\ +\ 7 \\ \hline \end{array}$$

$$\begin{array}{r} 15 \\ +\ 5 \\ \hline \end{array}$$

$$\begin{array}{r} 11 \\ +\ 9 \\ \hline \end{array}$$

$$\begin{array}{r} 7 \\ +\ 7 \\ \hline \end{array}$$

$$\begin{array}{r} 3 \\ +\ 14 \\ \hline \end{array}$$

$$\begin{array}{r} 16 \\ +\ 3 \\ \hline \end{array}$$

$$\begin{array}{r} 12 \\ +\ 6 \\ \hline \end{array}$$

$$\begin{array}{r} 8 \\ +\ 4 \\ \hline \end{array}$$