Vertical Addition

Add the numbers in each column, write the sum below the line.

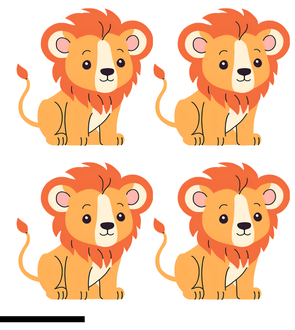

2
+ 2

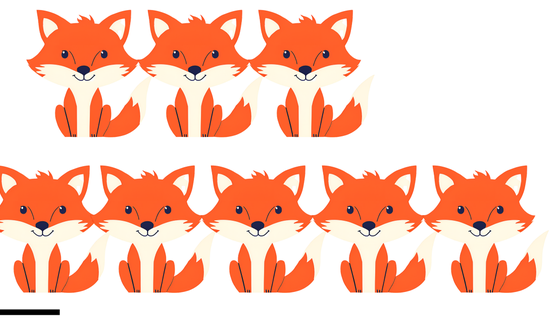

3
+ 5

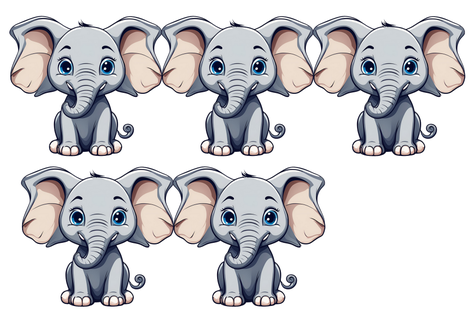

3
+ 2

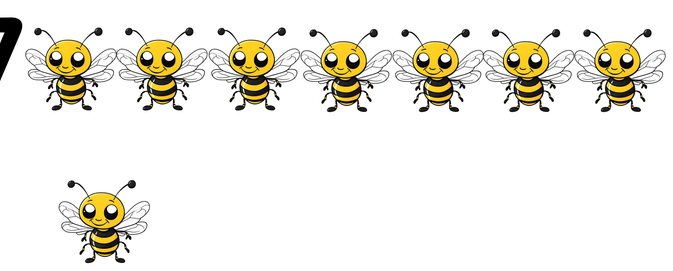

7
+ 1

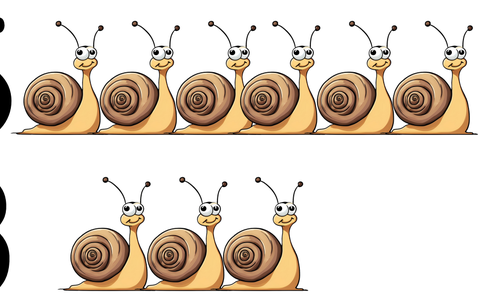

6
+ 3

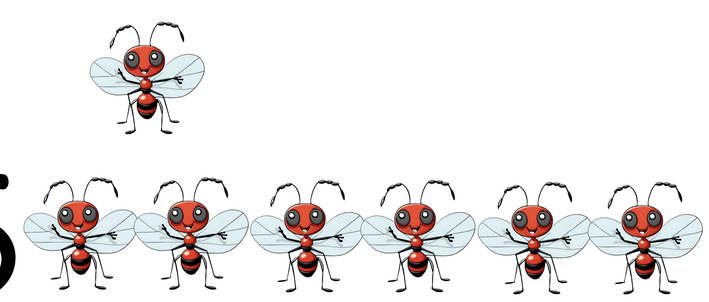

1
+ 6

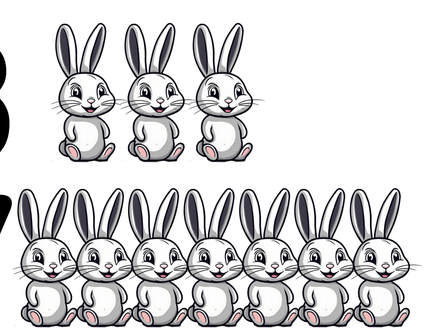

3
+ 7

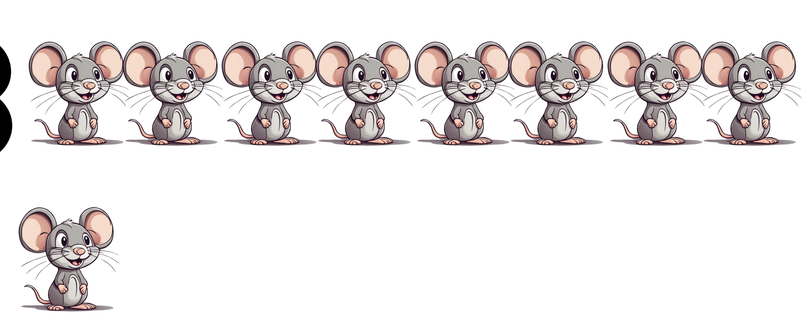

8
+ 1