Vertical Addition

Add the numbers in each column, write the sum below the line.

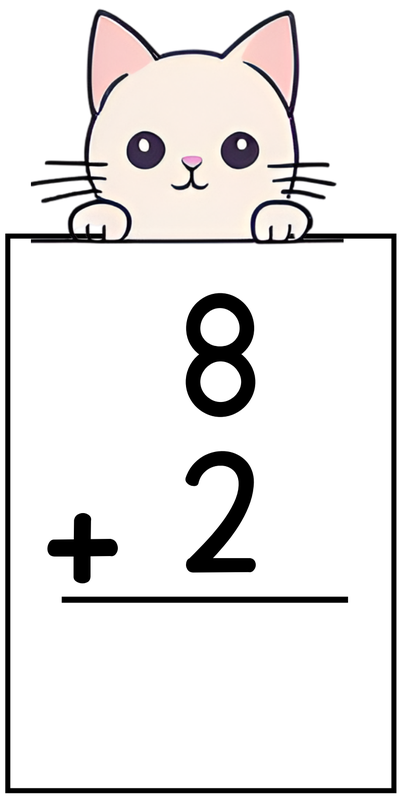

$$\begin{array}{r} 8 \\ +\ 2 \\ \hline \end{array}$$

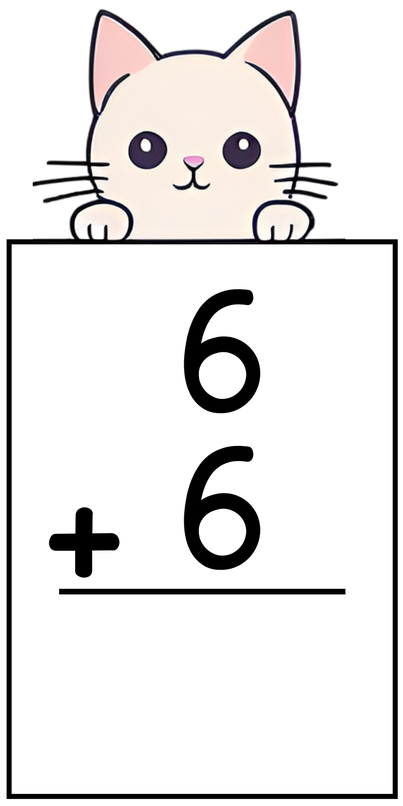

$$\begin{array}{r} 6 \\ +\ 6 \\ \hline \end{array}$$

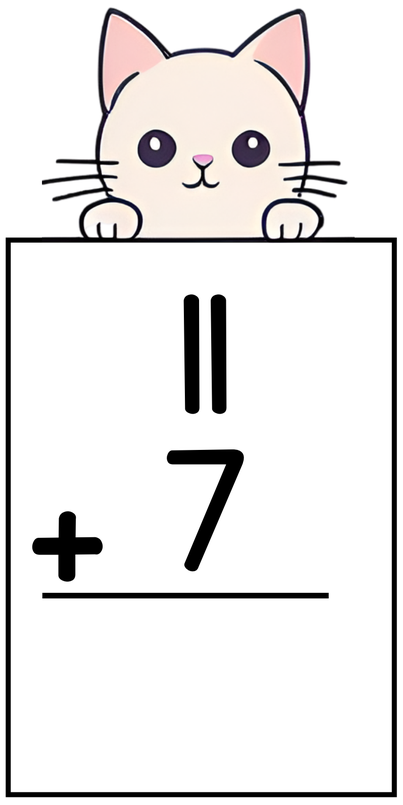

$$\begin{array}{r} 11 \\ +\ 7 \\ \hline \end{array}$$

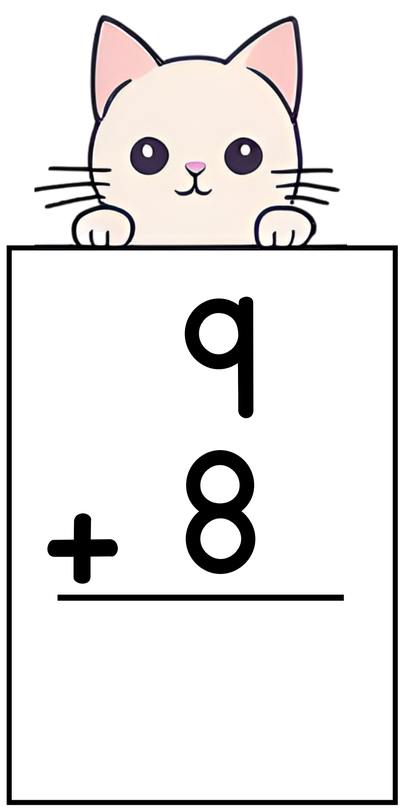

$$\begin{array}{r} 9 \\ +\ 8 \\ \hline \end{array}$$

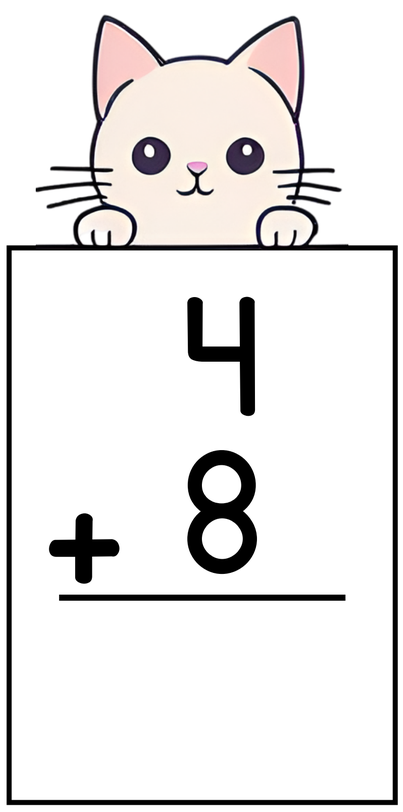

$$\begin{array}{r} 4 \\ +\ 8 \\ \hline \end{array}$$

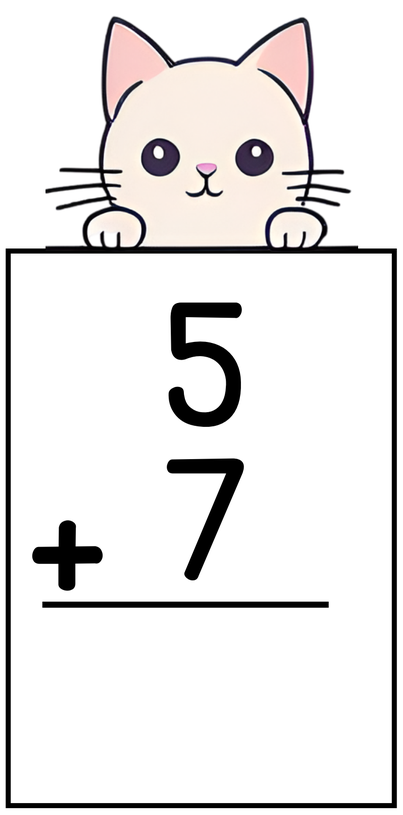

$$\begin{array}{r} 5 \\ +\ 7 \\ \hline \end{array}$$

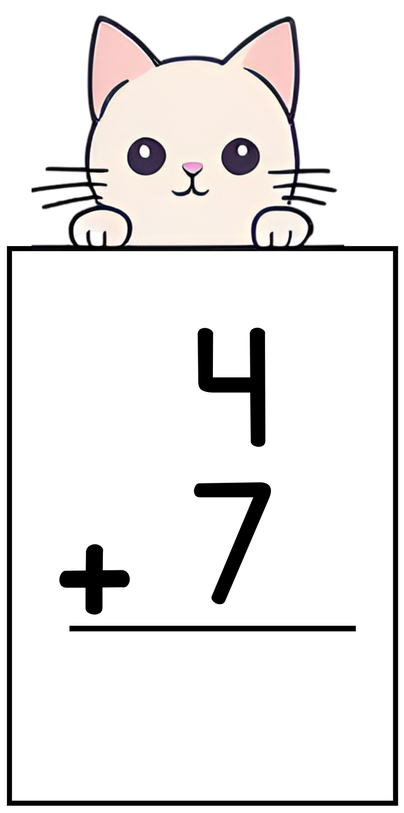

$$\begin{array}{r} 4 \\ +\ 7 \\ \hline \end{array}$$

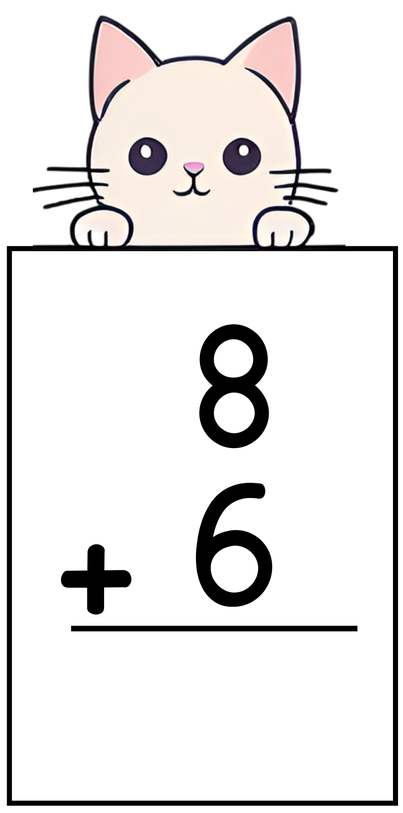

$$\begin{array}{r} 8 \\ +\ 6 \\ \hline \end{array}$$

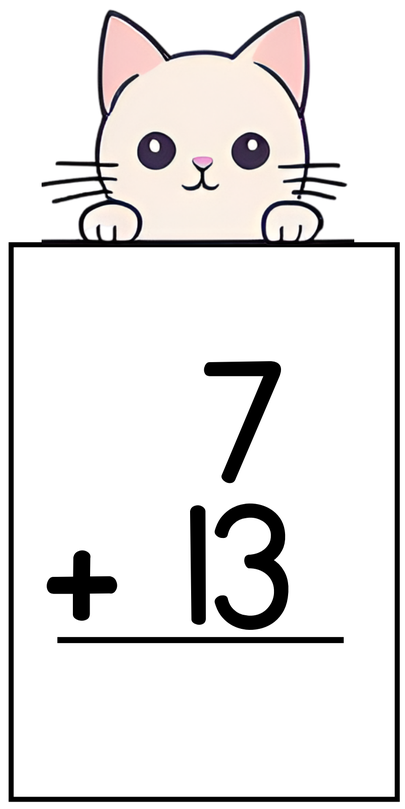

$$\begin{array}{r} 7 \\ +\ 13 \\ \hline \end{array}$$