Addition

Count the animals to find the sums!

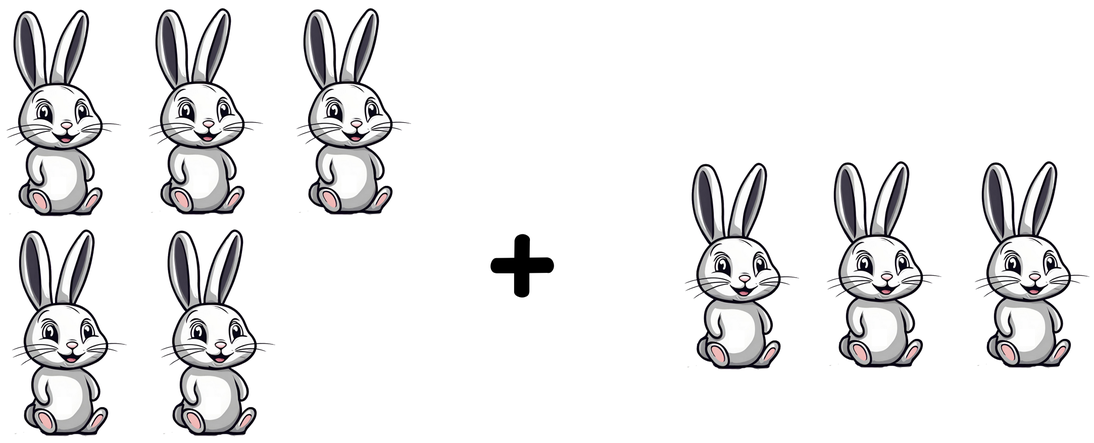

5 + 3 = 8

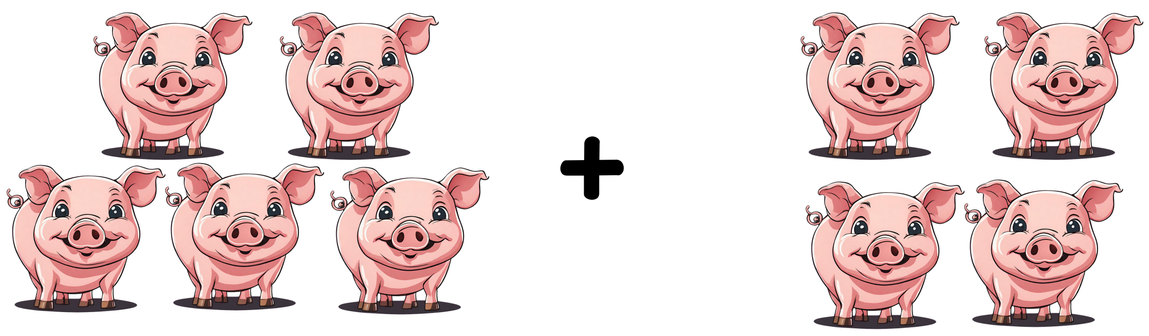

___ + ___ = ___

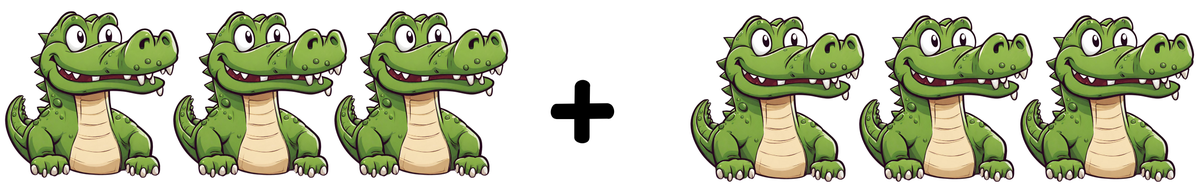

___ + ___ = ___

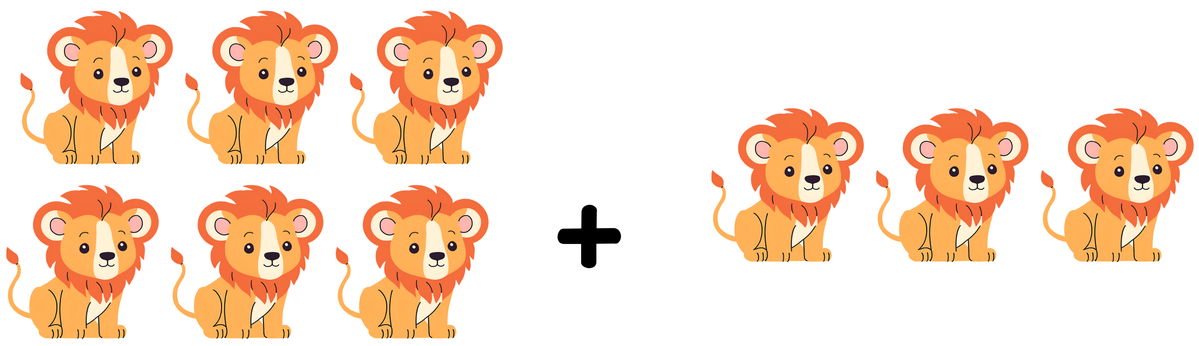

___ + ___ = ___

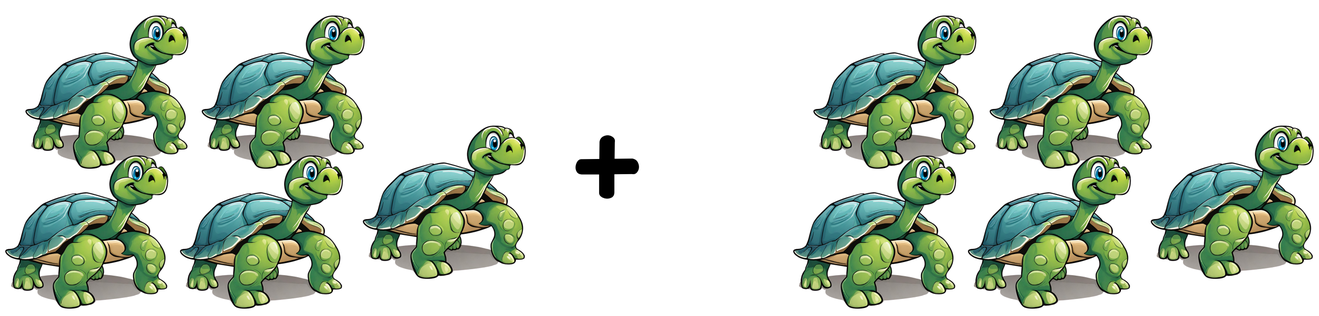

___ + ___ = ___

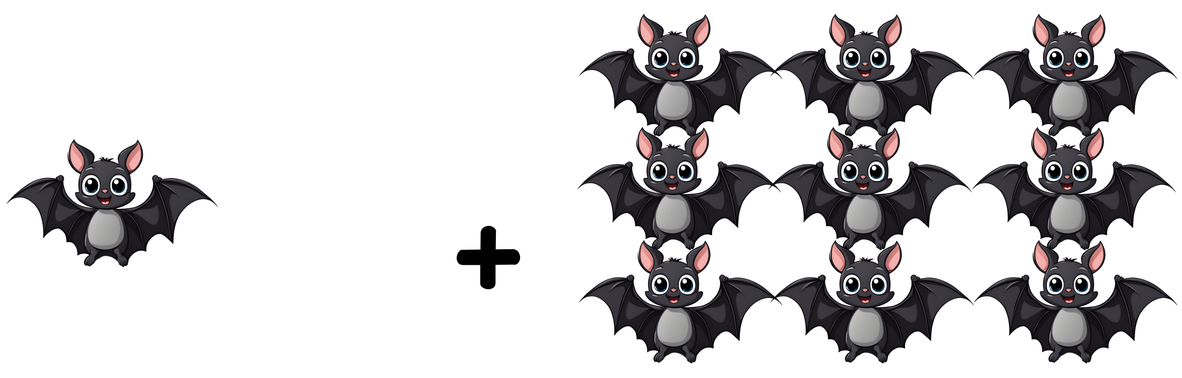

___ + ___ = ___

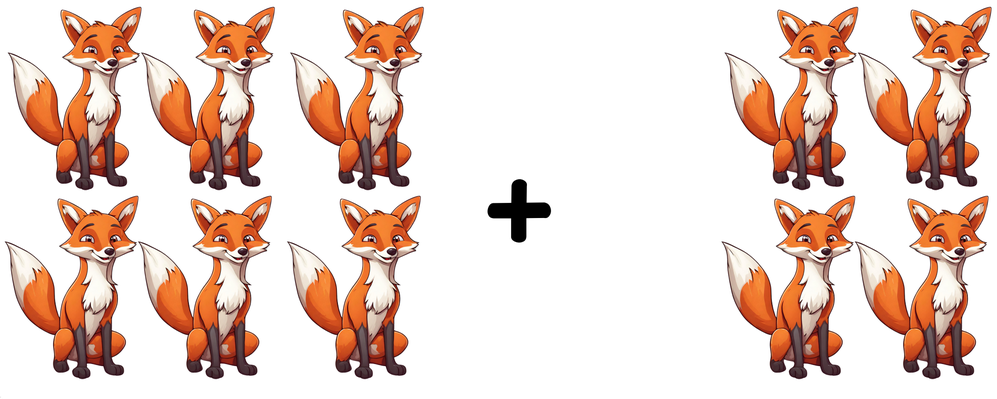

___ + ___ = ___