Adding Doubles

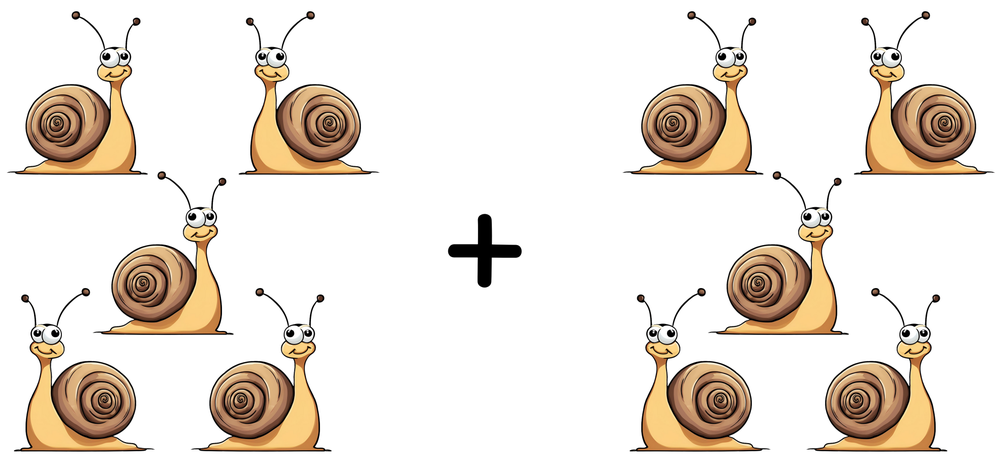

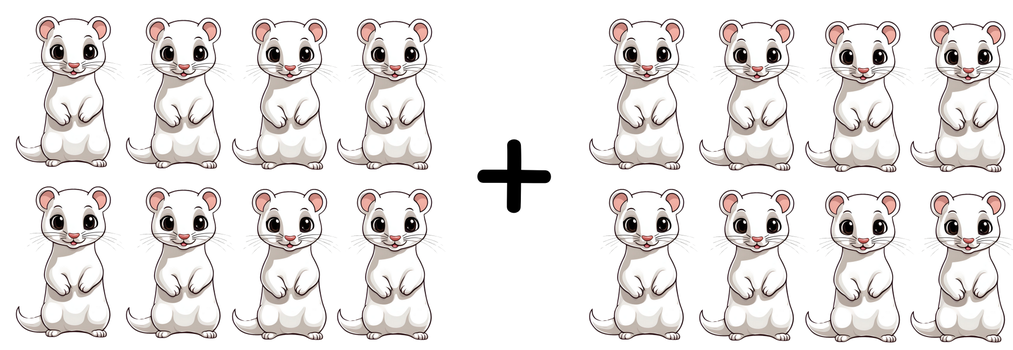

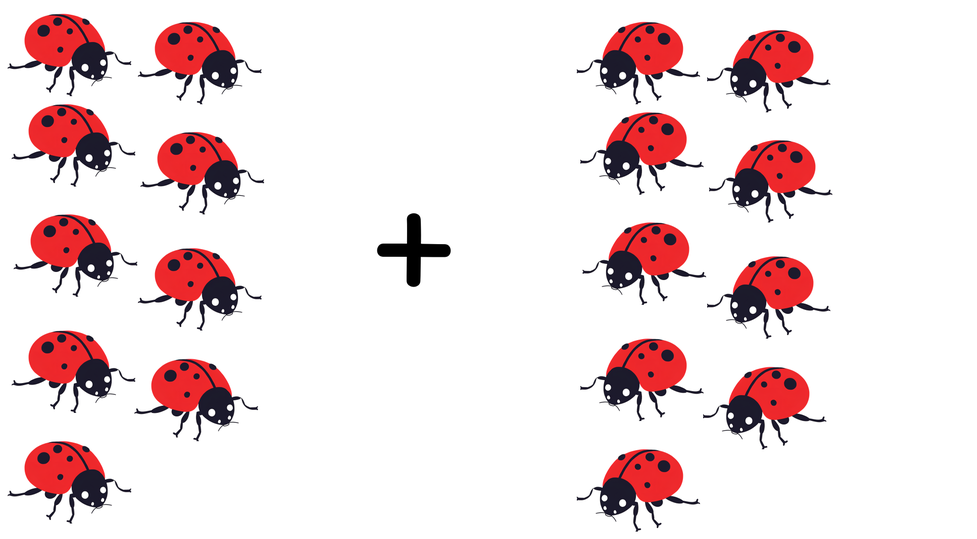

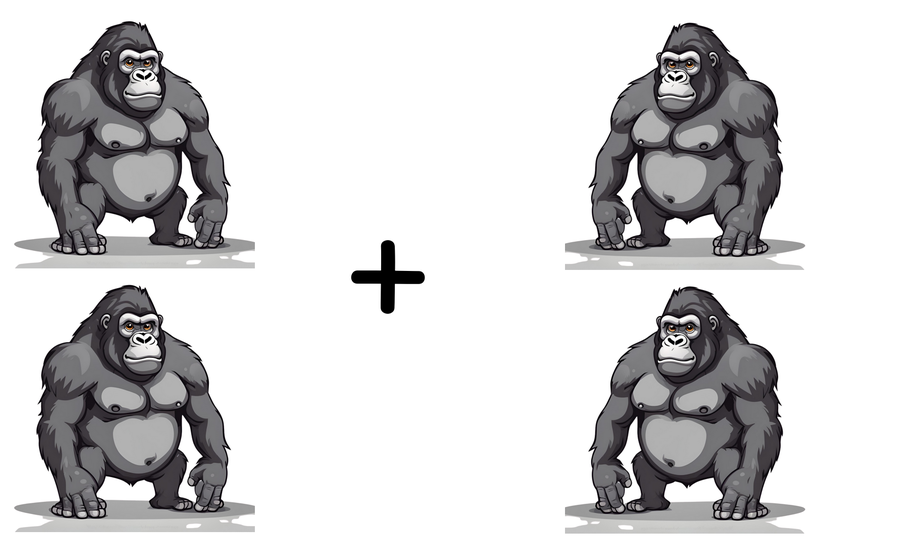

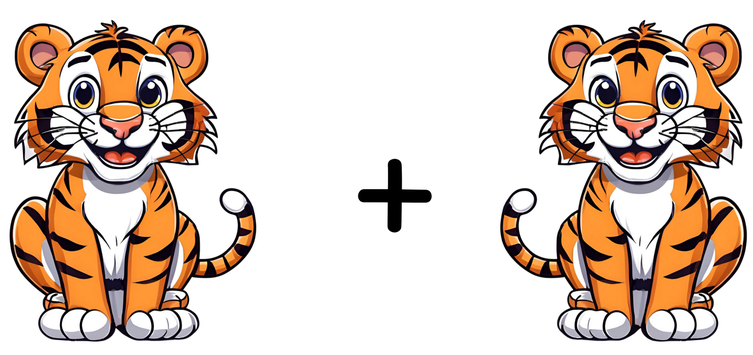

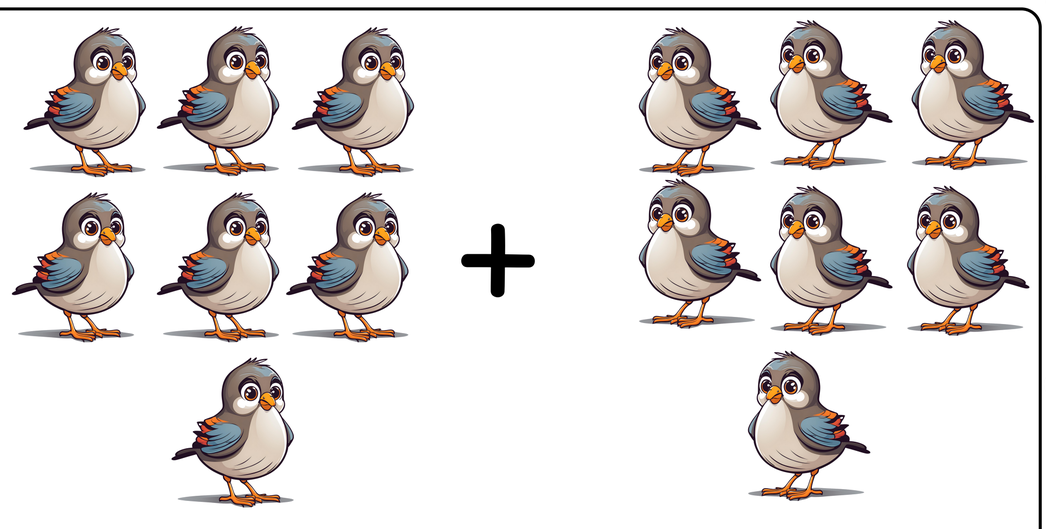

Count the animals, add them together, and write the answer in the box.

Adding Doubles

Count the animals, add them together, and write the answer in the box.

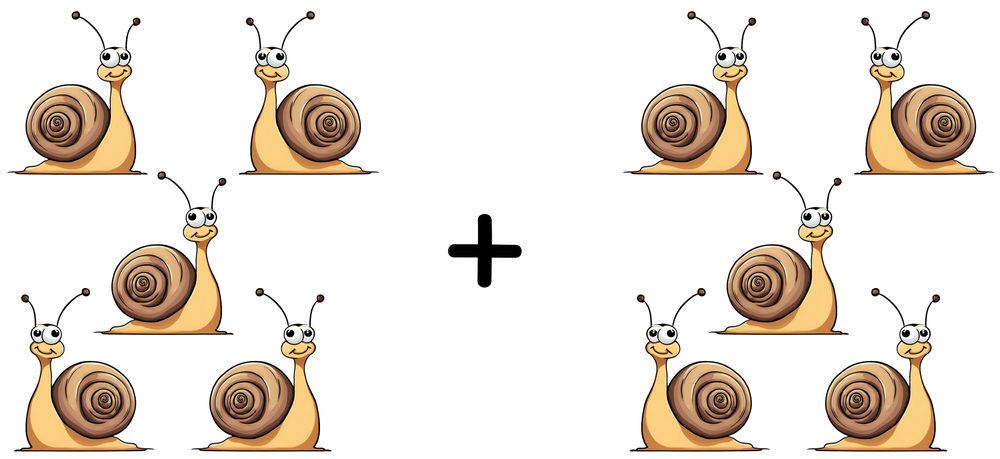

5 + 5 = 10

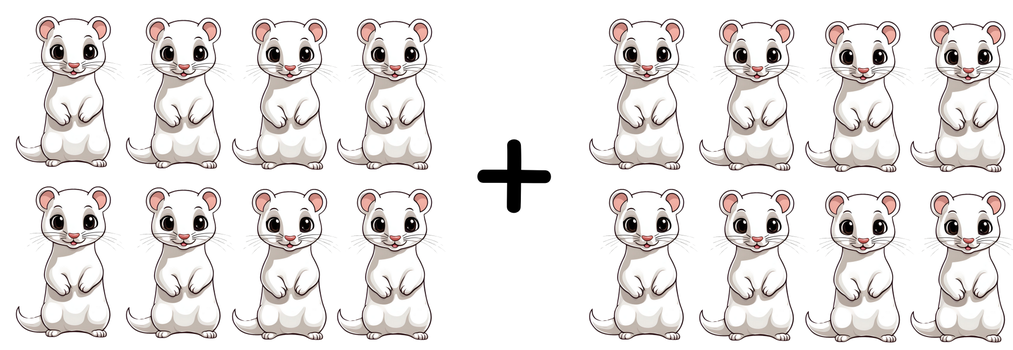

8 + 8 = 16

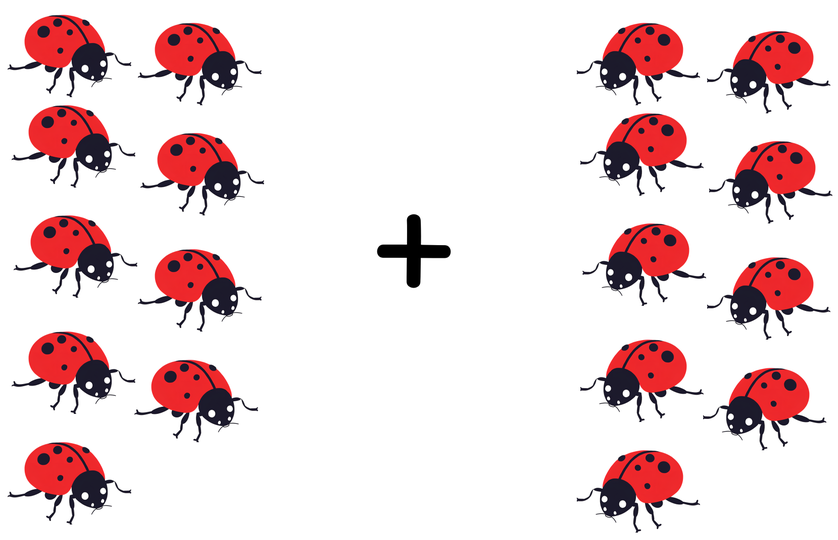

9 + 9 = 18

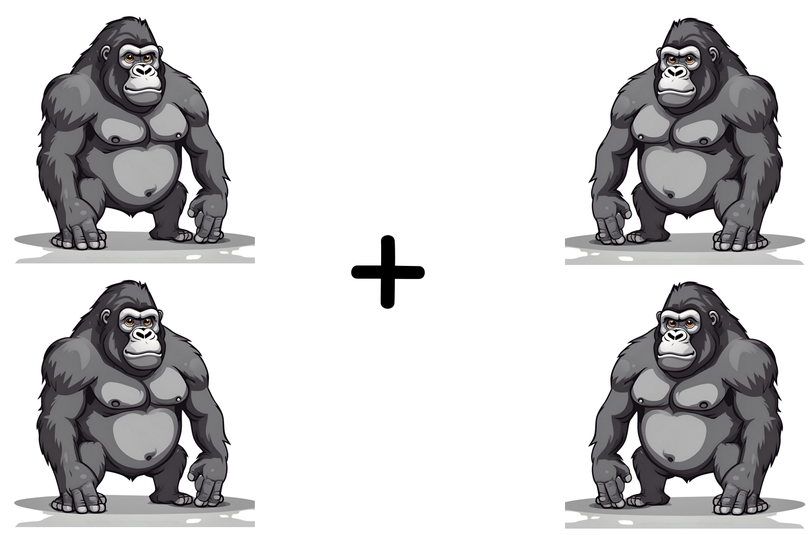

2 + 2 = 4

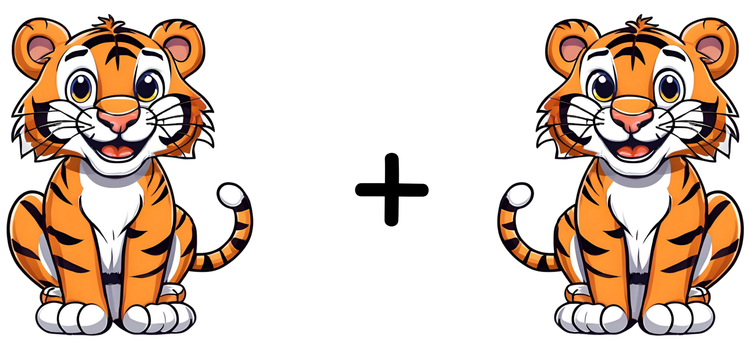

1 + 1 = 2

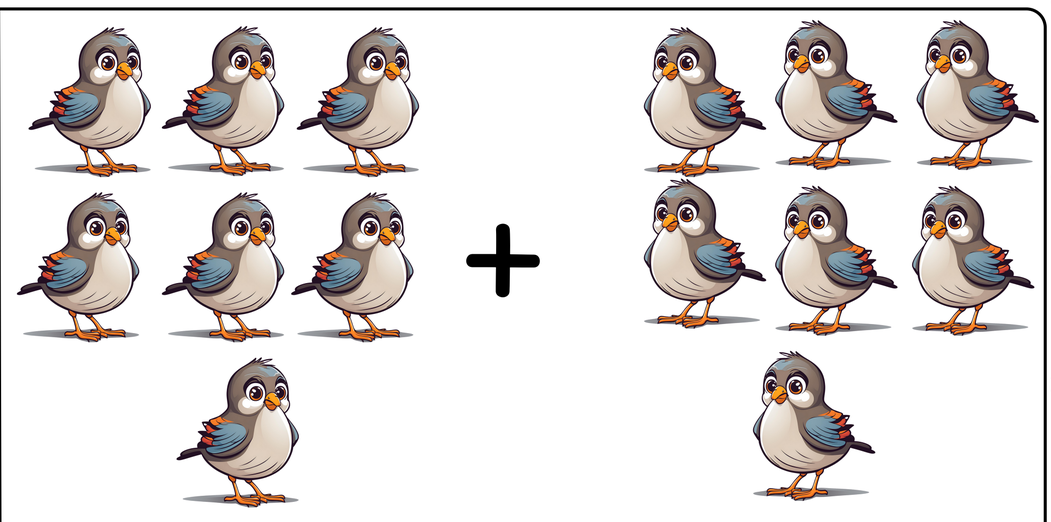

7 + 7 = 14