Adding Doubles

Count the animals, add them together, and write the answer in the box.

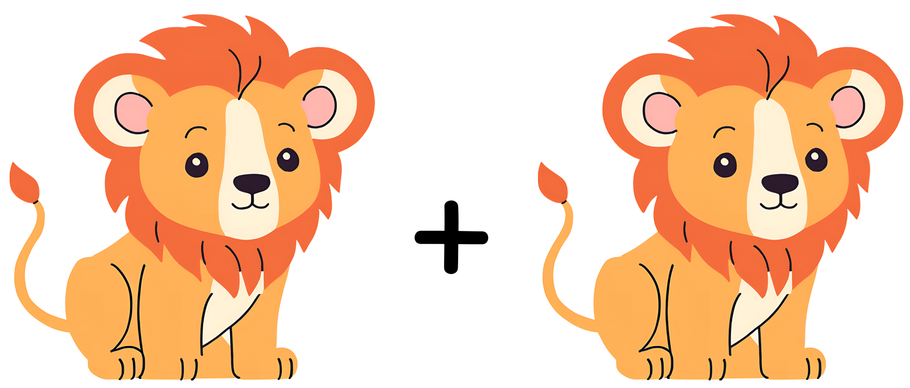

1 + 1 = ☐

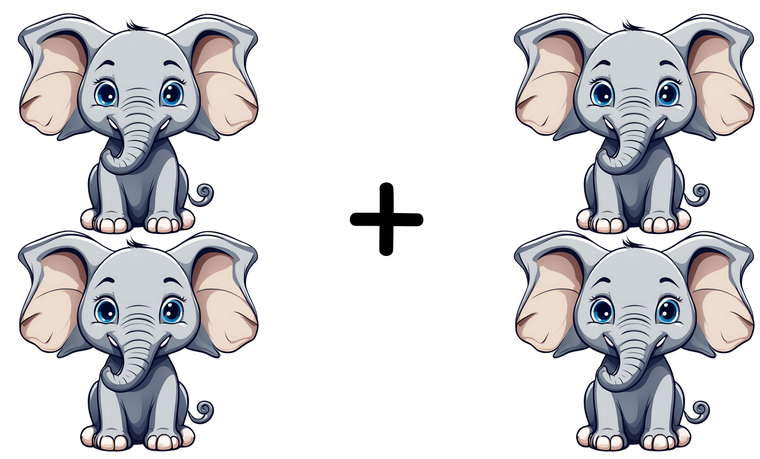

2 + 2 = ☐

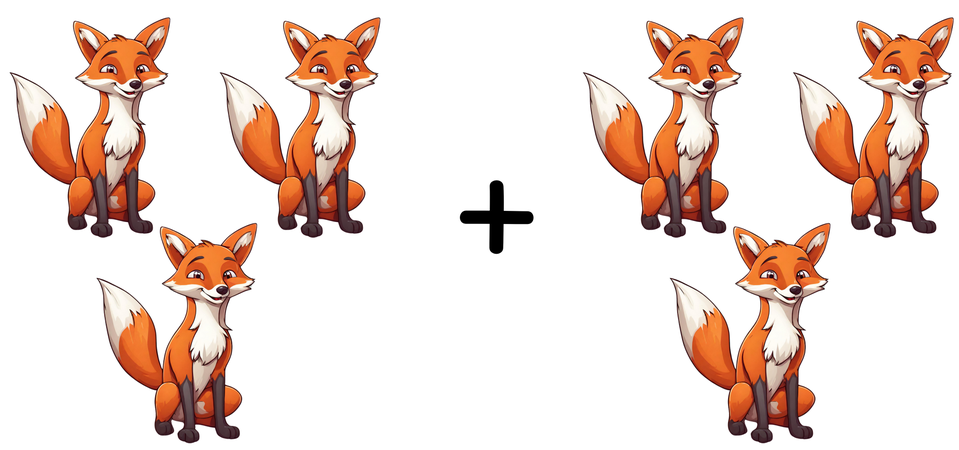

3 + 3 = ☐

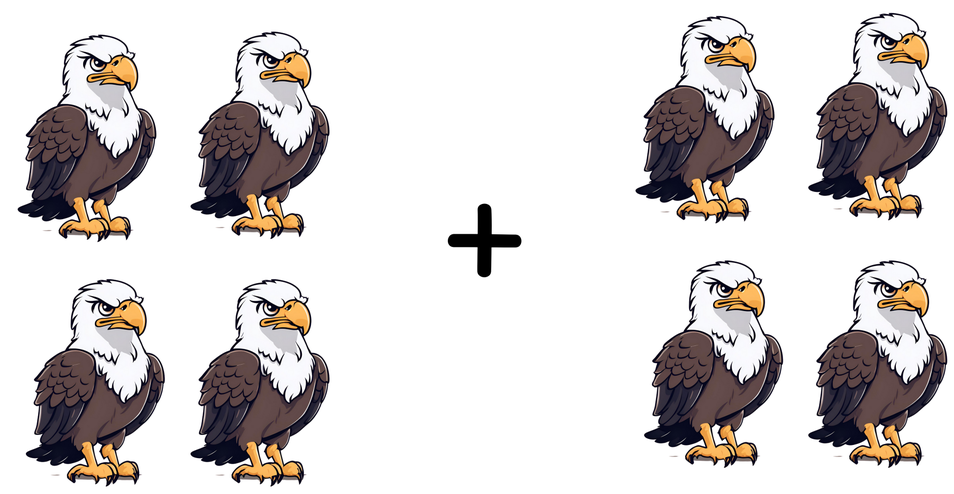

4 + 4 = ☐

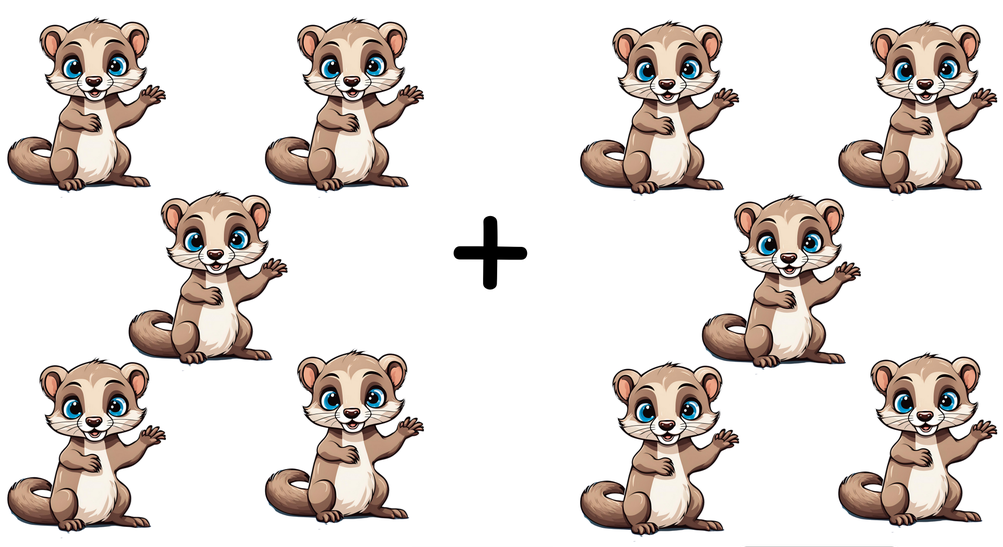

5 + 5 = ☐

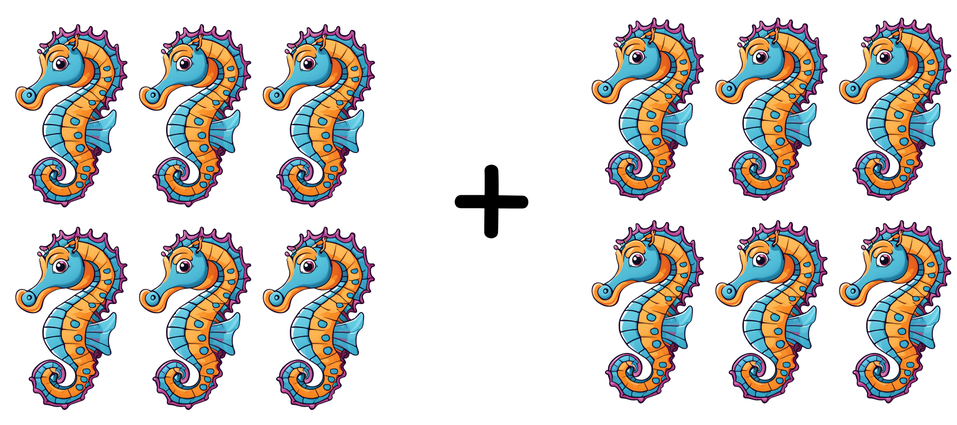

6 + 6 = ☐