Tens and Ones

Look at the animals in groups of tens and ones. Count how many single animals there are, and write the number in the blank next to the equation!

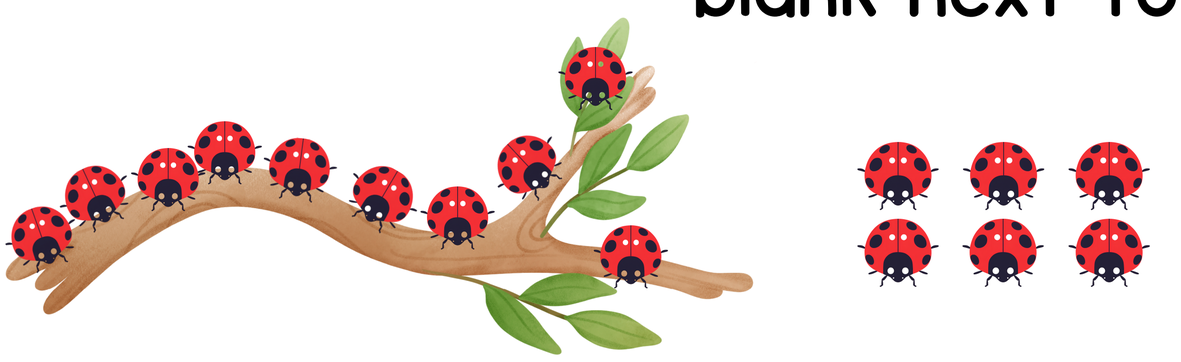

1 ten + _____ ones

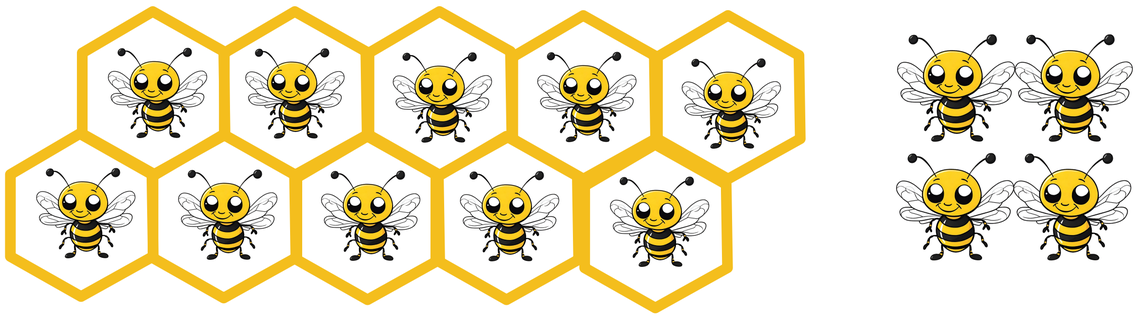

1 ten + _____ ones

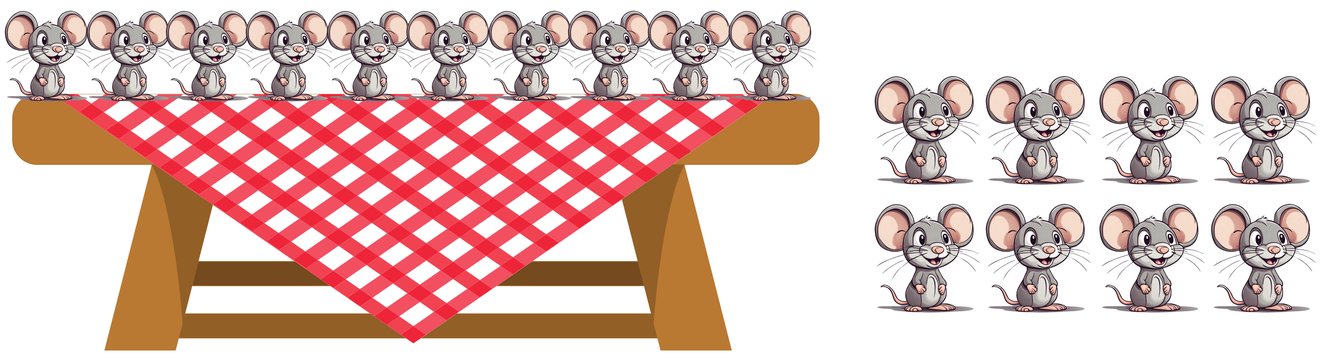

1 ten + _____ ones

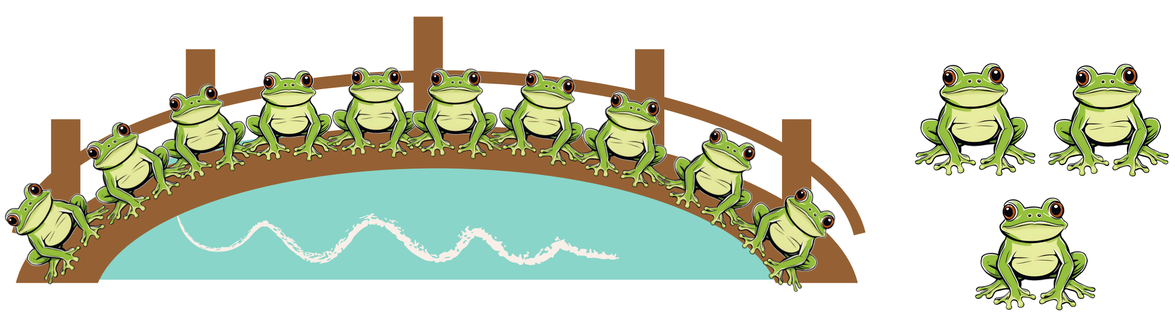

1 ten + _____ ones

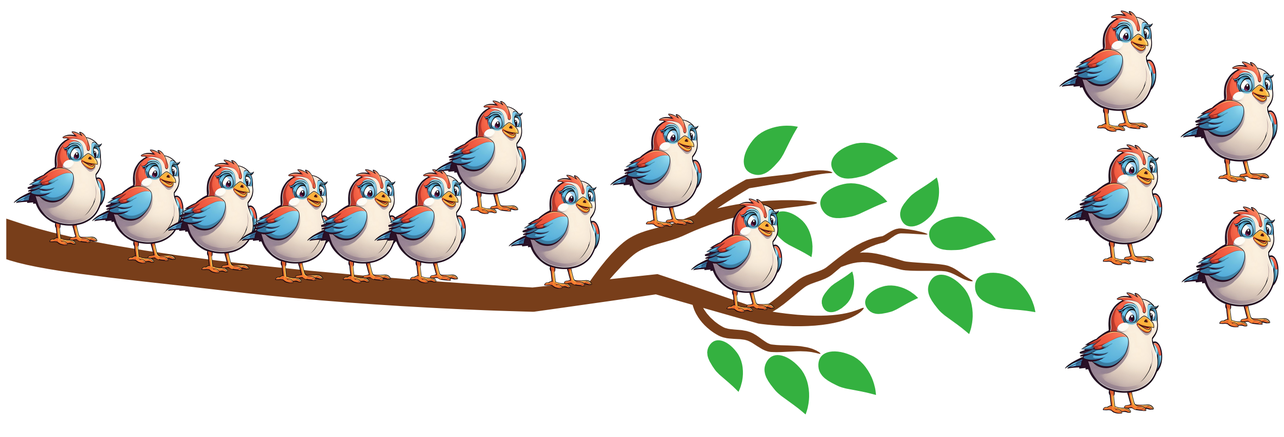

1 ten + _____ ones

Tens and Ones

Look at the animals in groups of tens and ones. Count how many single animals there are, and write the number in the blank next to the equation!

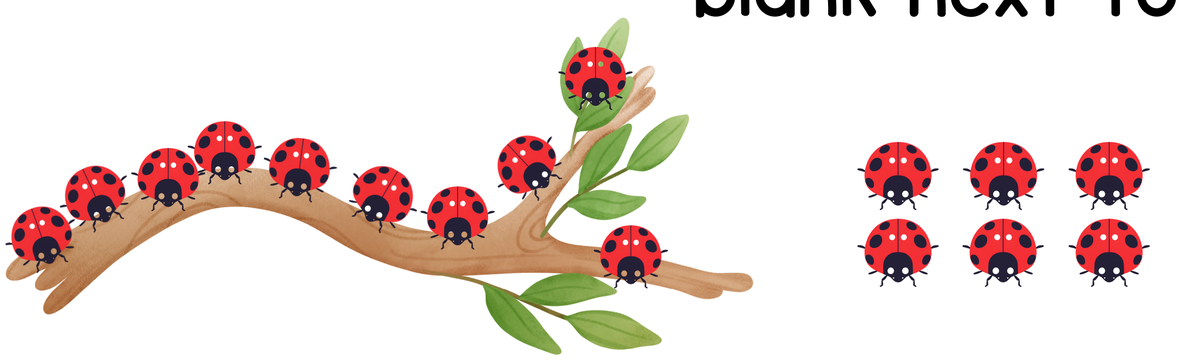

1 ten + 6 ones

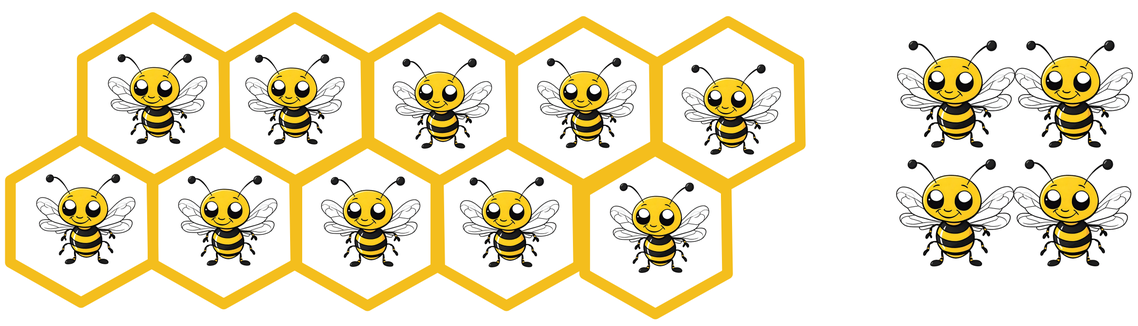

1 ten + 4 ones

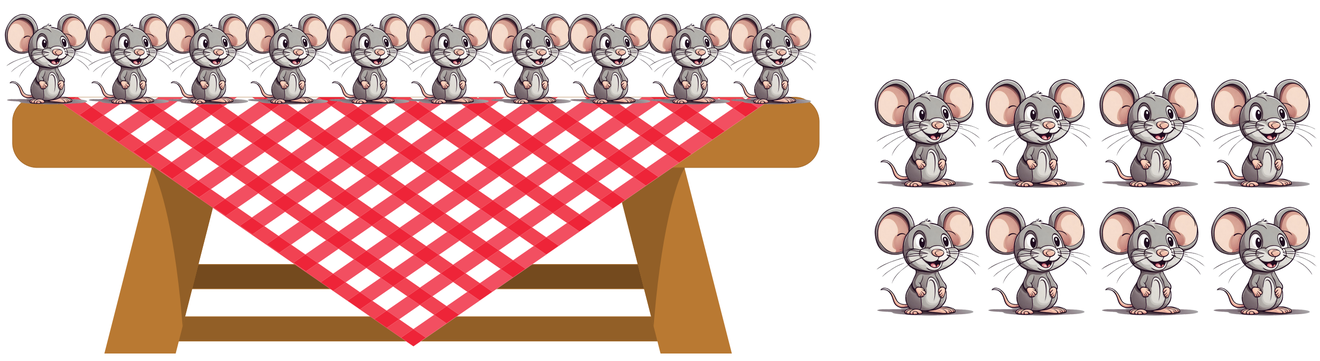

1 ten + 8 ones

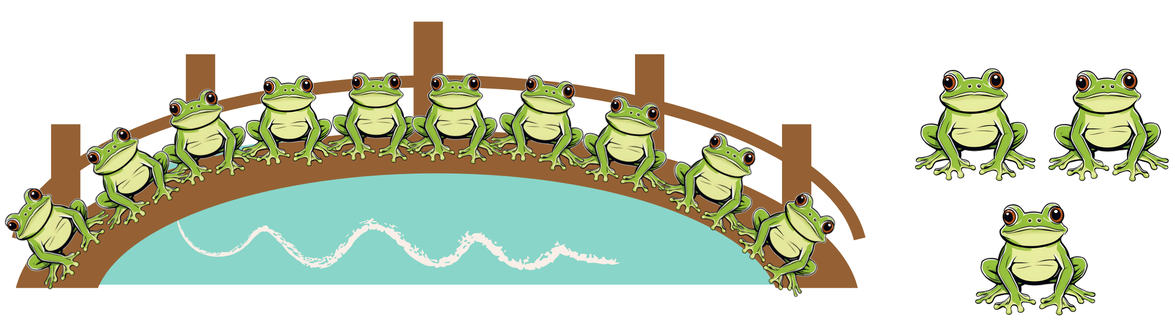

1 ten + 3 ones

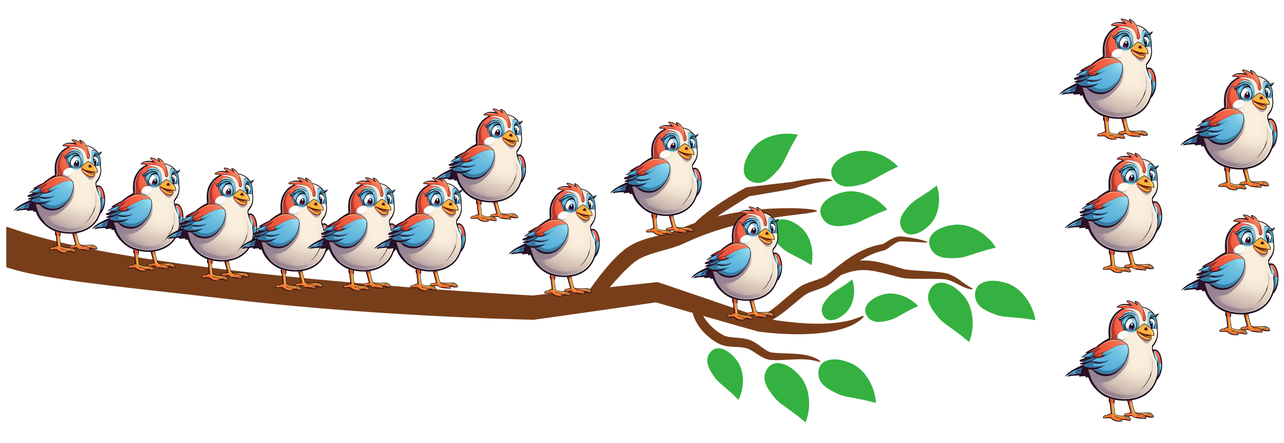

1 ten + 5 ones