Tens and Ones

Count the animals and write how many tens and ones there are.

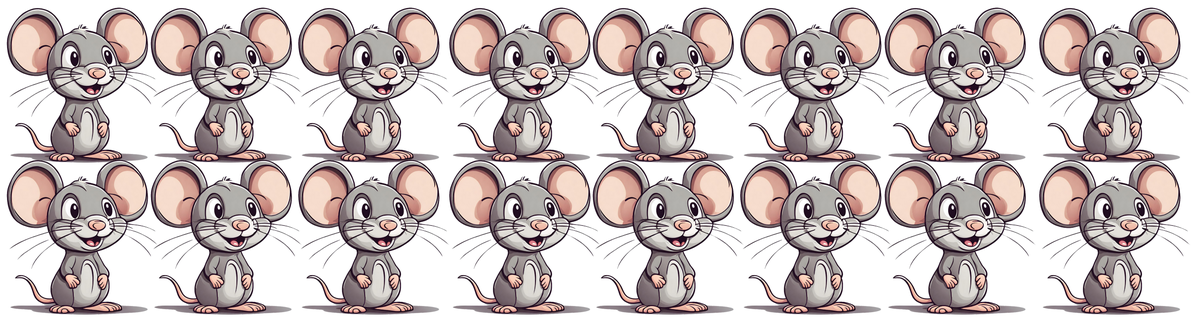

Tens	Ones

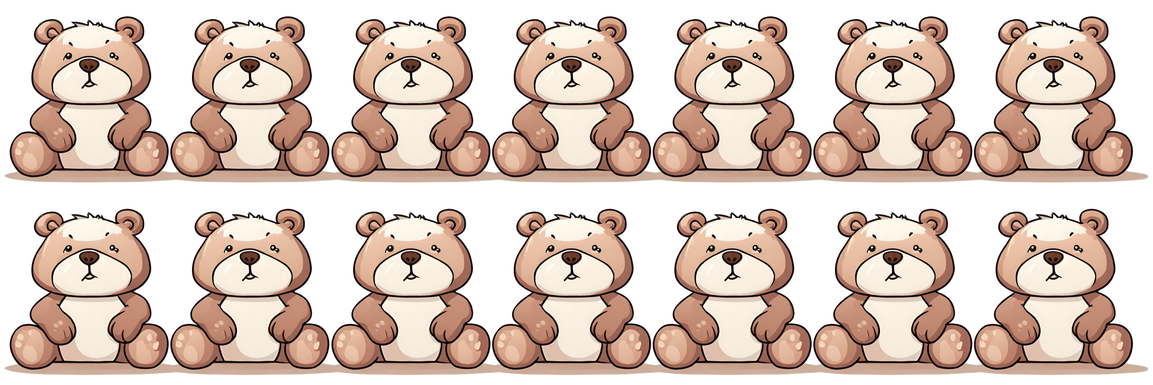

Tens	Ones

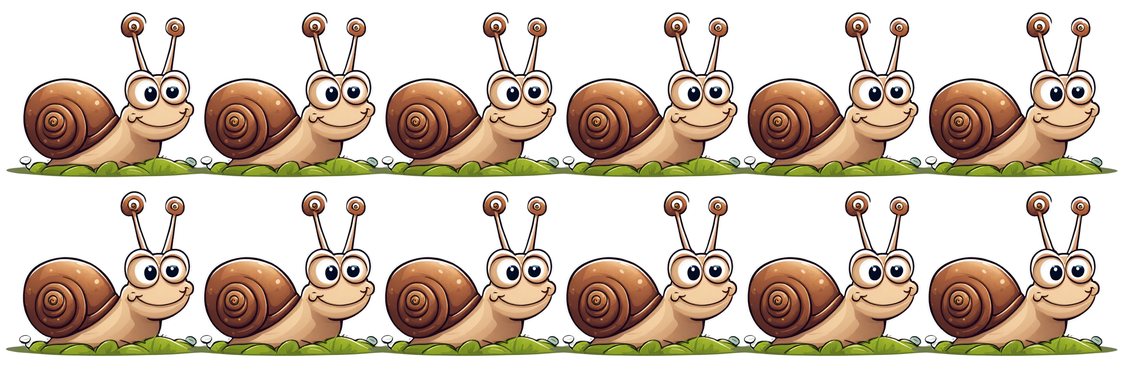

Tens	Ones

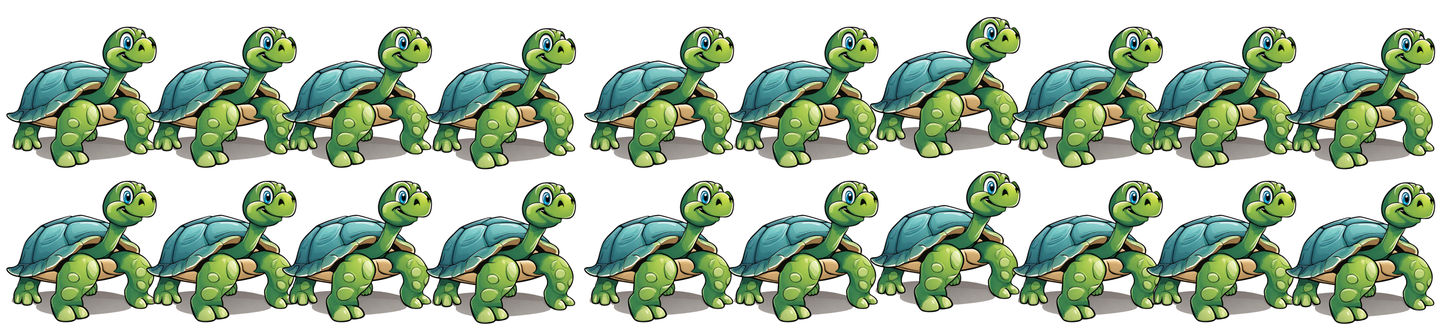

Tens	Ones

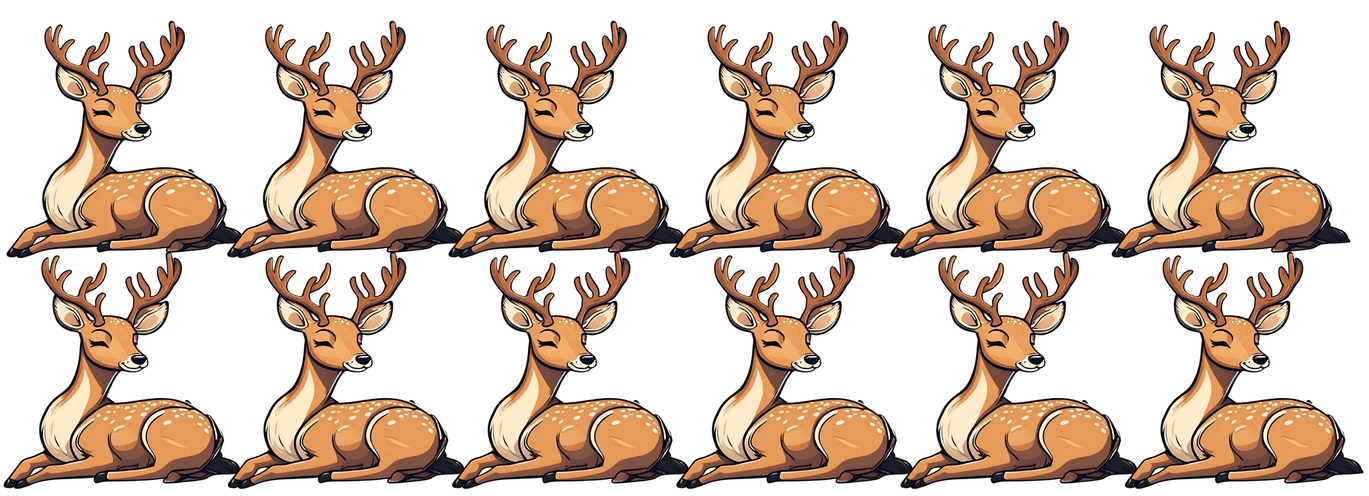

Tens	Ones

Tens and Ones

Count the animals and write how many tens and ones there are.

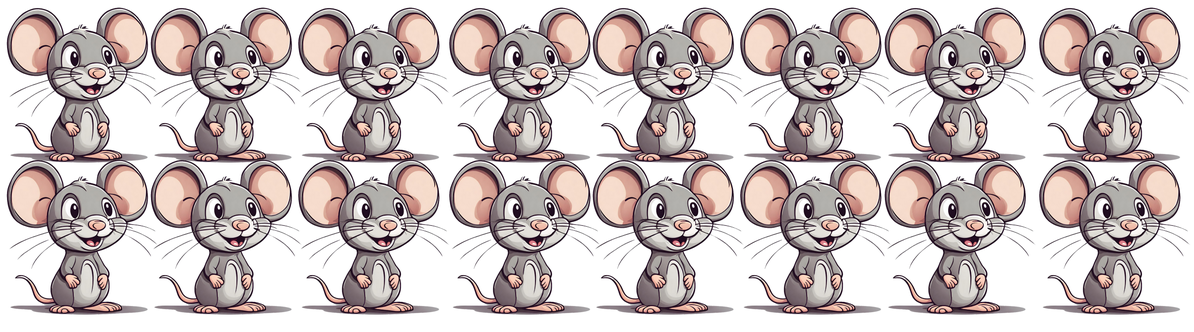

Tens	Ones
1	6

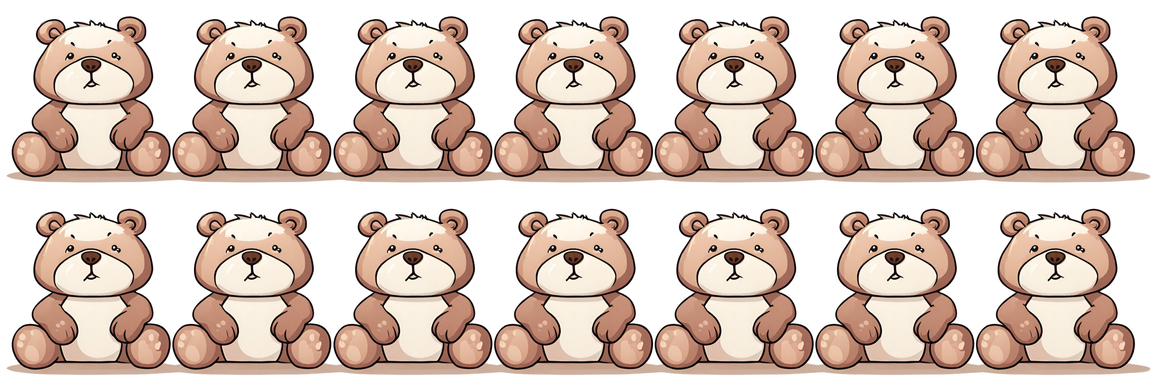

Tens	Ones
1	4

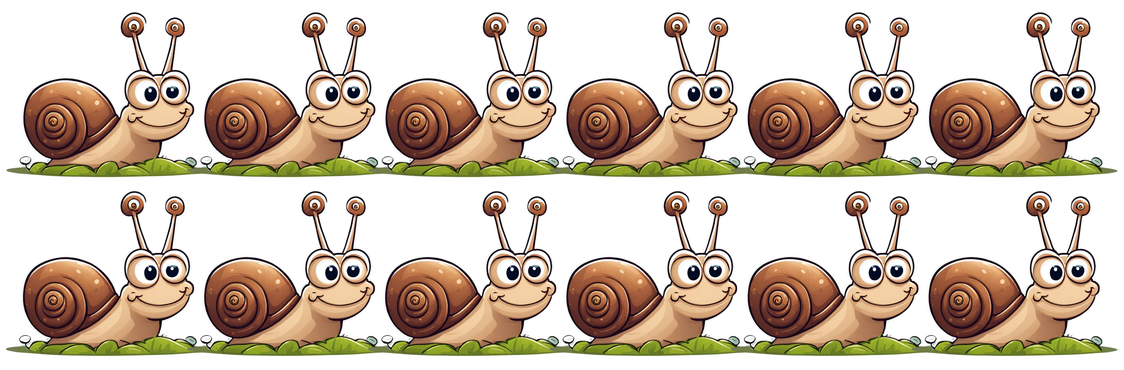

Tens	Ones
1	2

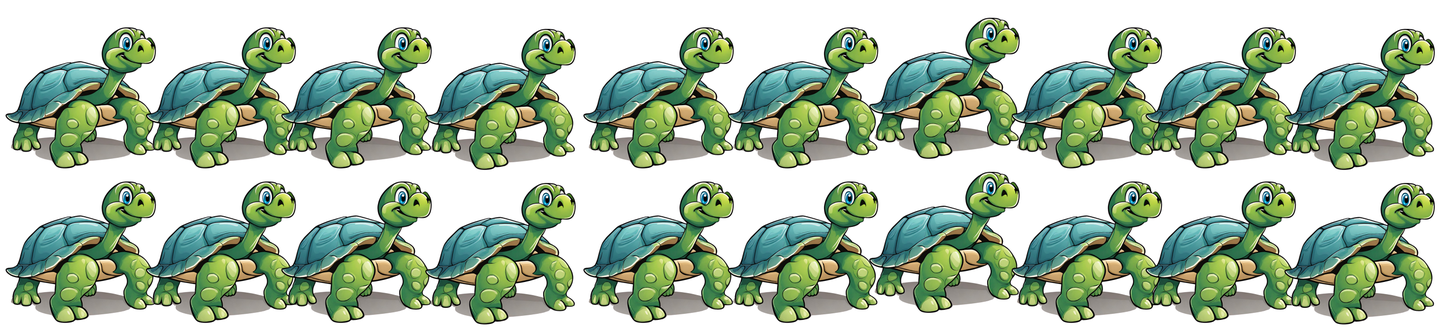

Tens	Ones
2	0

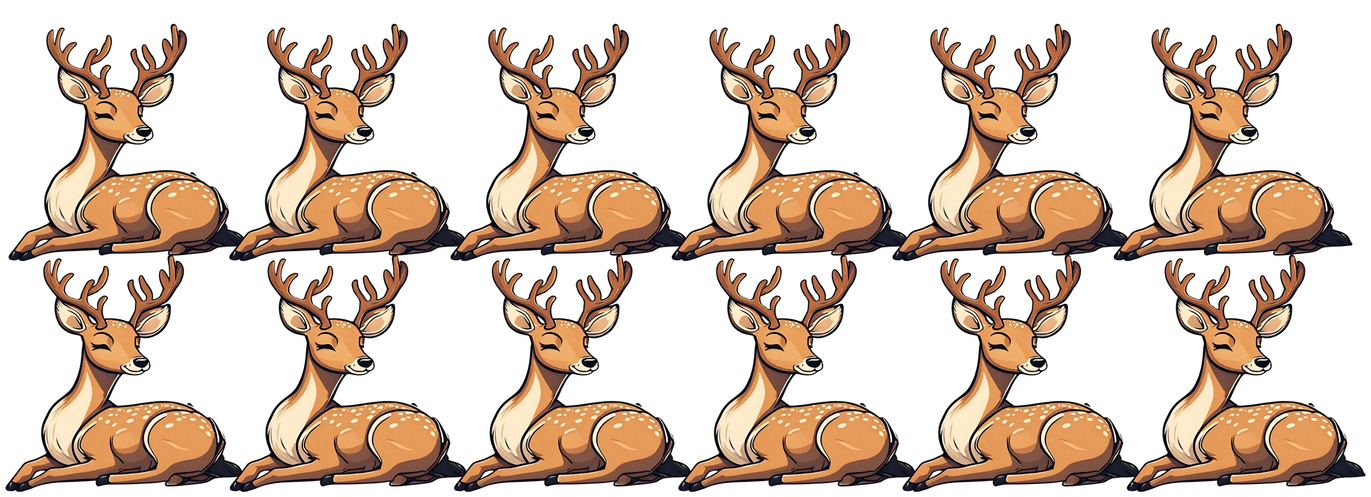

Tens	Ones
1	2