Tens and Ones

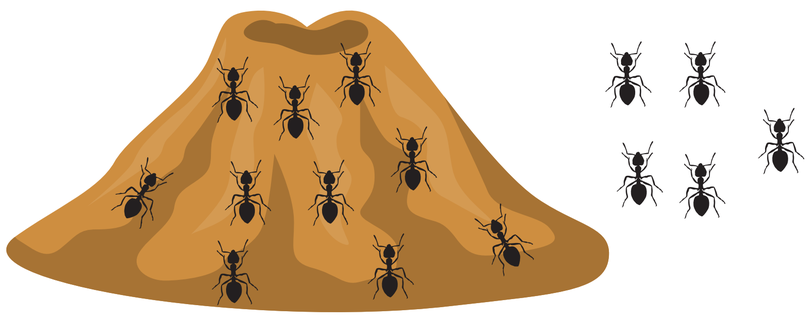

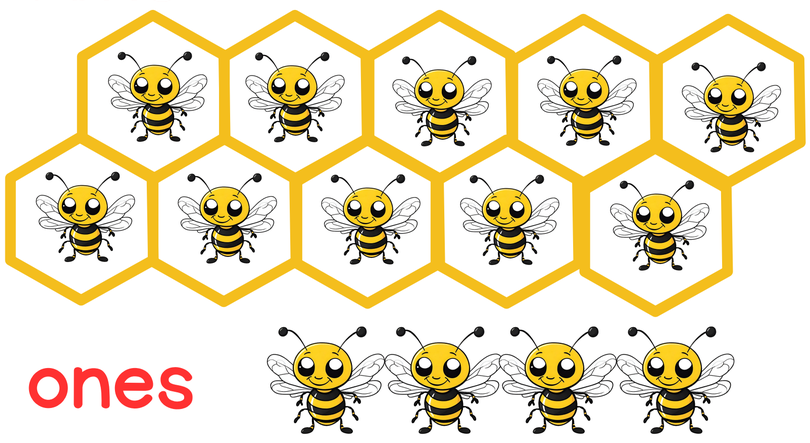

Look at the groups of tens and ones in the pictures. Count them and complete the math problem by filling in the missing numbers: tens + ones = result.

tens

ones

_____ =_____ ten + _____ones

tens

ones

_____ =_____ ten + _____ones

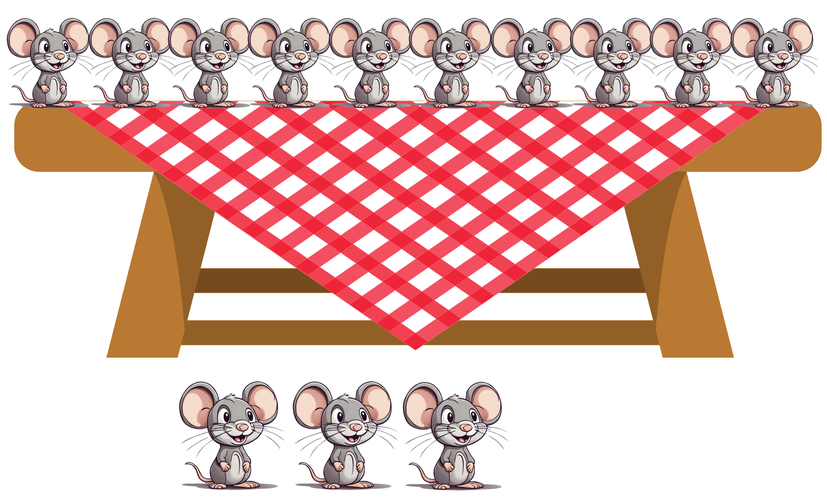

_____ =_____ ten + _____ones

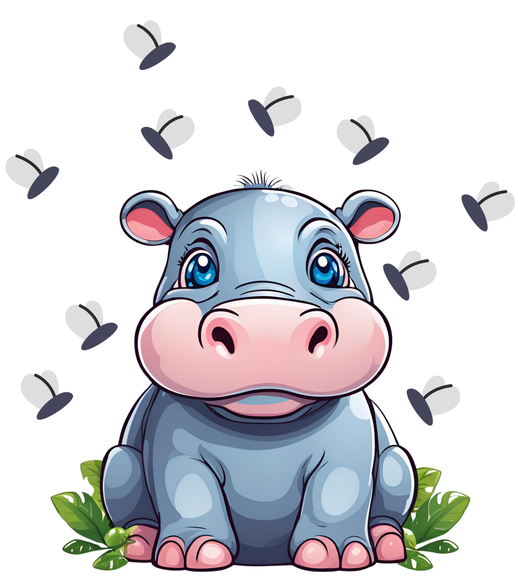

_____ =_____ ten + _____ones

Tens and Ones

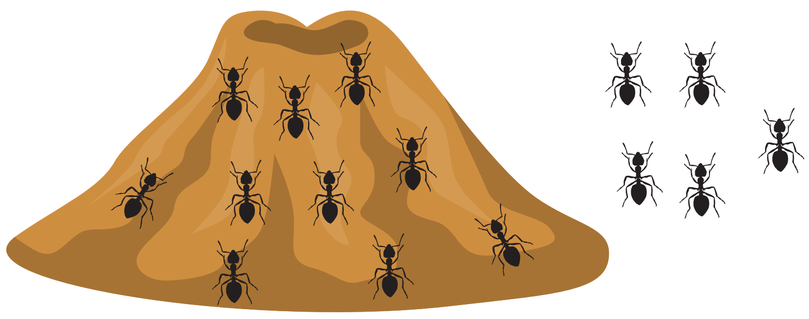

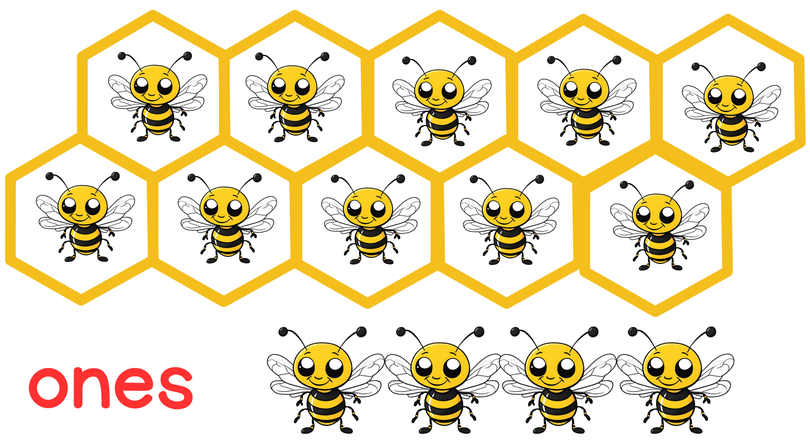

Look at the groups of tens and ones in the pictures. Count them and complete the math problem by filling in the missing numbers: tens + ones = result.

tens

ones

15 = 1 ten + 5 ones

tens

ones

14 = 1 ten + 4 ones

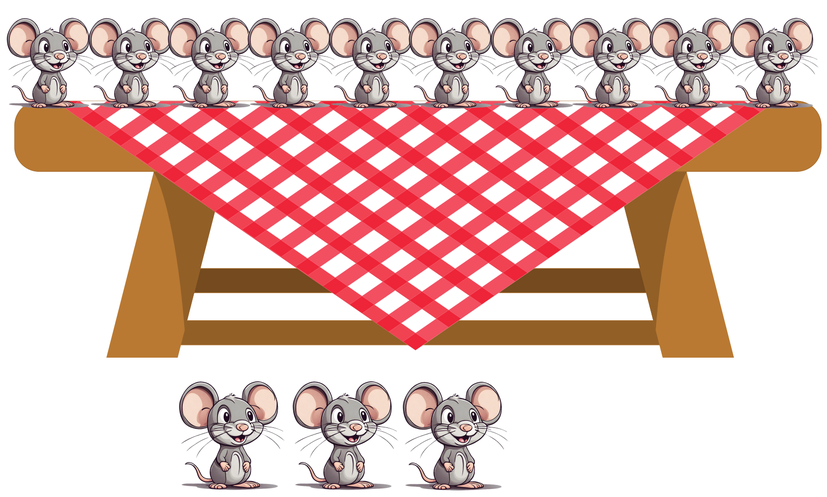

13 = 1 ten + 3 ones

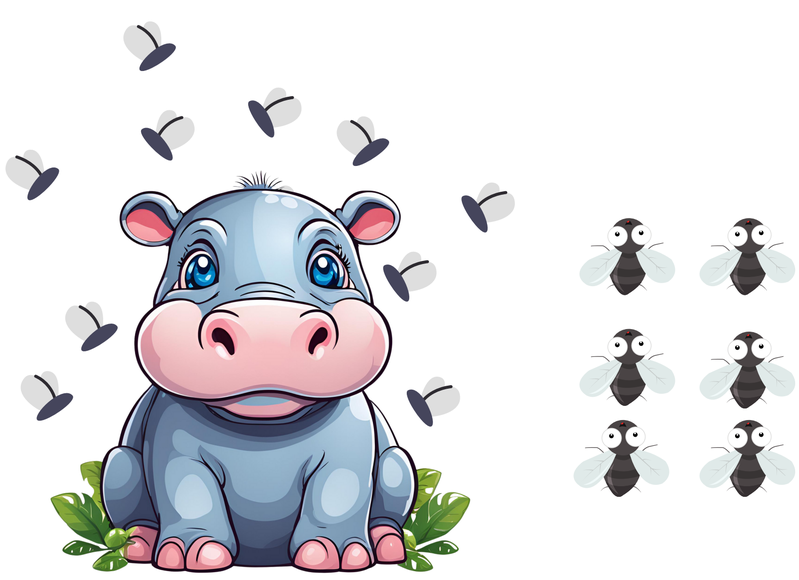

16 = 1 ten + 6 ones