10 Blocks - Subtraction

Count the animals in the first frame, subtract the number of animals in the second frame, and write down the result.

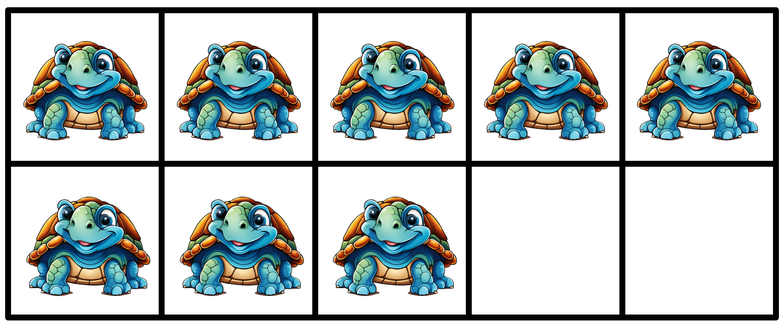

- 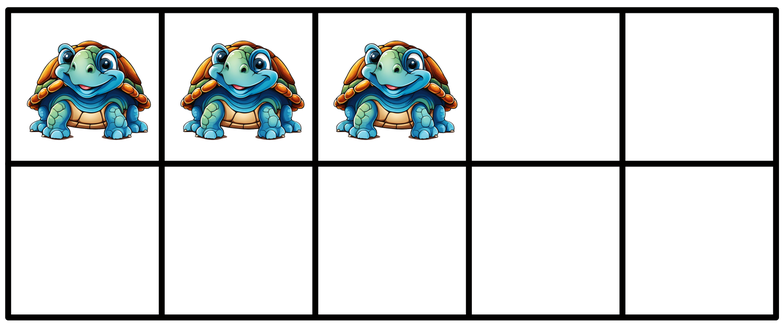 = ____

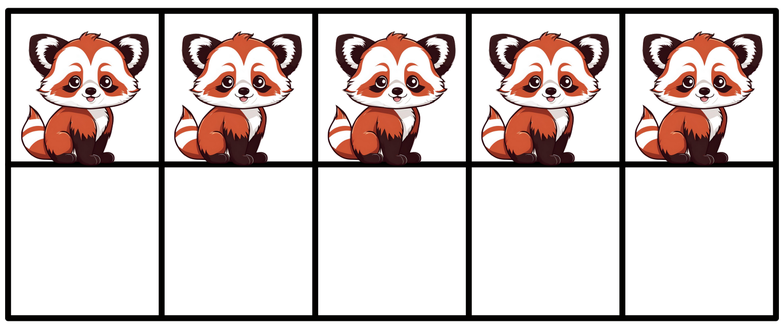

- 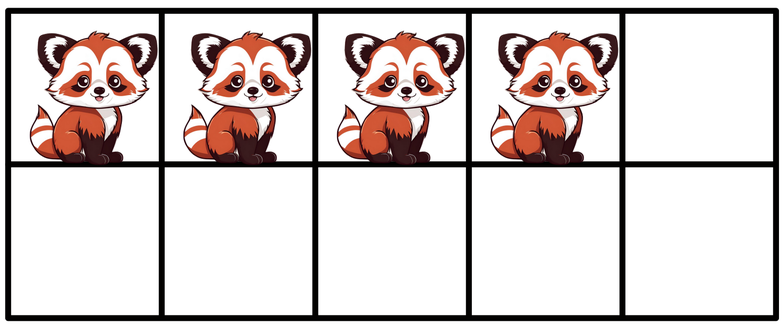 = ____

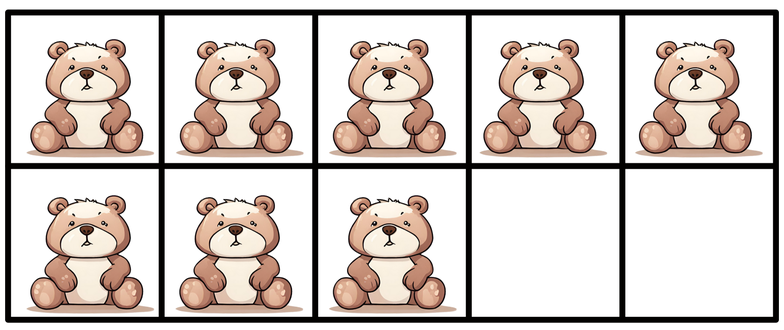

- 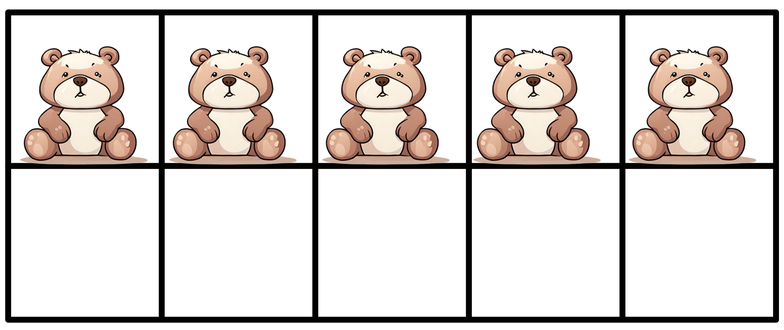 = ____

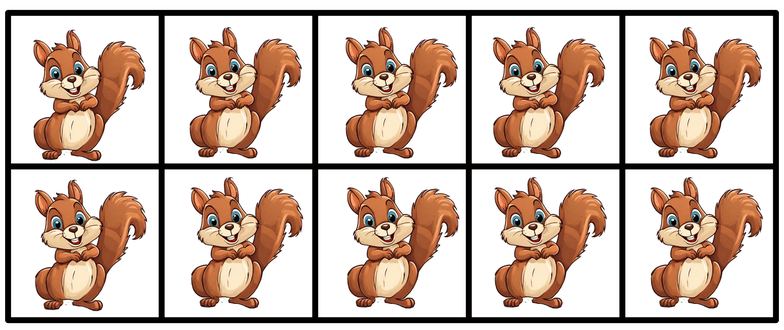

- 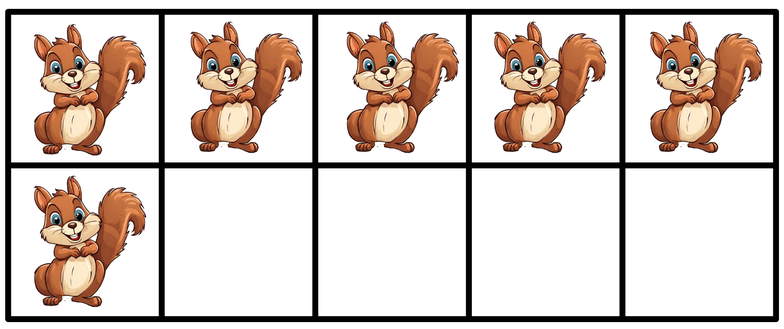 = ____

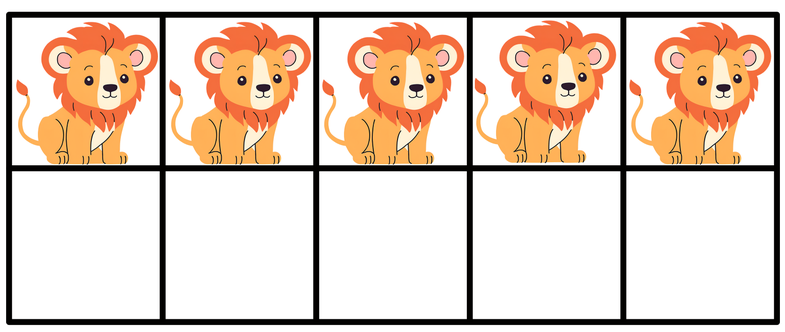

- 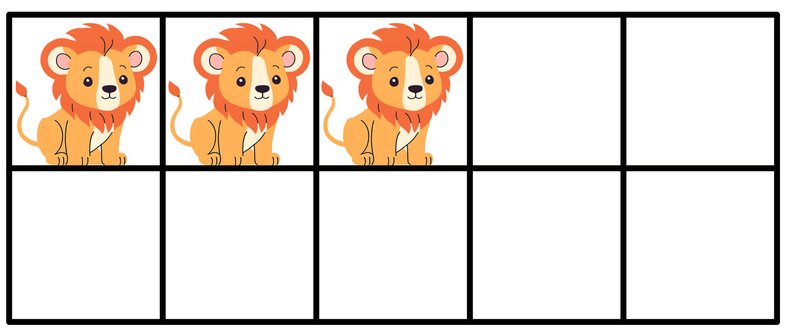 = ____

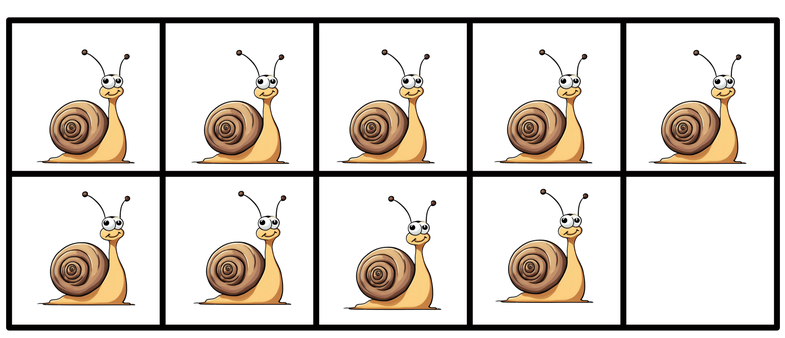

- 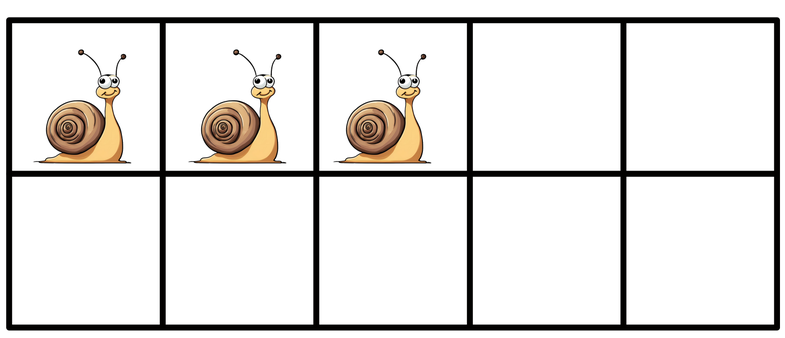 = ____

10 Blocks - Subtraction

Count the animals in the first frame, subtract the number of animals in the second frame, and write down the result.

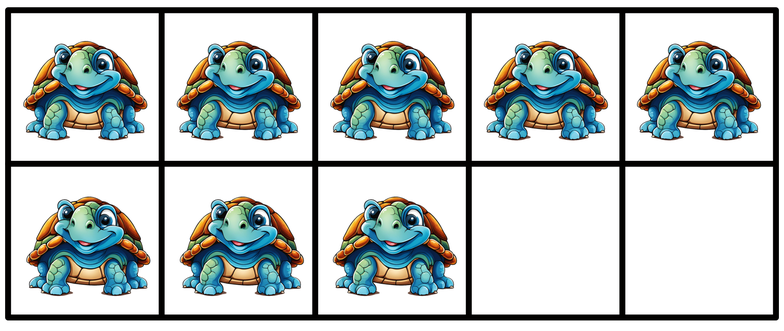
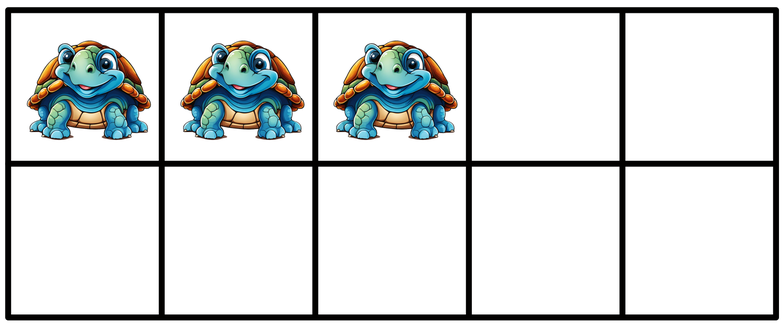

= 5

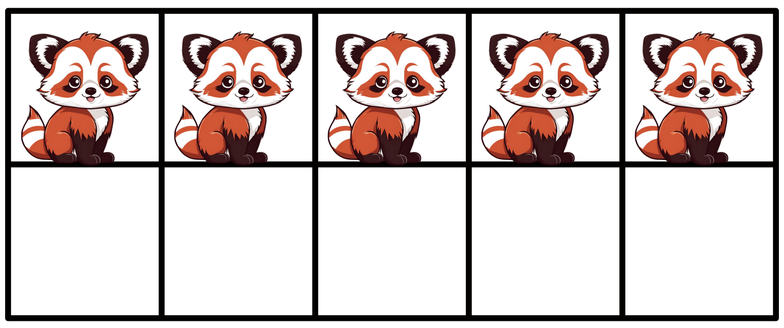
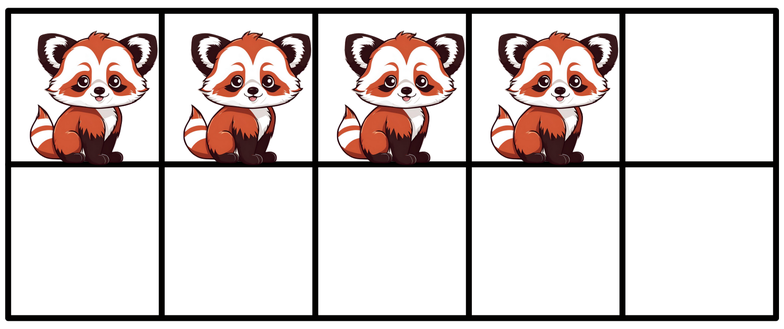

= 1

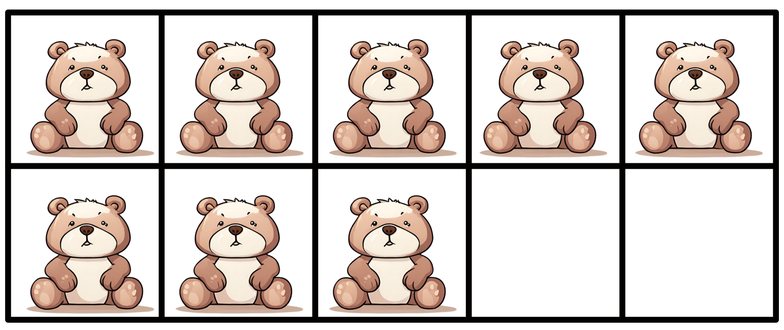
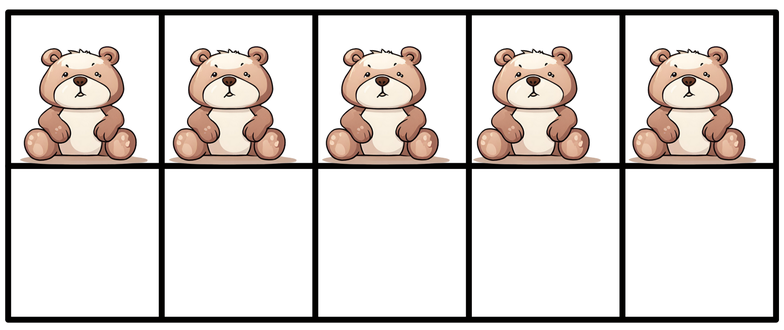

= 3

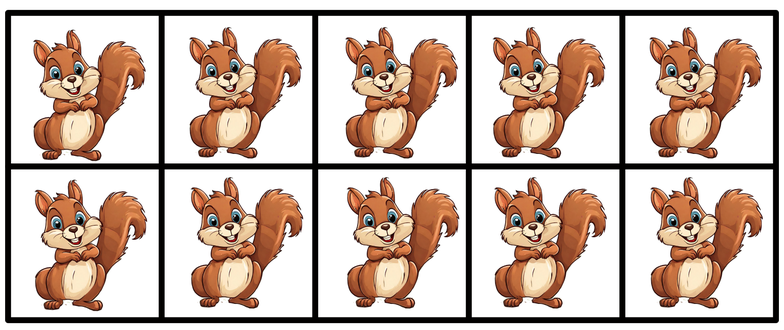
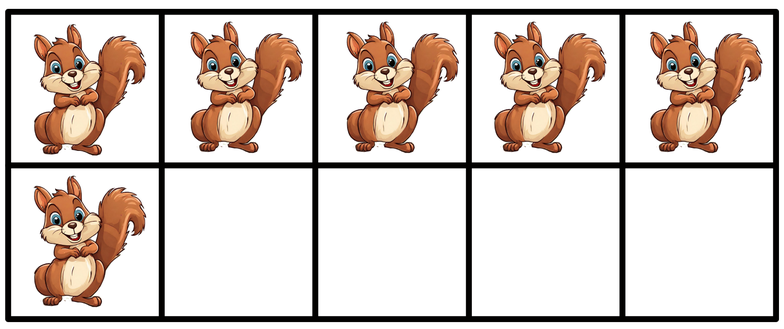

= 4

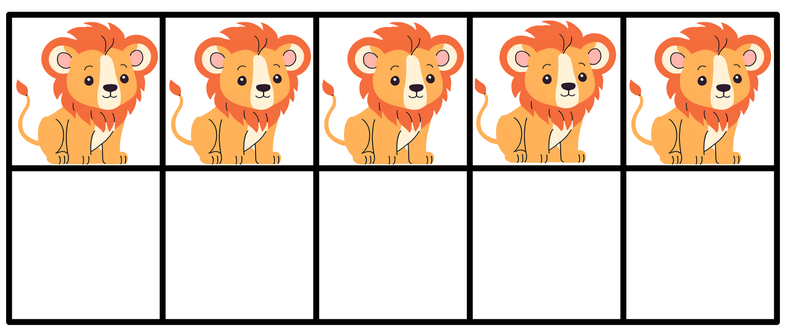
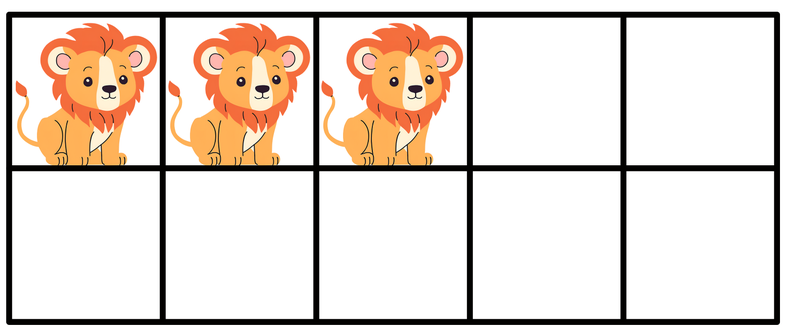

= 2

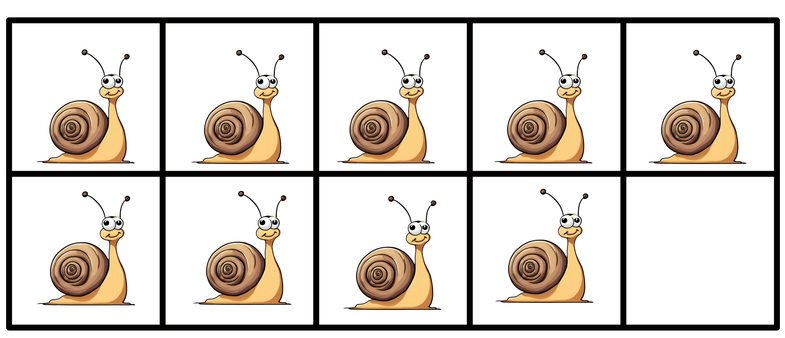
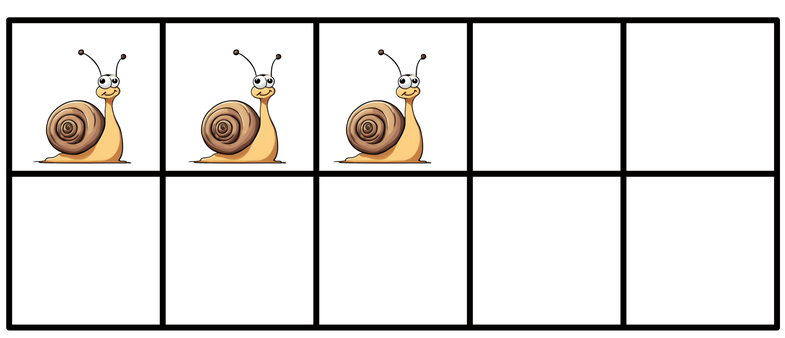

= 6

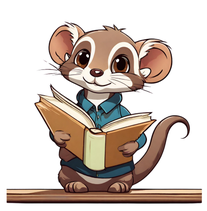