Base 10 Blocks - Making 10

Count the animals and the empty blocks to find the missing numbers that add up to 10.

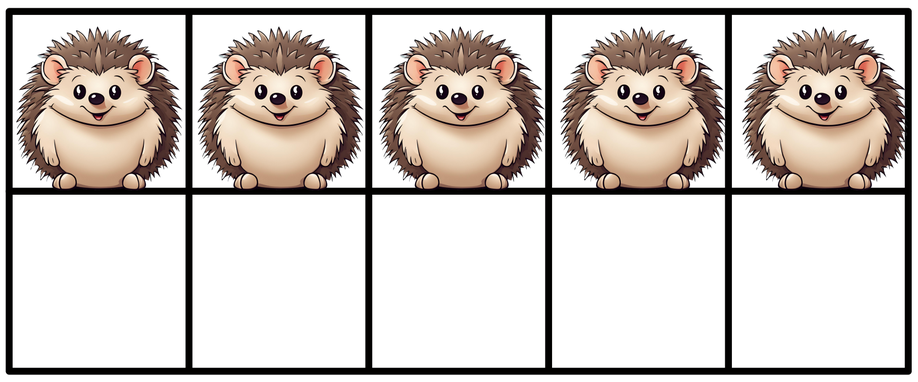

+ 5 = 10

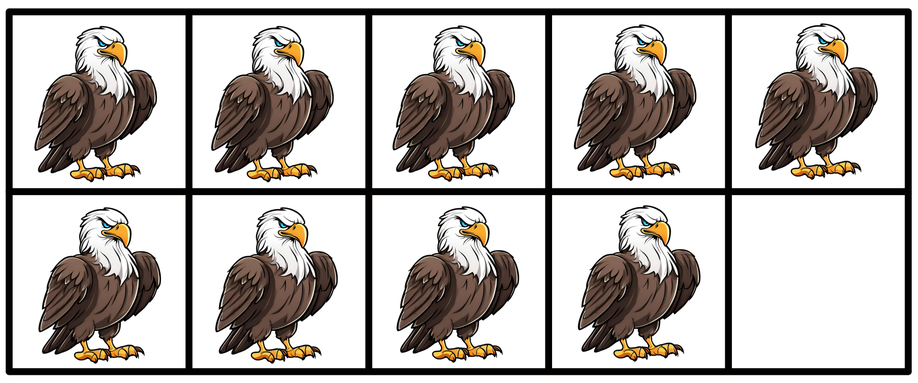

9 + = 10

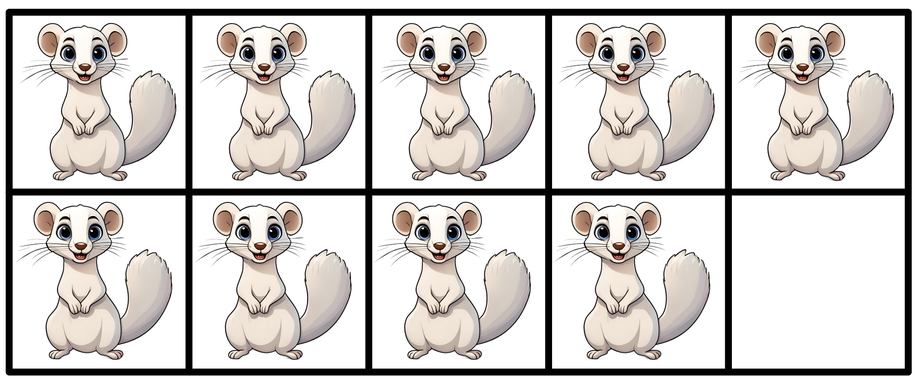

+ 1 = 10

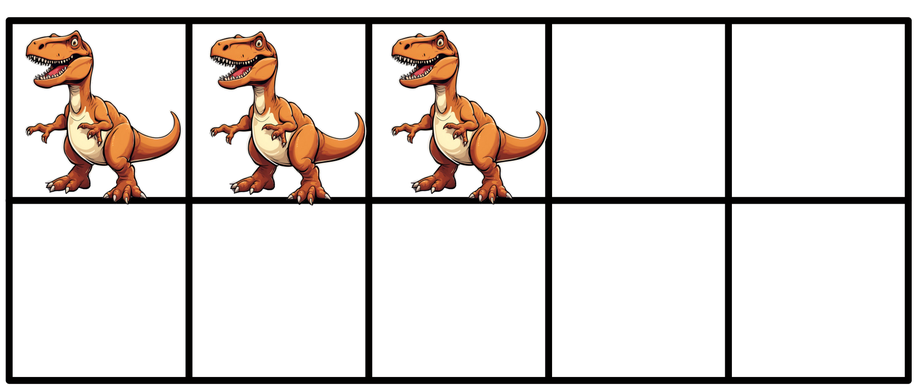

+ 7 = 10

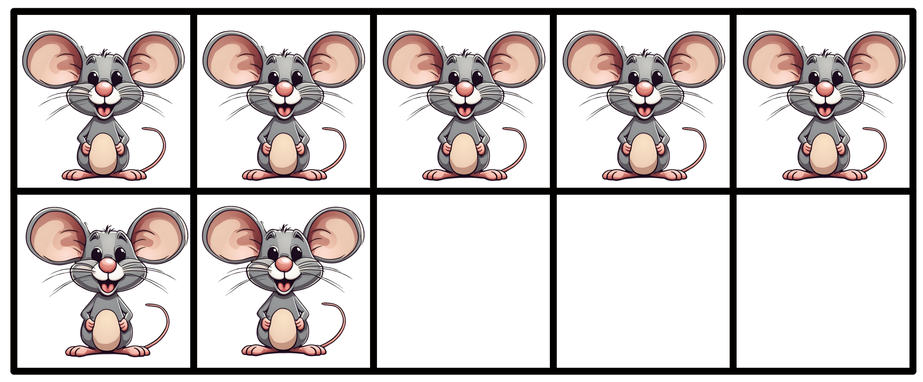

+ 3 = 10

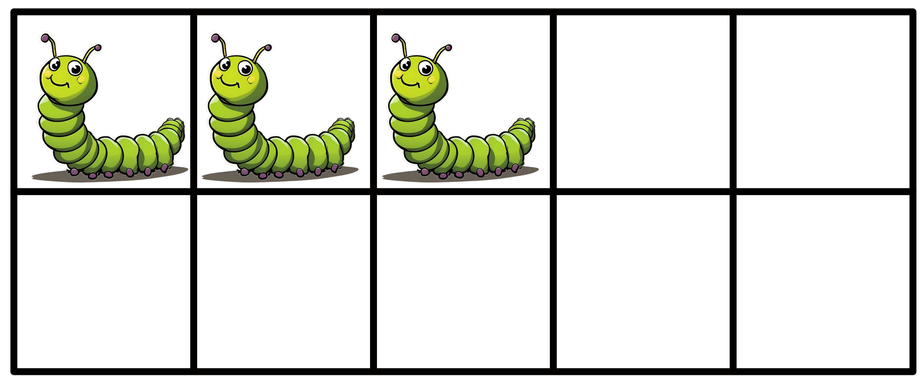

3 + = 10

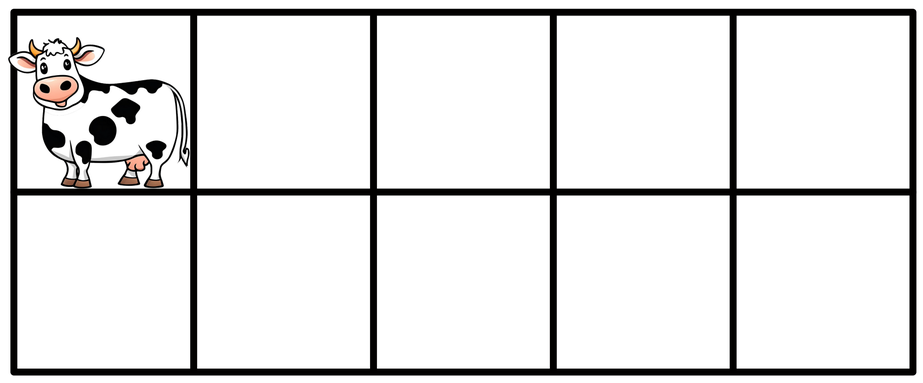

1 + = 10

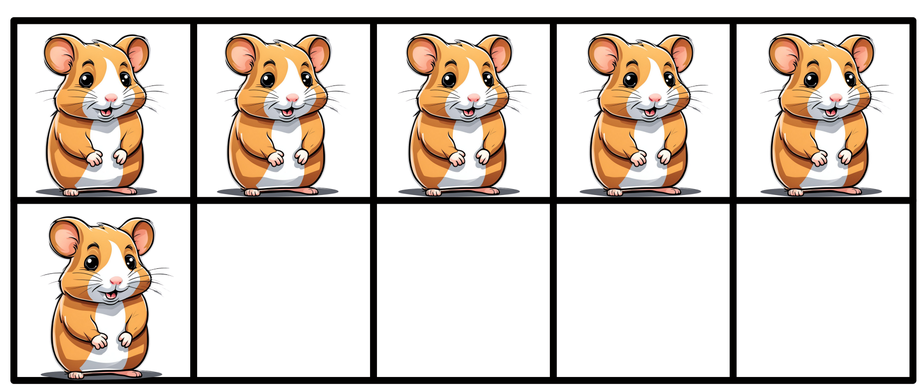

+ 4 = 10

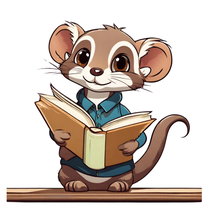

Base 10 Blocks - Making 10

Count the animals and the empty blocks to find the missing numbers that add up to 10.

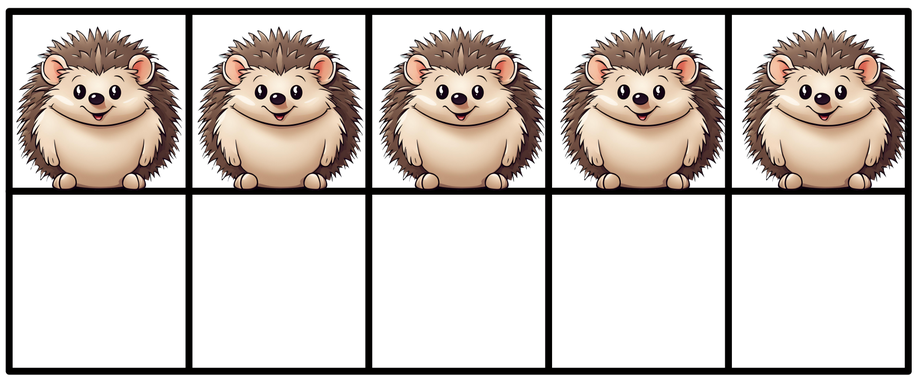

5 + 5 = 10

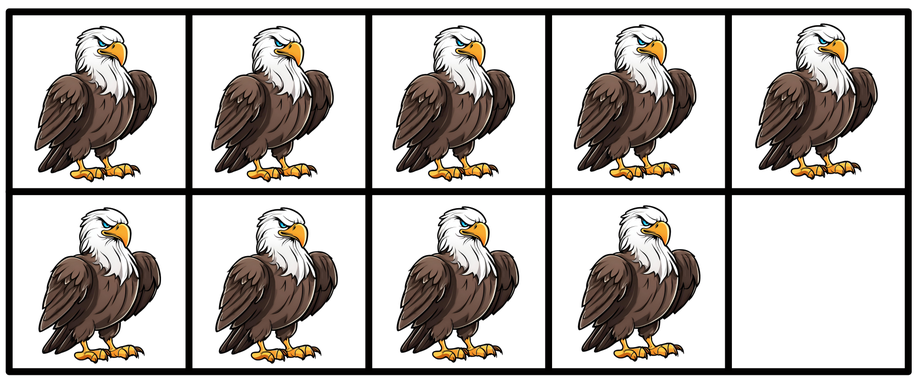

9 + 1 = 10

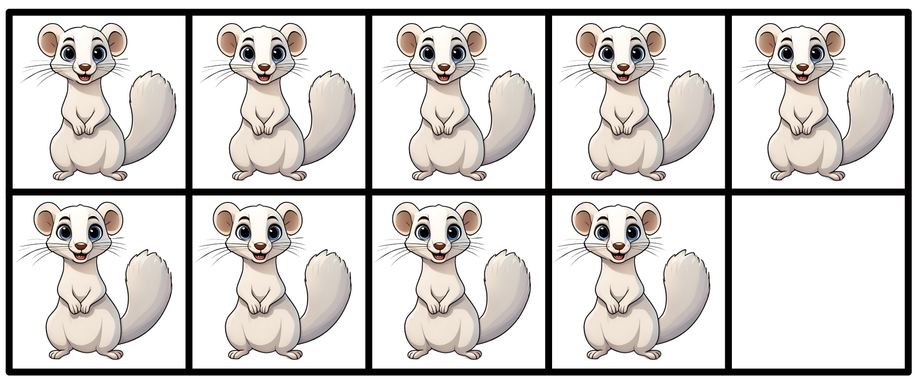

9 + 1 = 10

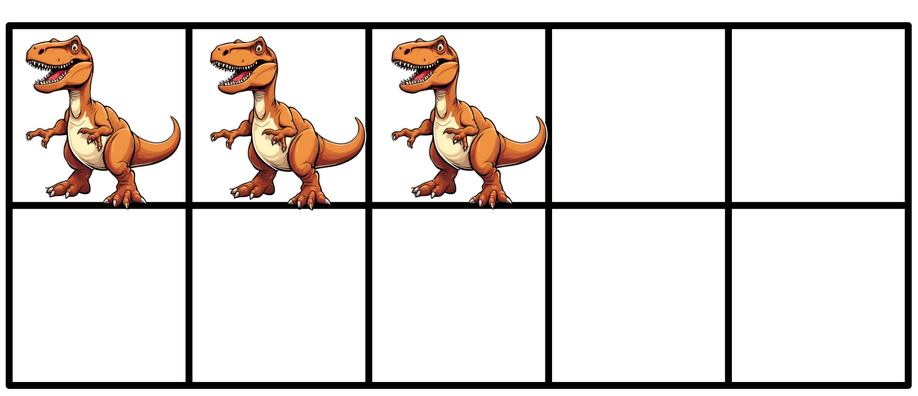

3 + 7 = 10

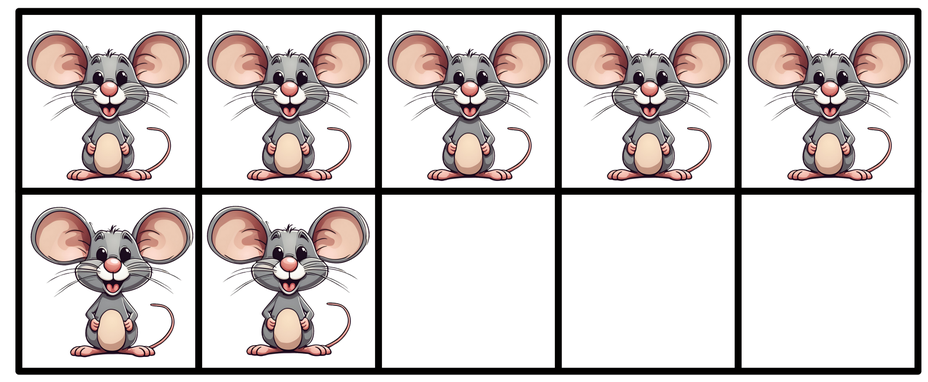

7 + 3 = 10

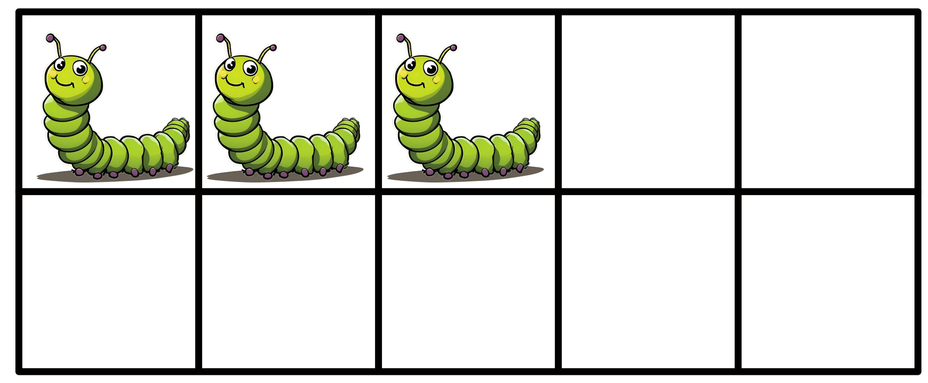

3 + 7 = 10

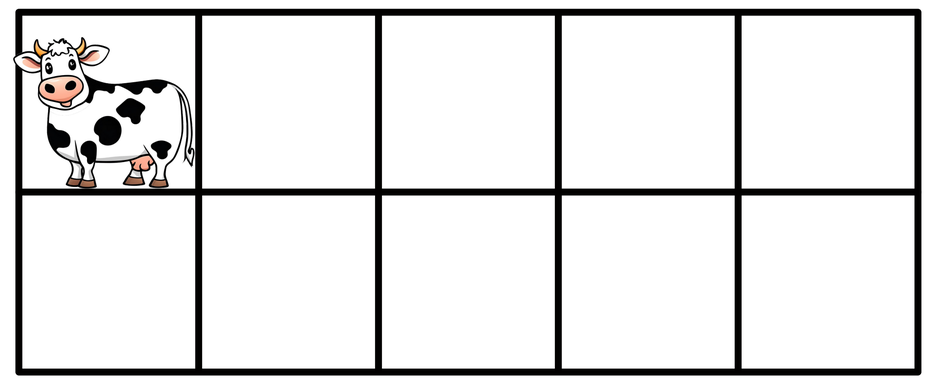

1 + 9 = 10

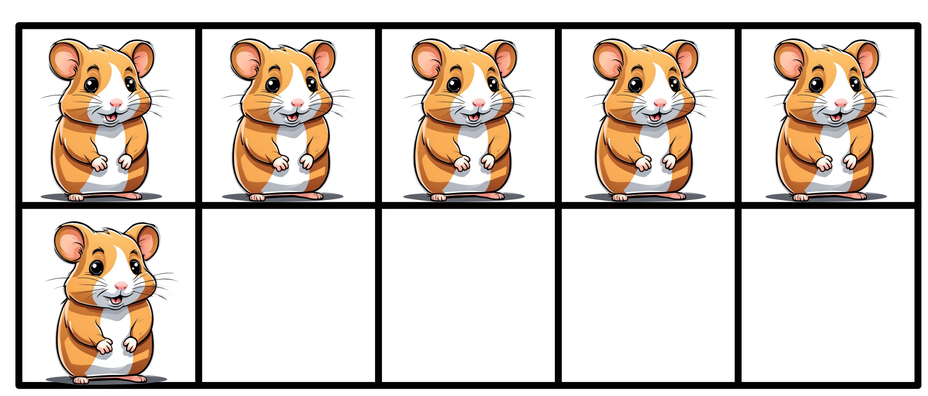

6 + 4 = 10