Base 10 Blocks - Counting

Count the beetles in the boxes, then write the number you see on the line below!

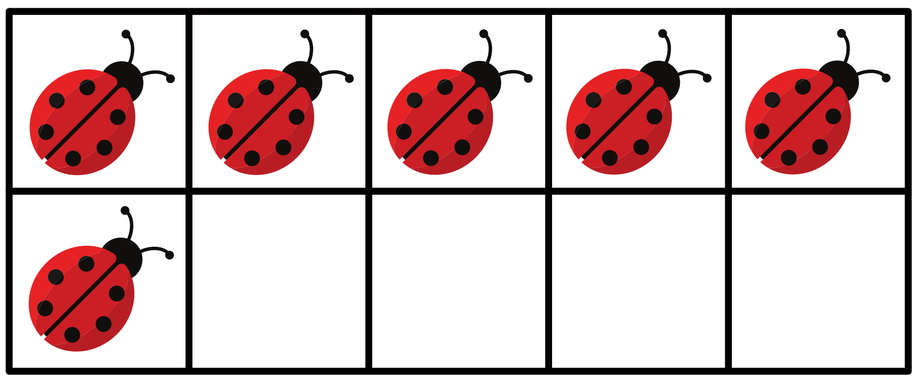

6

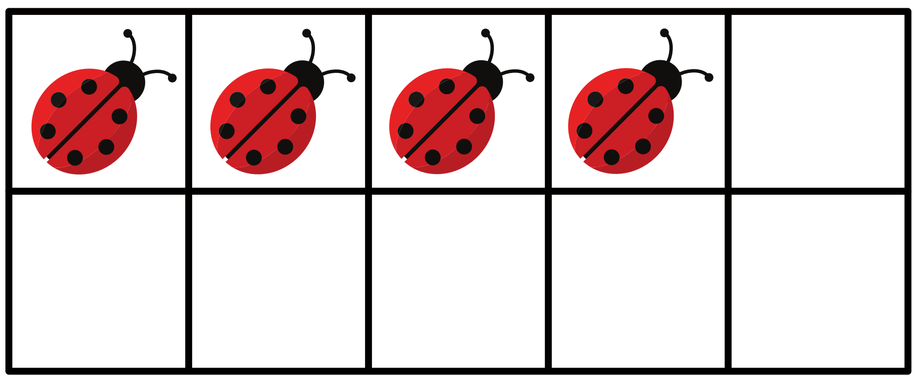

- - - - - - -

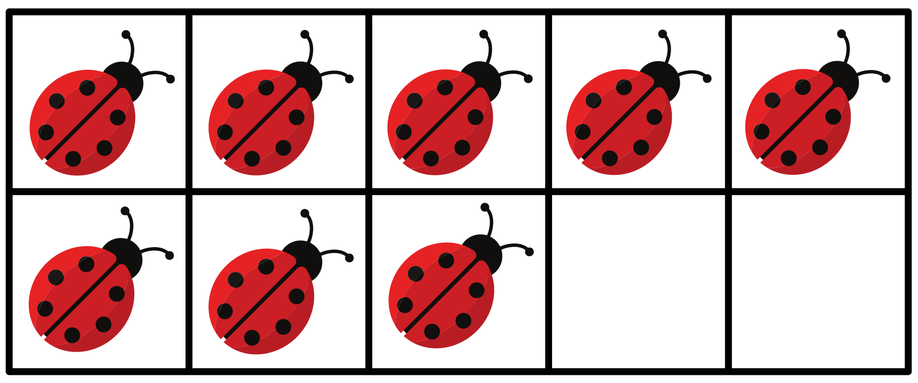

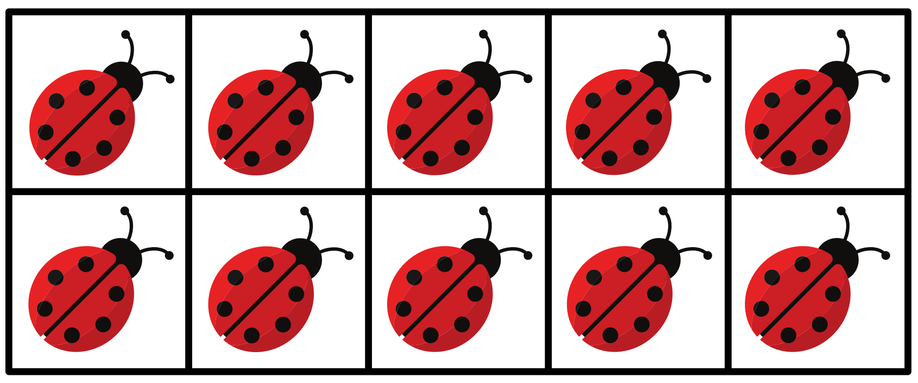

- - - - - - -

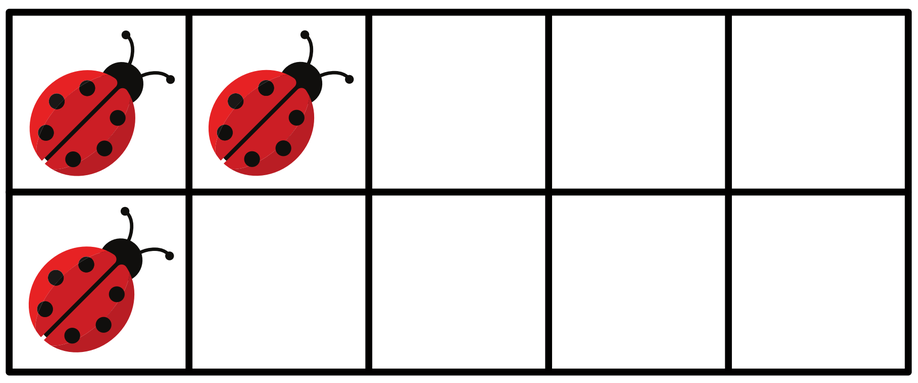

- - - - - - -

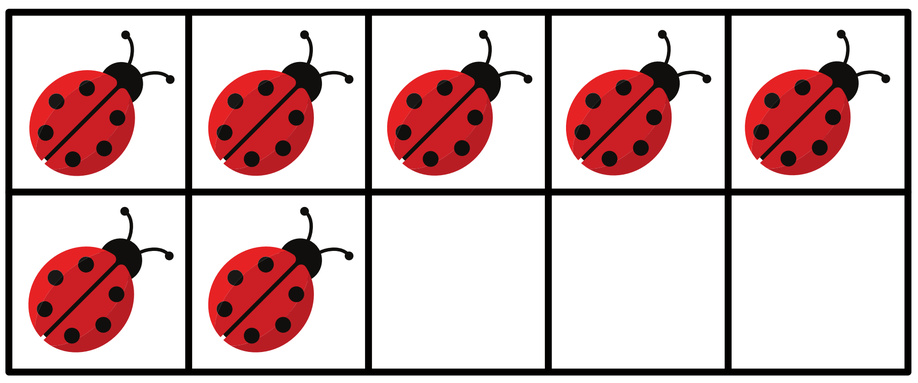

- - - - - - -

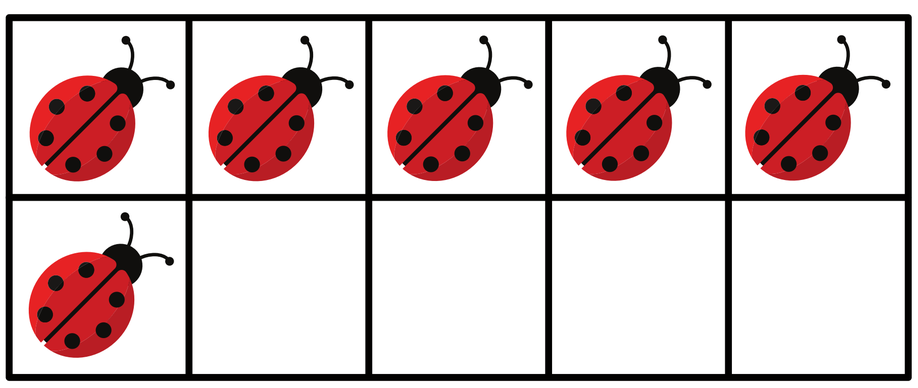

- - - - - - -

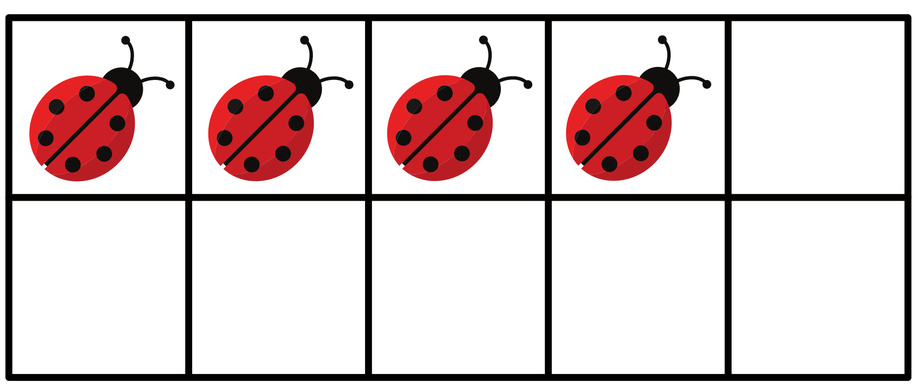

- - - - - - -

- - - - - - -

Base 10 Blocks - Counting

Count the beetles in the boxes, then write the number you see on the line below!

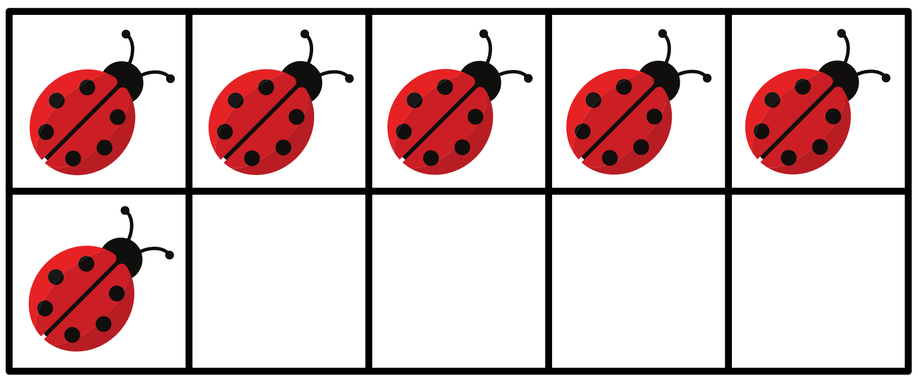

6

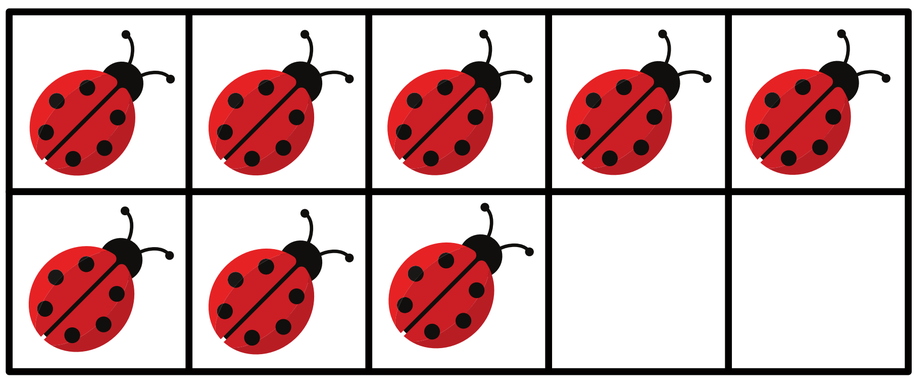

8

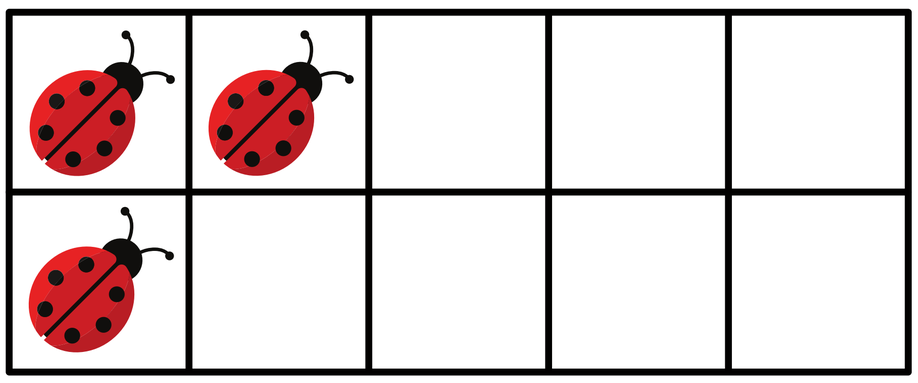

3

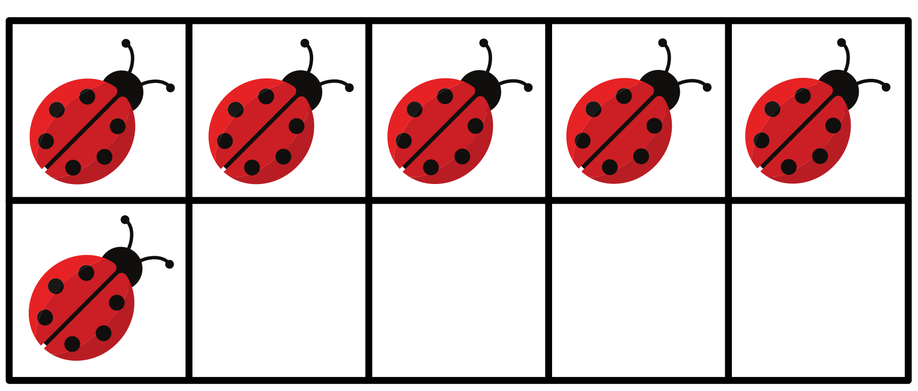

5

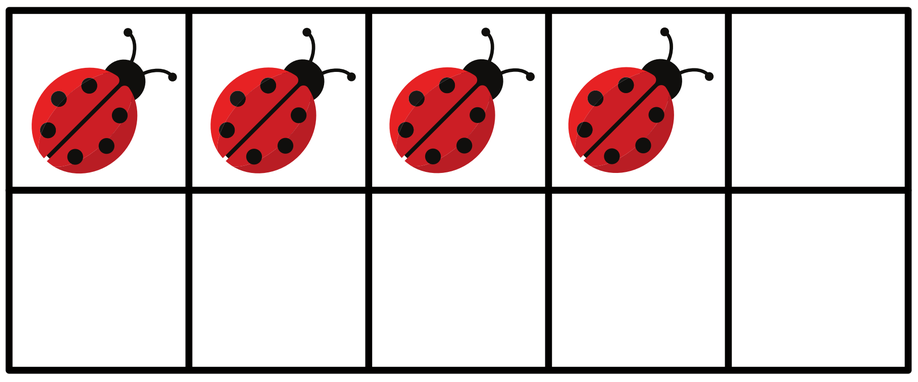

4

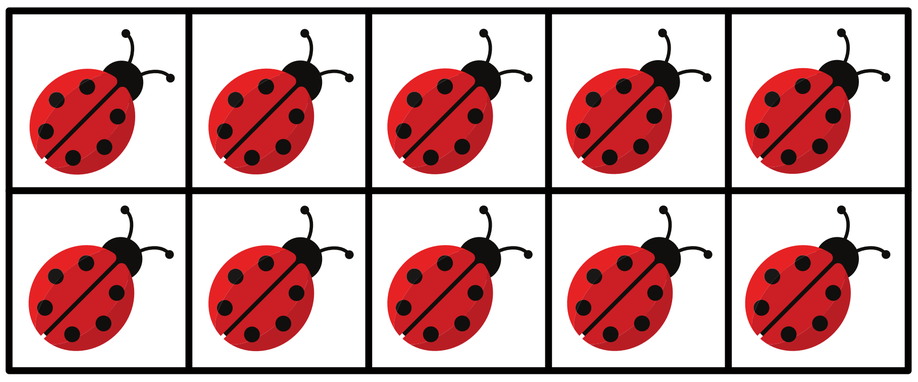

10

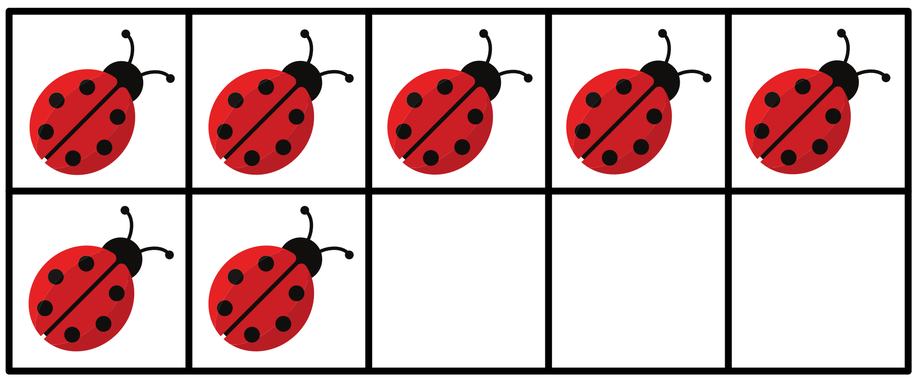

7

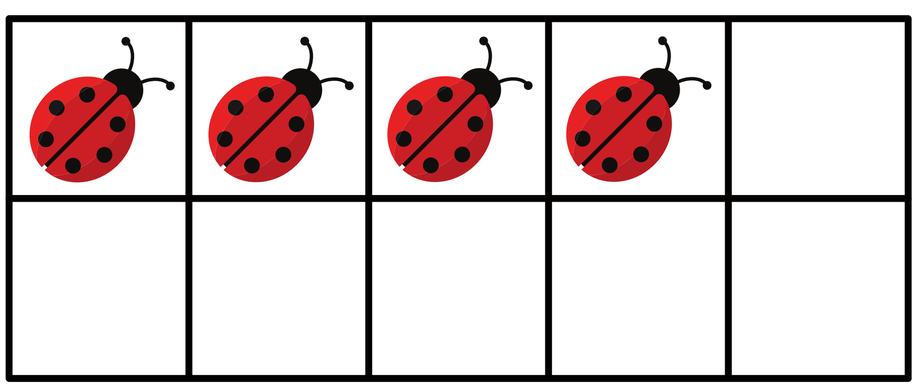

4