Base 10 Blocks - Counting

Count the wolves in the boxes, then write the number you see on the line below!

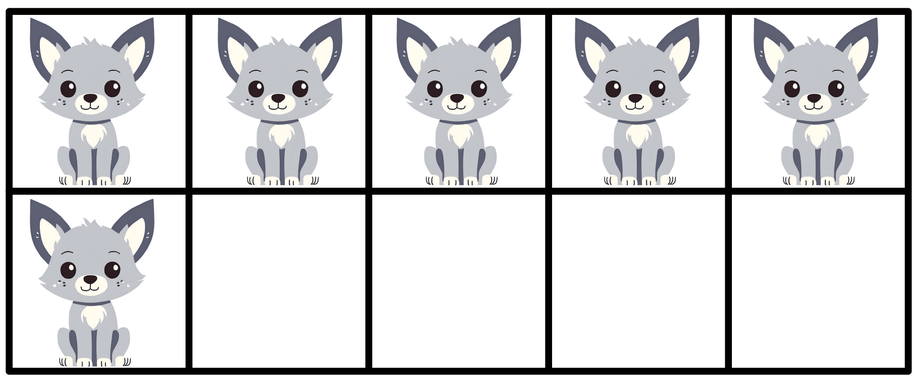

6

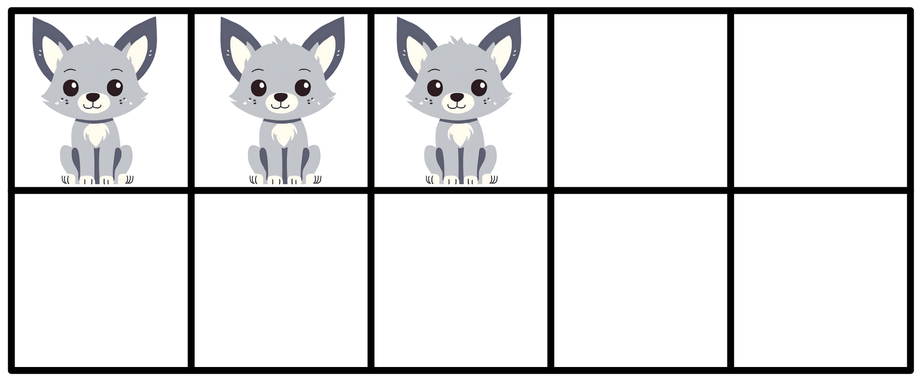

_ _ _ _ _ _ _

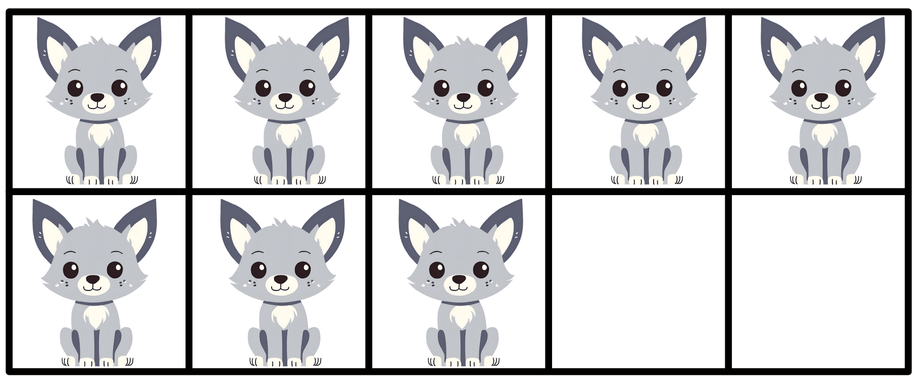

_ _ _ _ _ _ _

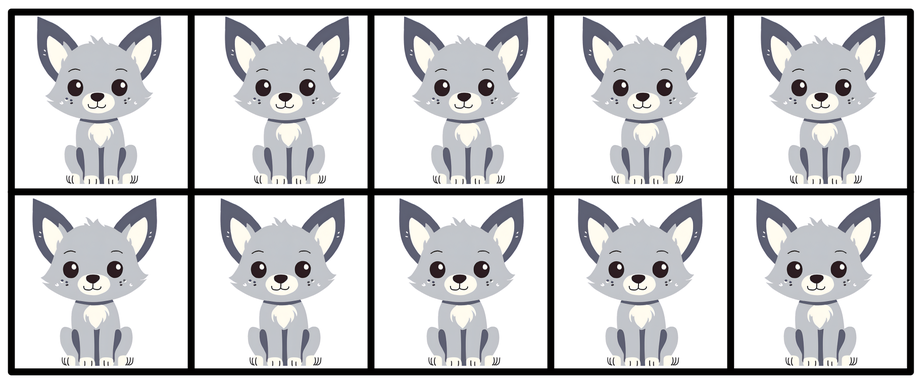

_ _ _ _ _ _ _

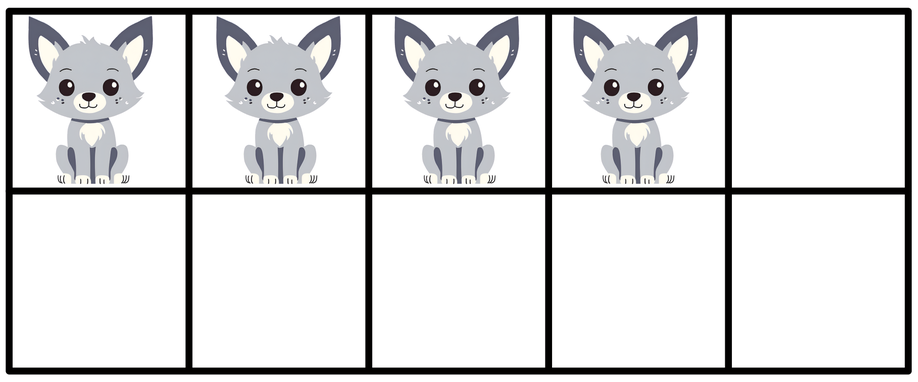

_ _ _ _ _ _ _

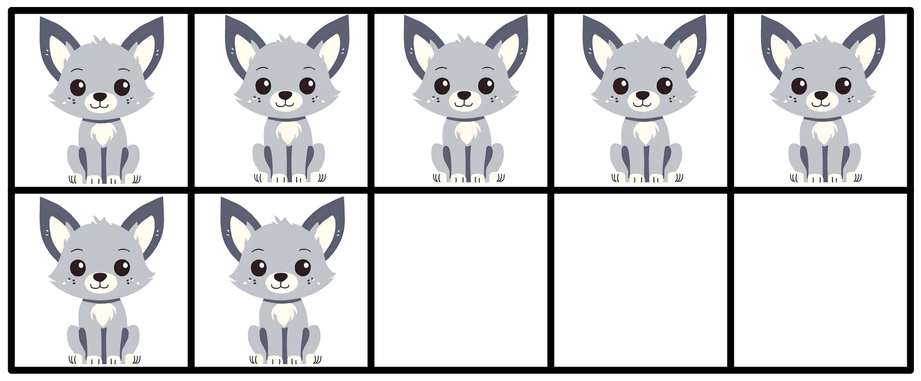

_ _ _ _ _ _ _

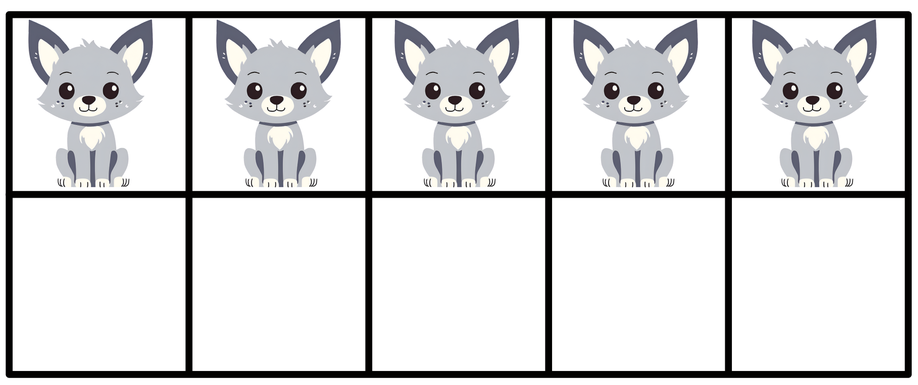

_ _ _ _ _ _ _

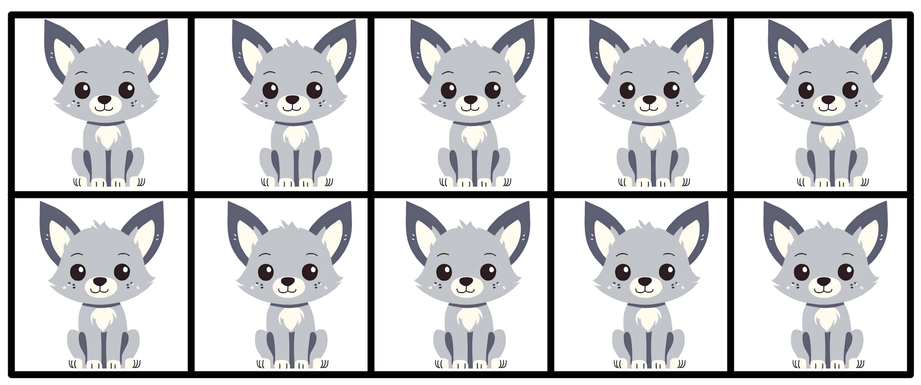

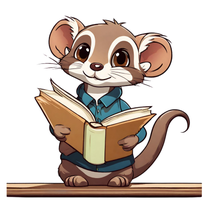

Base 10 Blocks - Counting

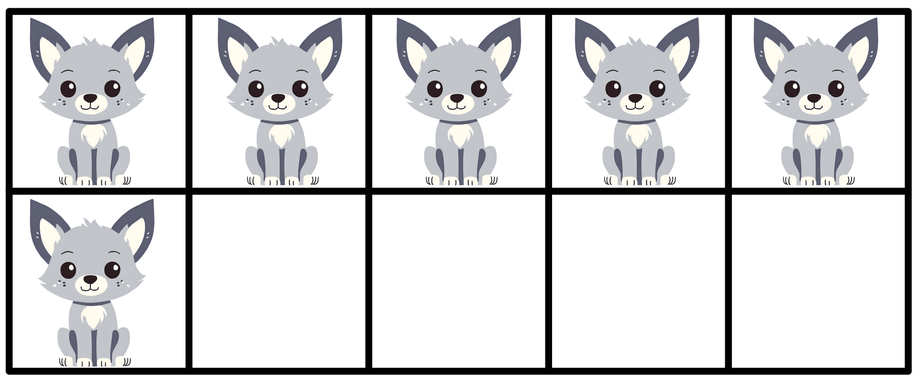

Count the wolves in the boxes, then write the number you see on the line below!

6

_ _ _ _ _ _

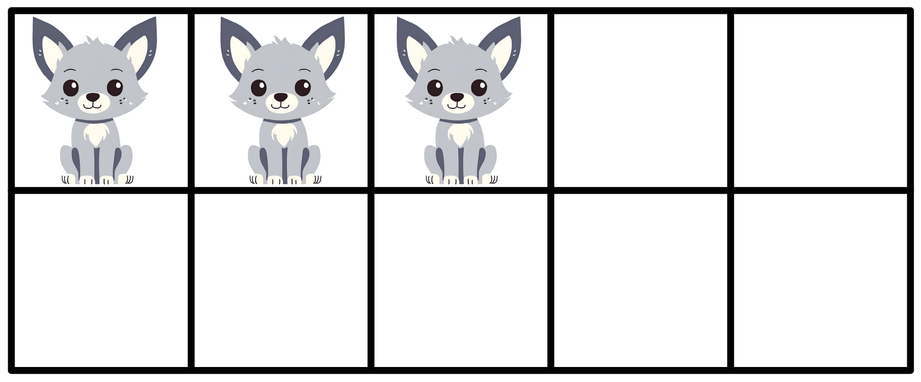

3

_ _ _ _ _ _

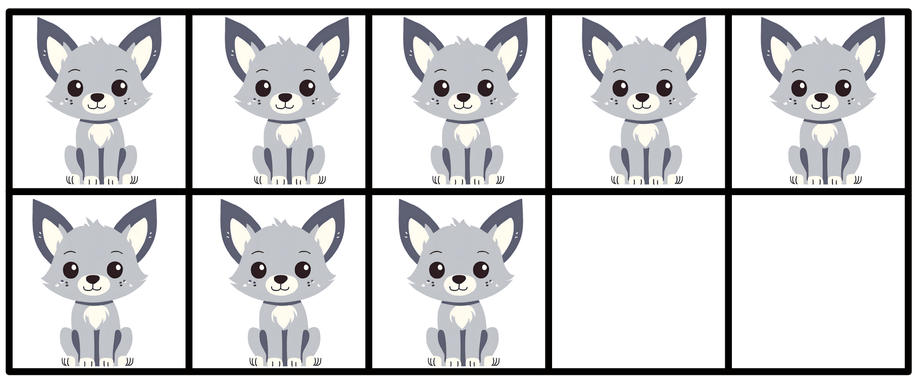

8

_ _ _ _ _ _

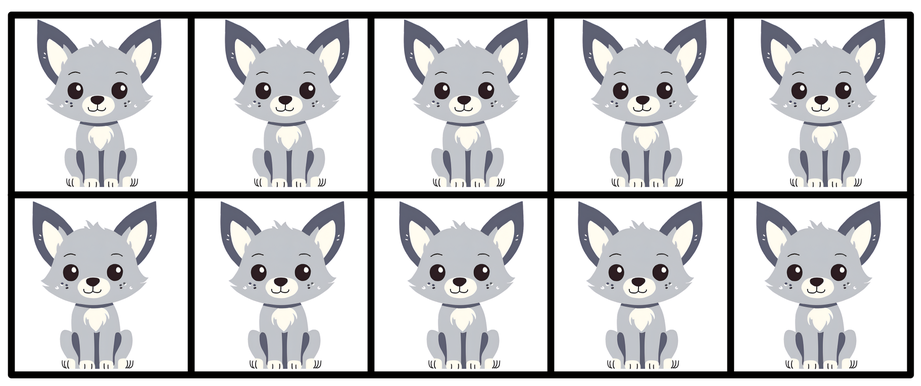

10

_ _ _ _ _ _

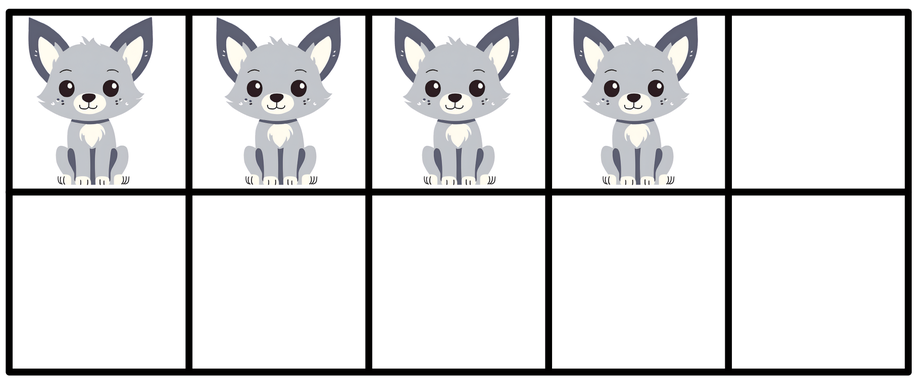

4

_ _ _ _ _ _

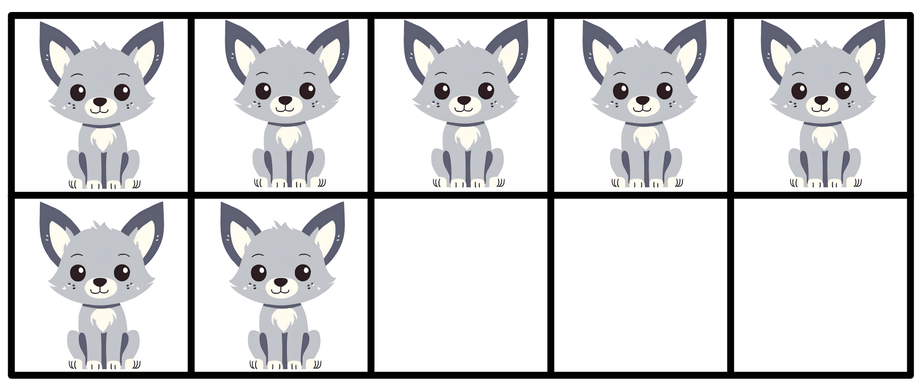

7

_ _ _ _ _ _

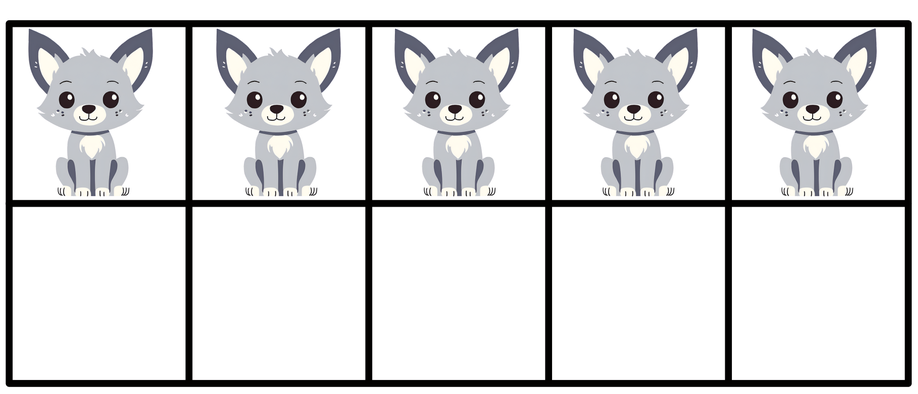

5

_ _ _ _ _ _

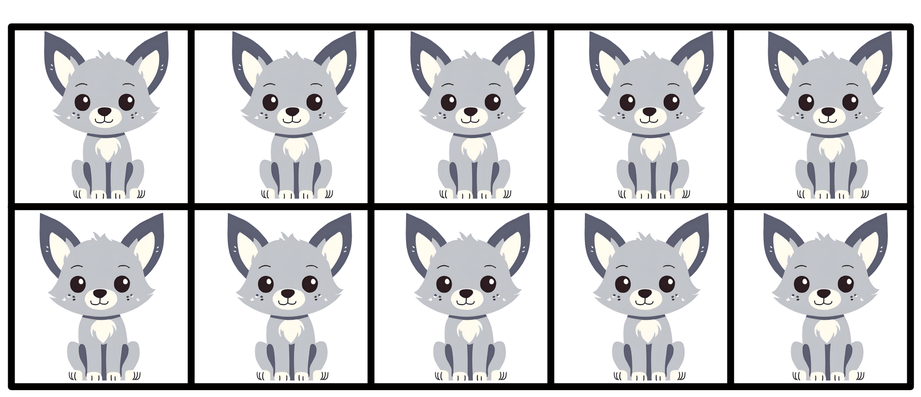

7

_ _ _ _ _ _

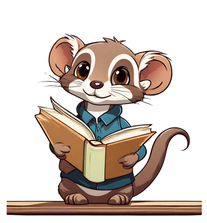