Base 10 Blocks - Counting

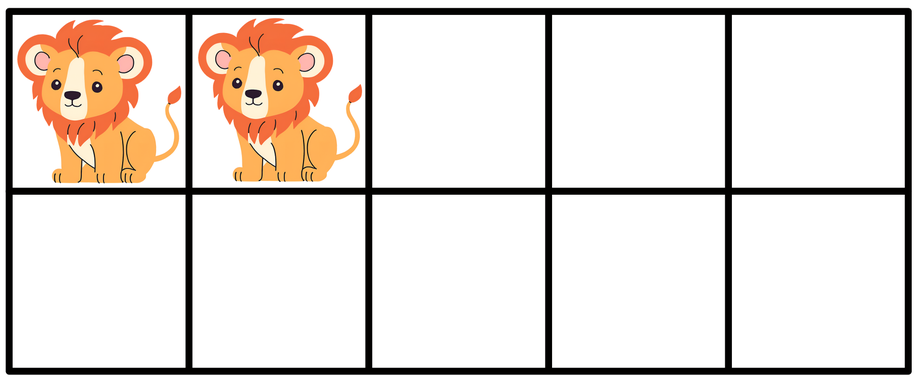

Count the lions in the boxes, then write the number you see on the line below!

2

_ _ _ _ _ _ _

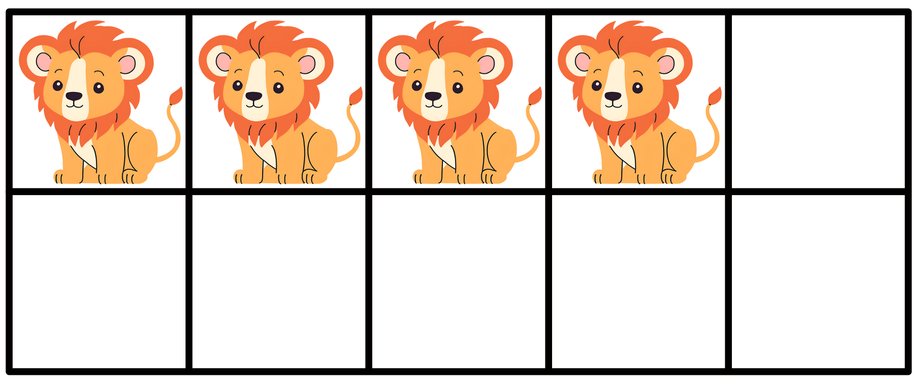

_ _ _ _ _ _ _

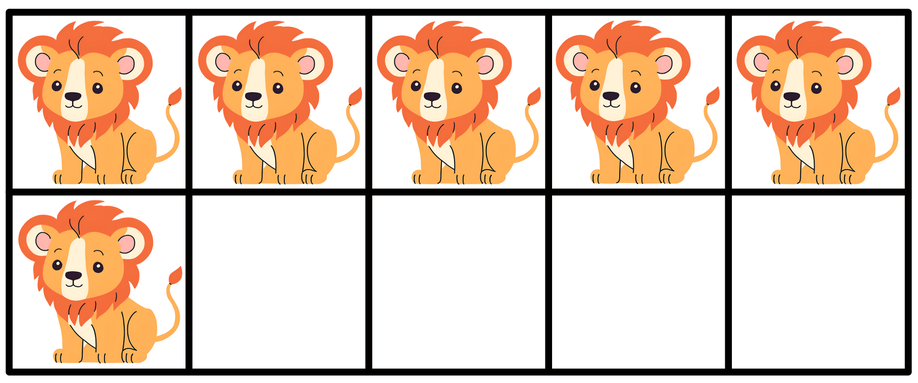

_ _ _ _ _ _ _

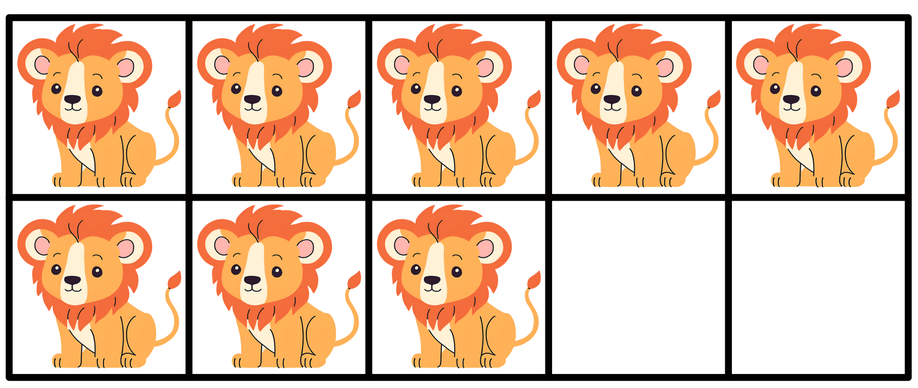

_ _ _ _ _ _ _

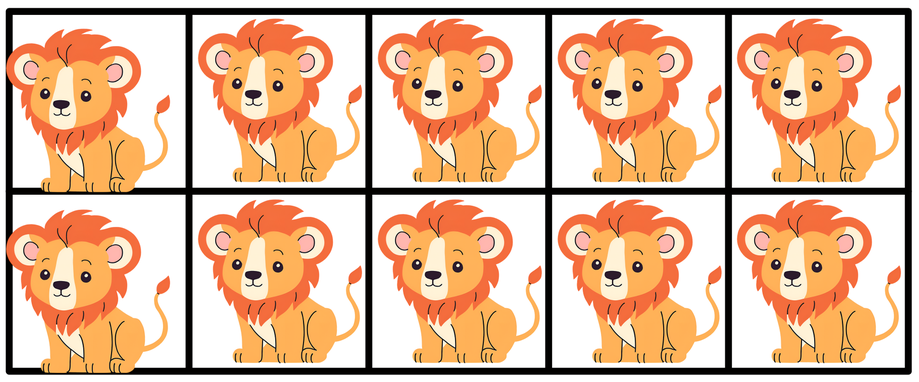

_ _ _ _ _ _ _

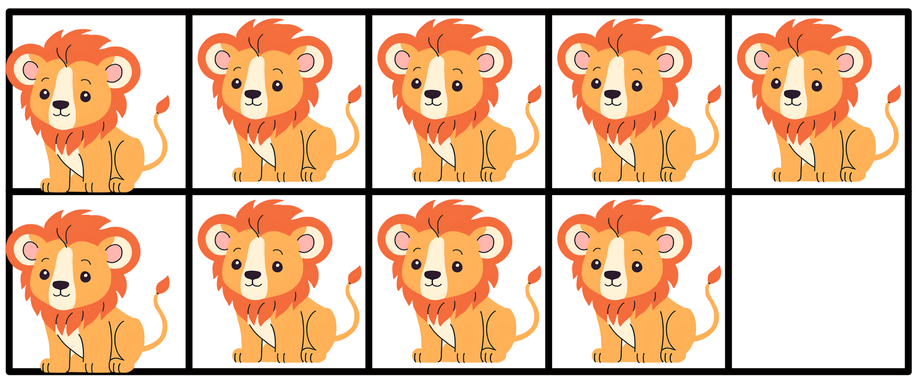

_ _ _ _ _ _ _

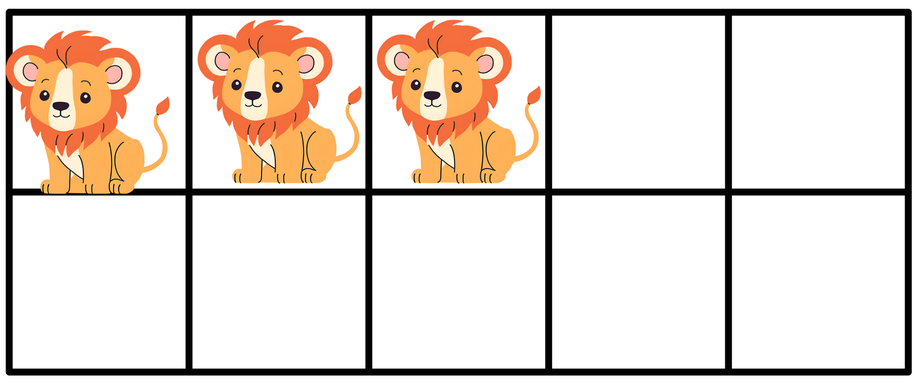

_ _ _ _ _ _ _

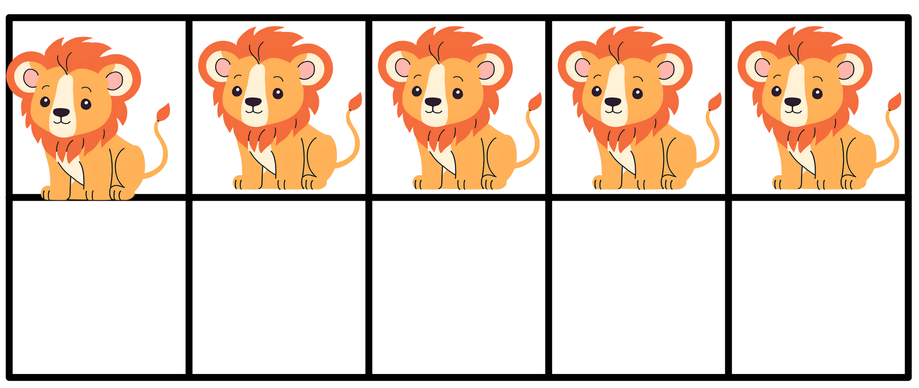

_ _ _ _ _ _ _

Base 10 Blocks - Counting

Count the lions in the boxes, then write the number you see on the line below!

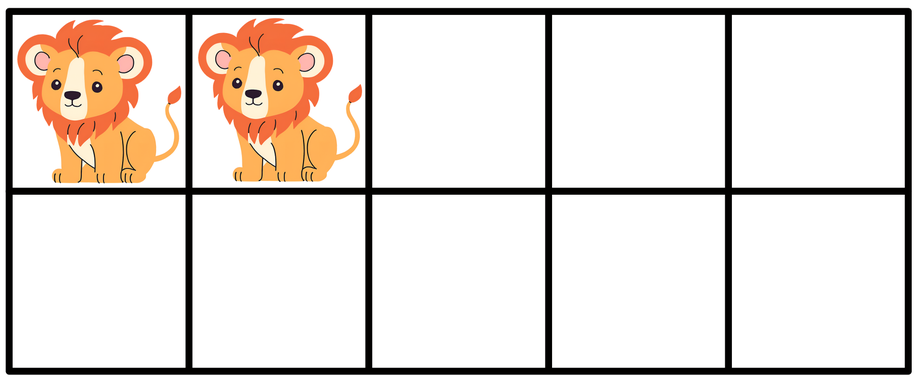

2

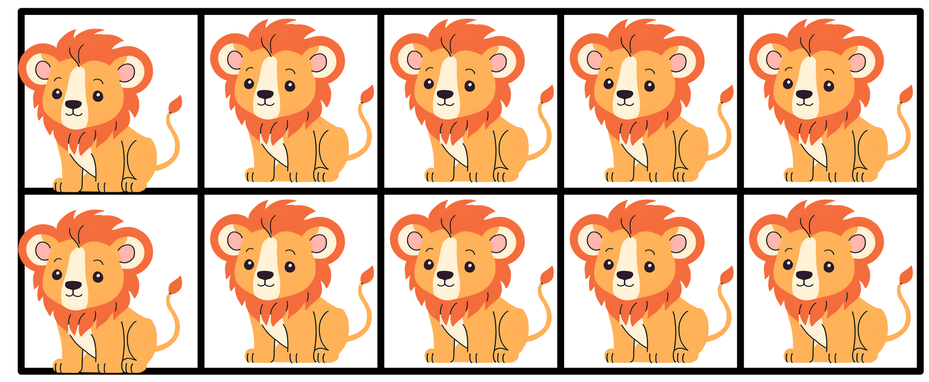

10

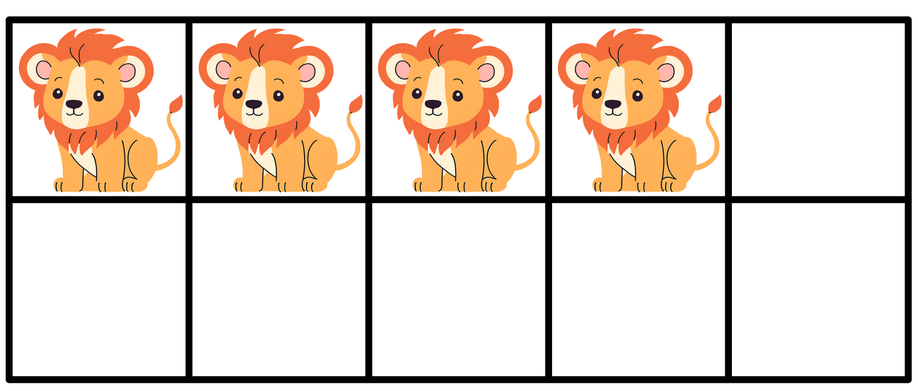

4

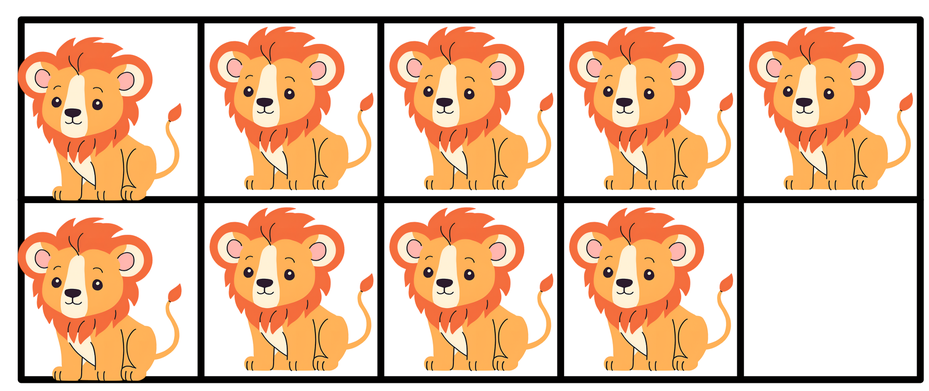

9

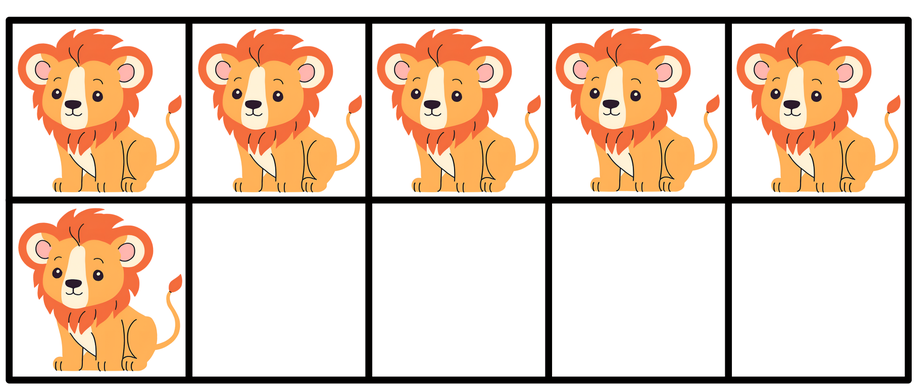

6

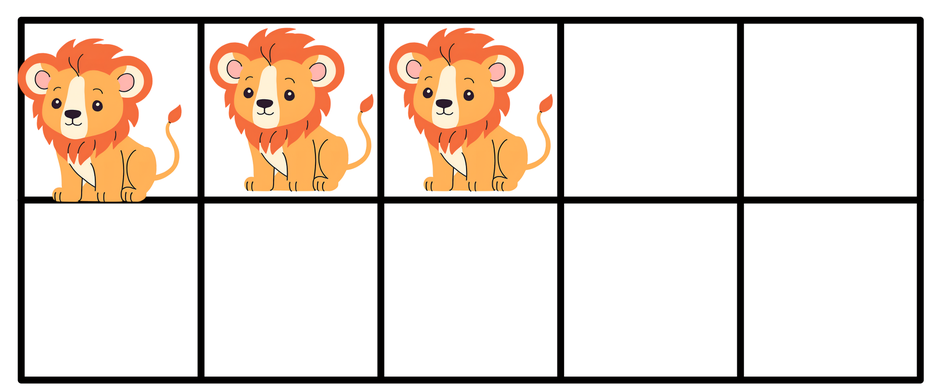

3

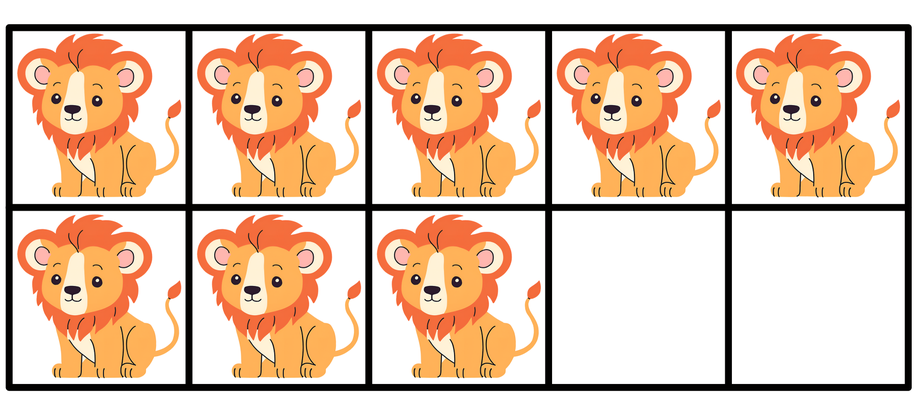

8

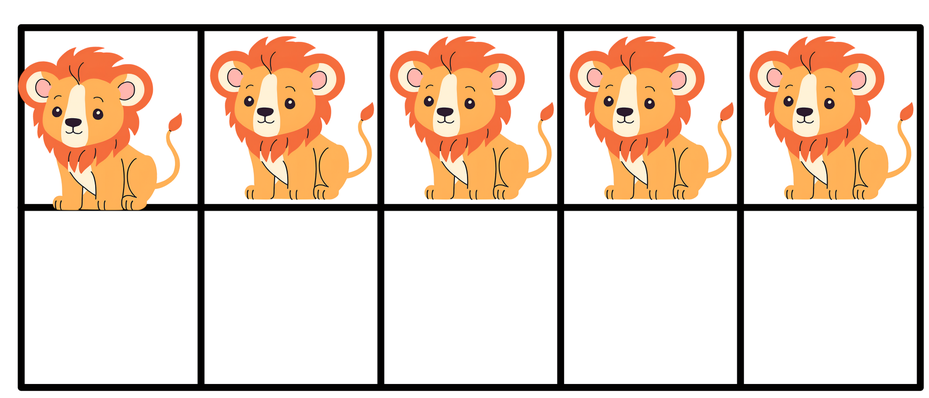

5