Base 10 Blocks - Counting

Count the birds in the boxes, then write the number you see on the line below!

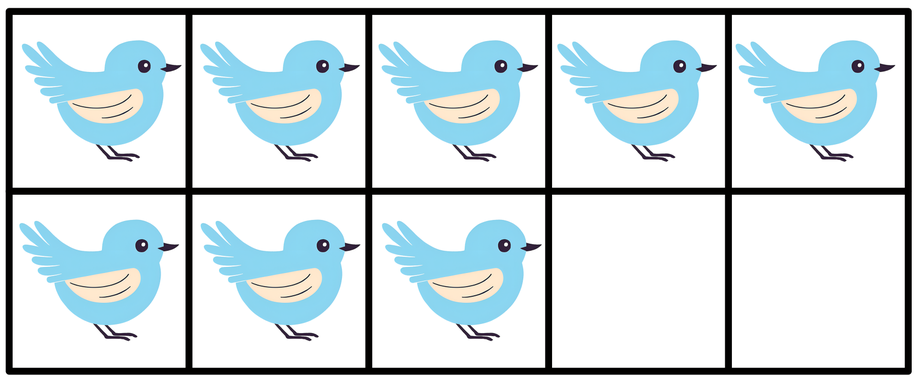

8

- - - - - - -

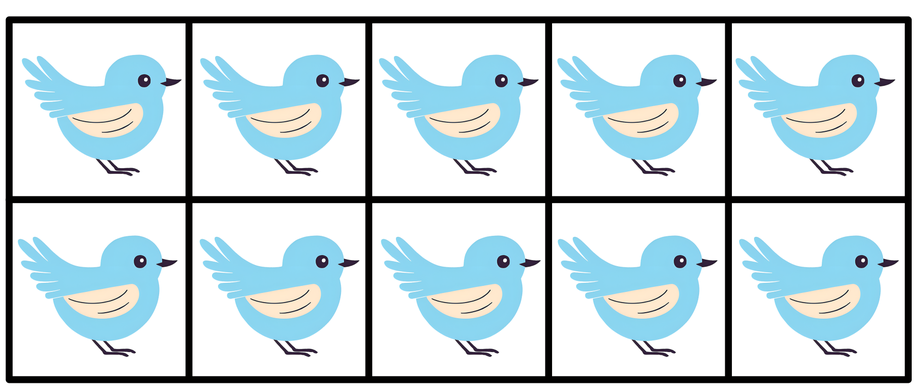

- - - - - - -

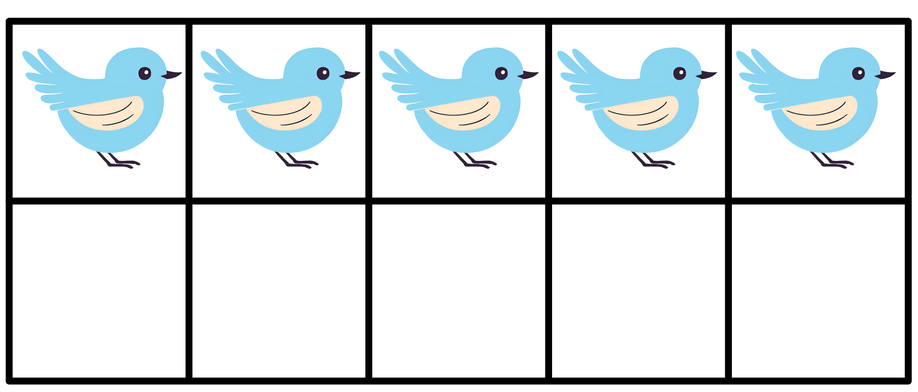

- - - - - - -

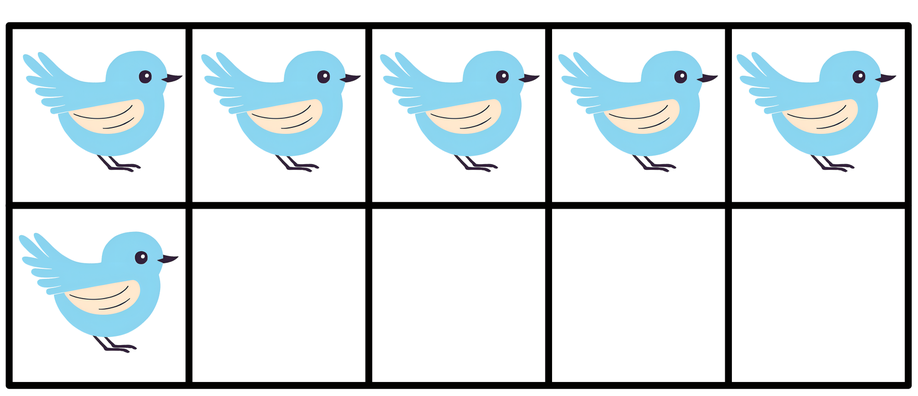

- - - - - - -

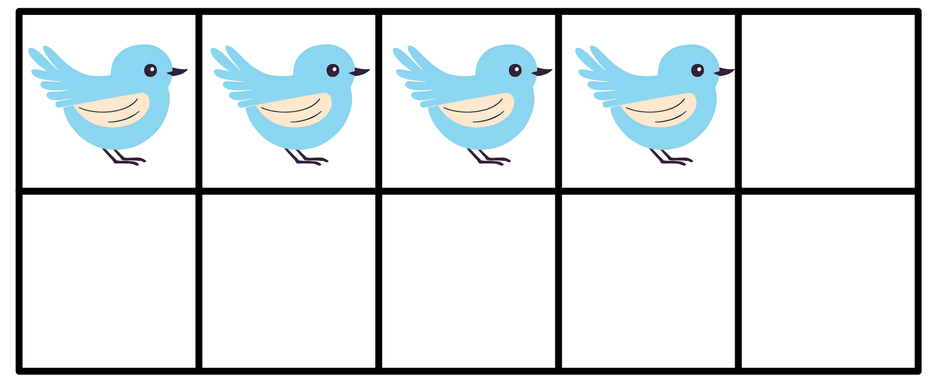

- - - - - - -

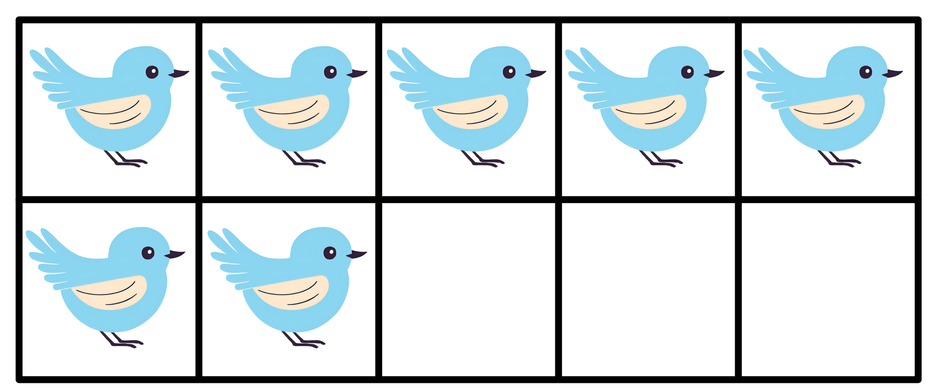

- - - - - - -

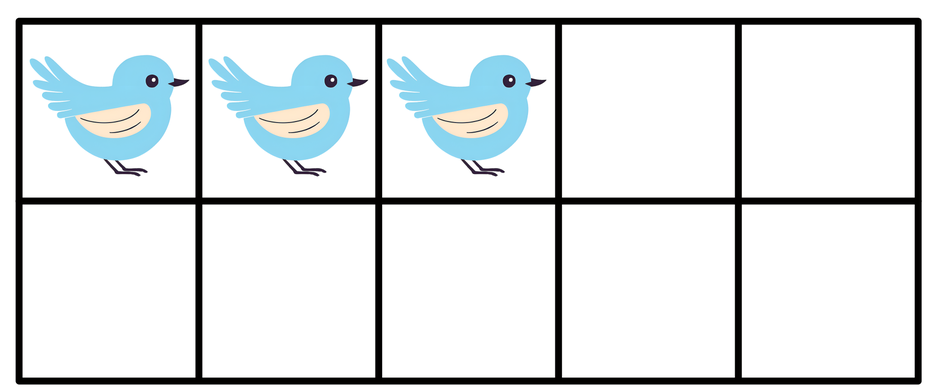

- - - - - - -

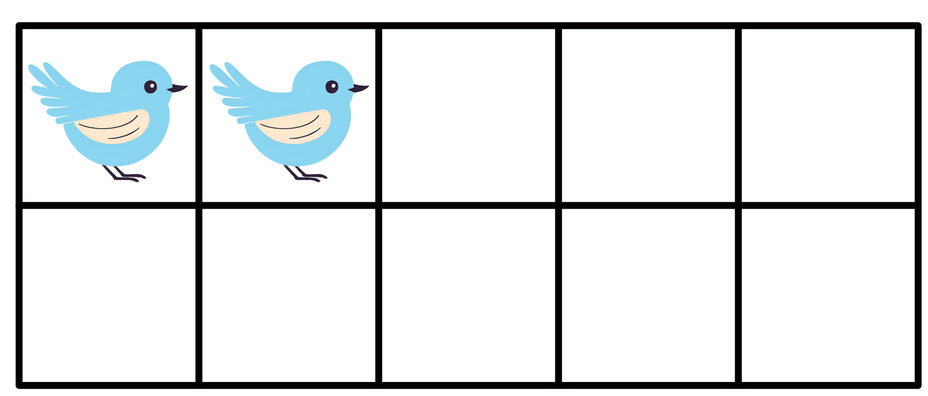

Base 10 Blocks - Counting

Count the birds in the boxes, then write the number you see on the line below!

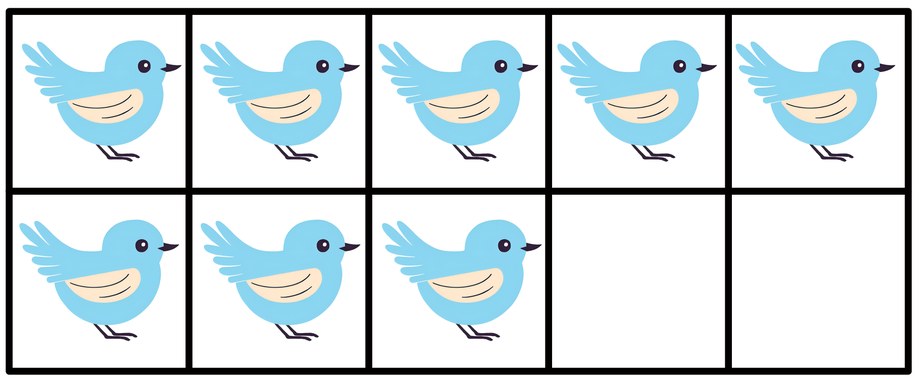

8

_ _ _ _ _ _

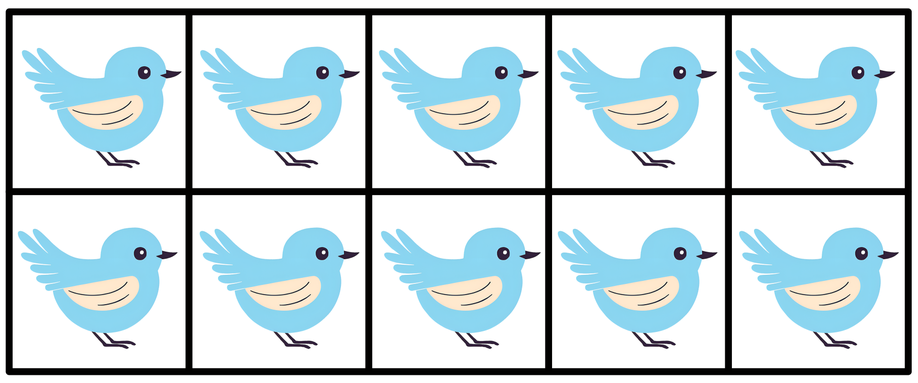

10

_ _ _ _ _ _

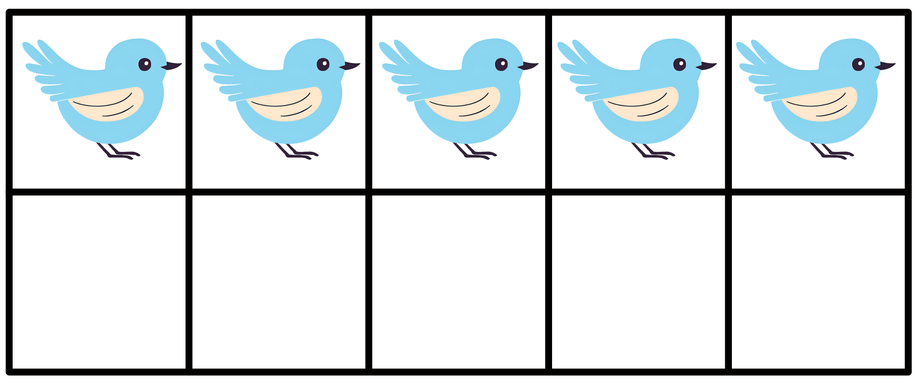

6

_ _ _ _ _ _

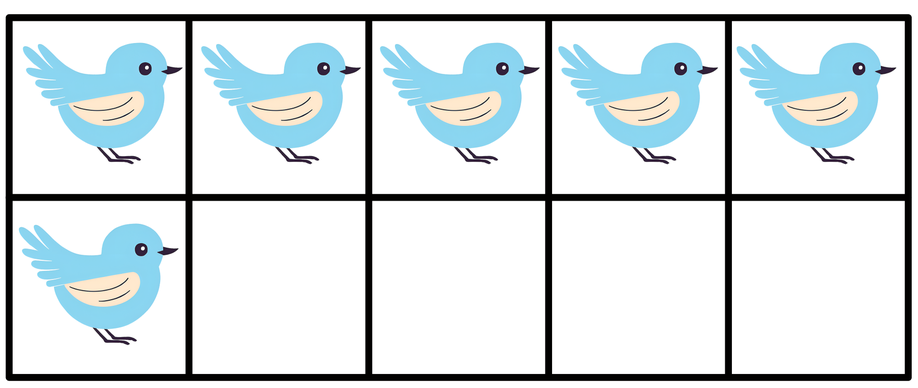

_ _ _ _ _ _

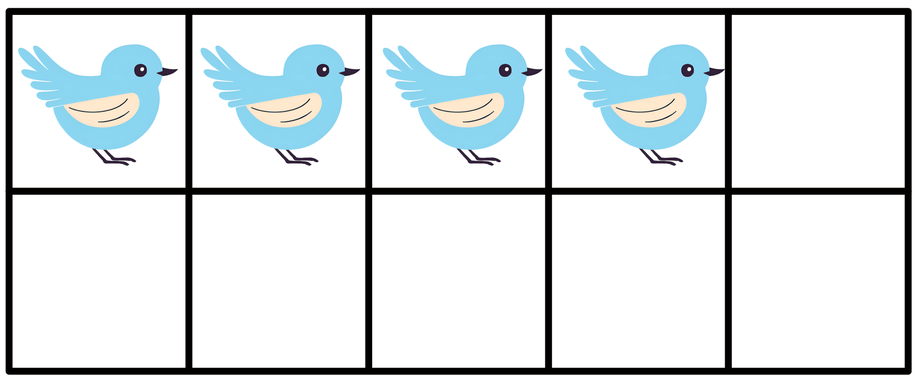

4

_ _ _ _ _ _

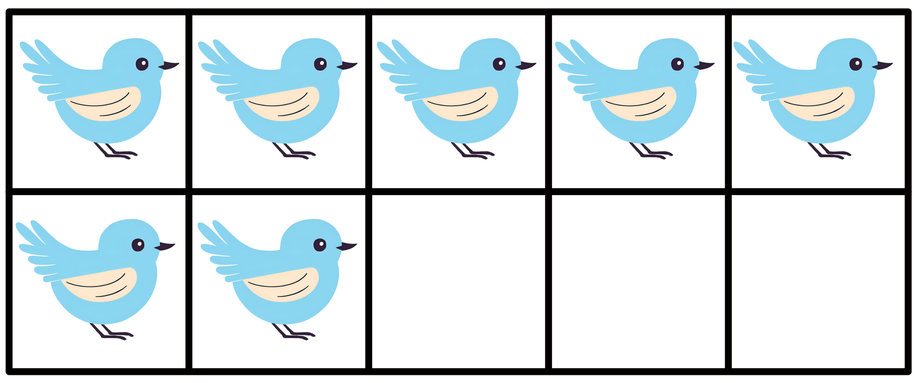

7

_ _ _ _ _ _

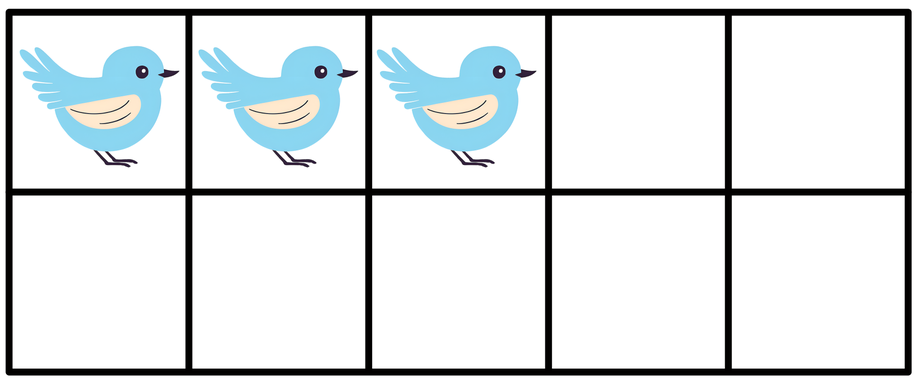

2

_ _ _ _ _ _

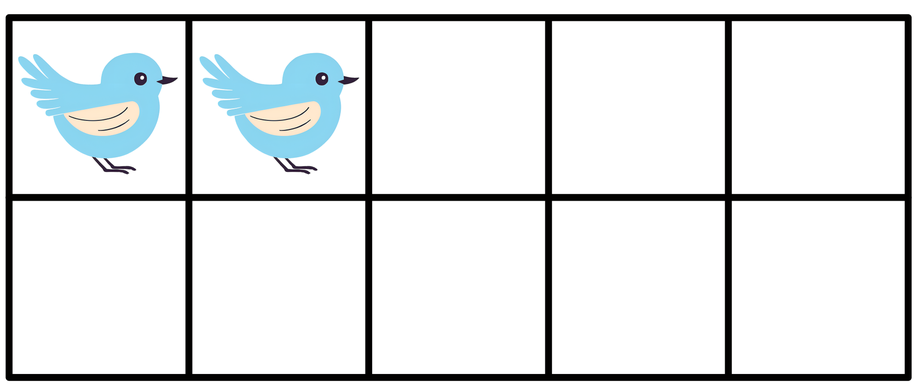

_ _ _ _ _ _