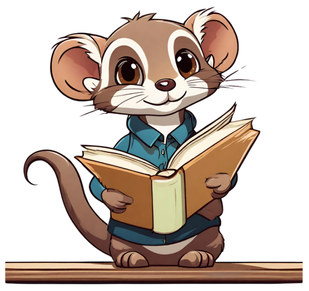

Subtraction

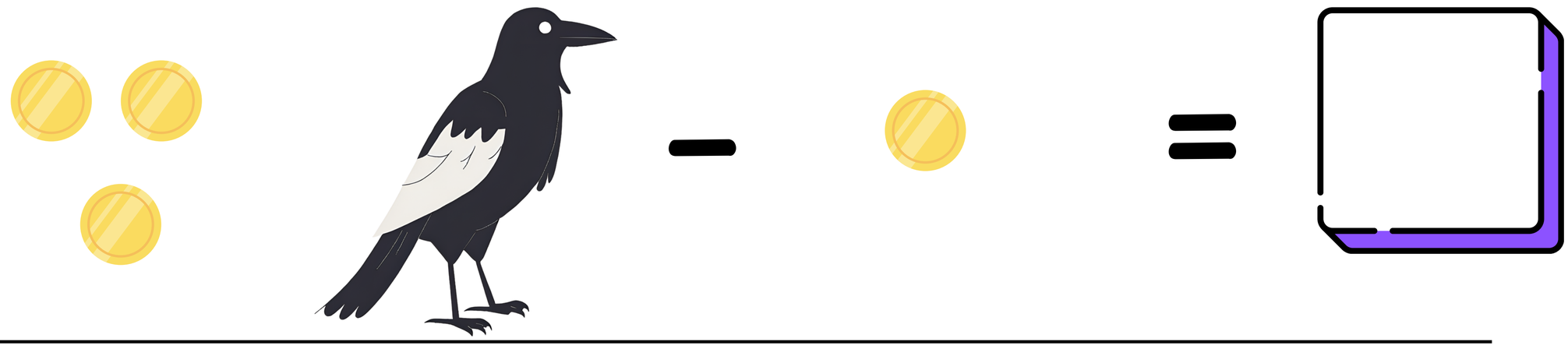

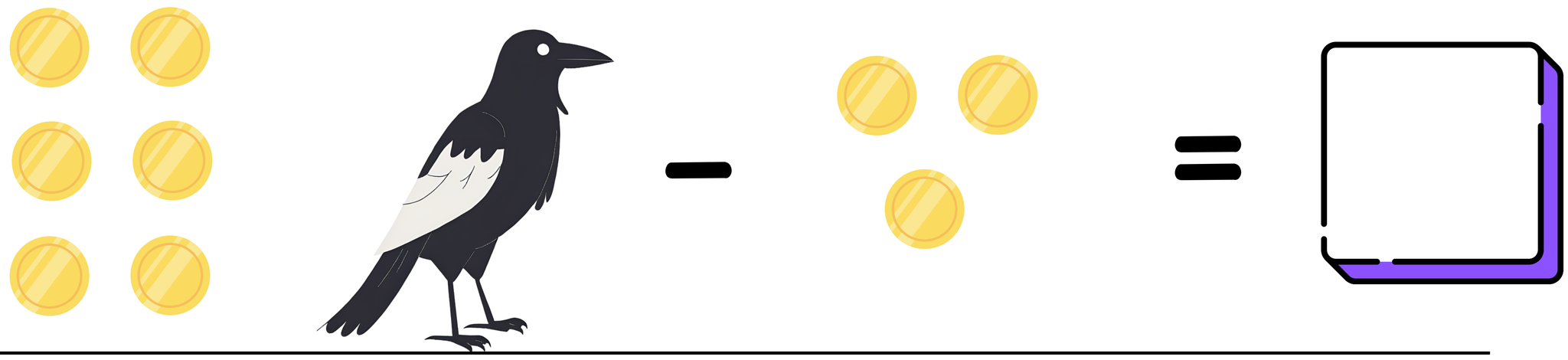

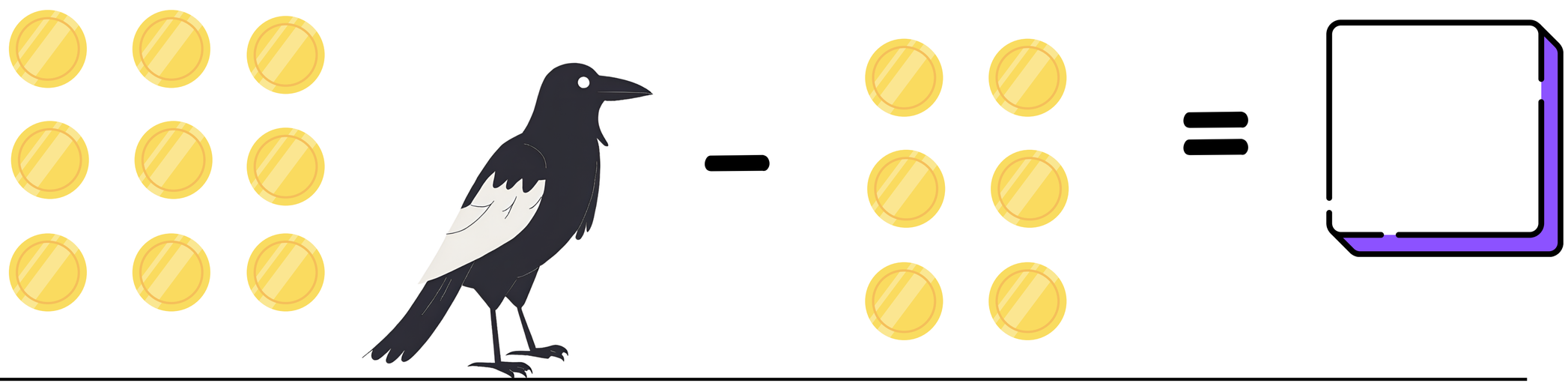

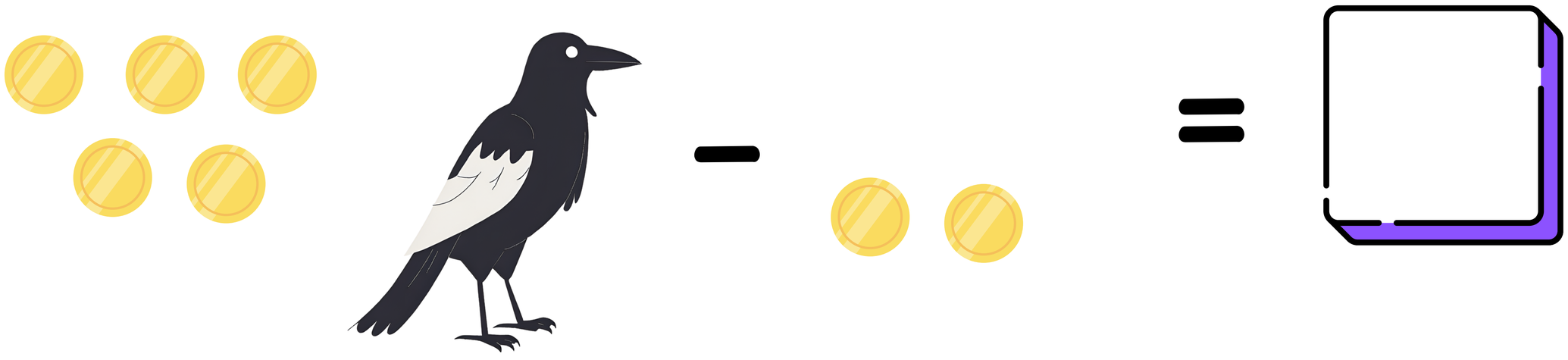

Count the gold coins, subtract the number stolen by the magpies, and write the remaining amount in the box.

©SmartStoatWorksheets.com