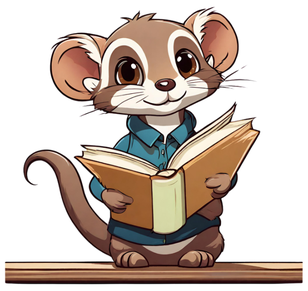

Subtraction Word Problems

Write down the math in the blank fields to show how many objects or animals are left

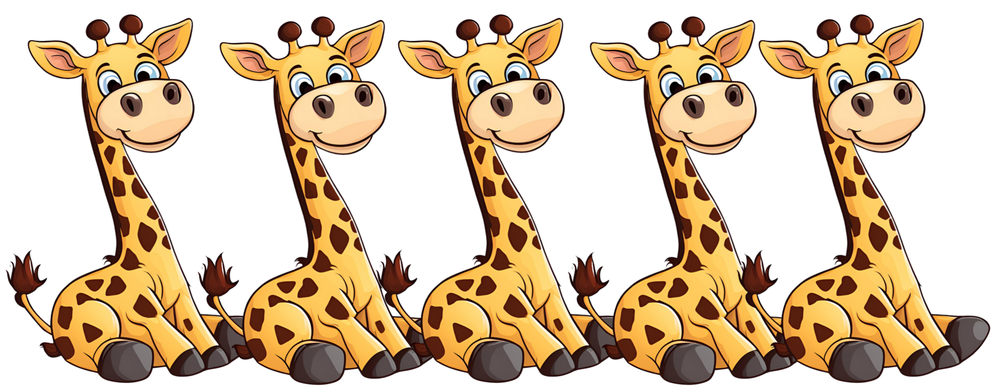

In the jungle, there are 5 giraffes. One giraffe goes to sleep. How many giraffes are still awake?

____ - ____ = ____

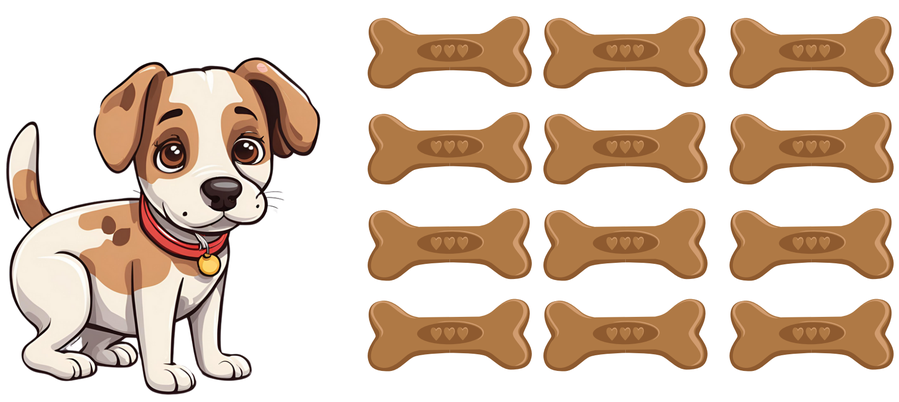

If you have 12 dog treats and you feed 9 to a dog, how many treats do you have left?

____ - ____ = ____

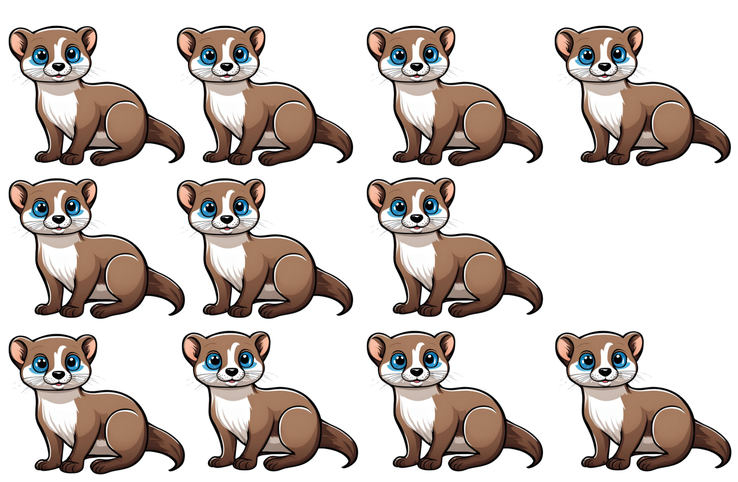

In the forest, 11 stoats are playing hide-and-seek. 6 stoats have been found. How many stoats are still hiding?

____ - ____ = ____

©SmartStoatWorksheets.com