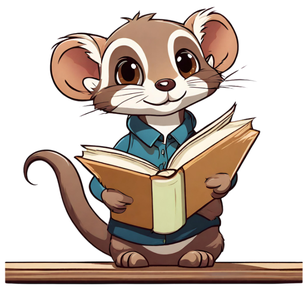

Subtraction Word Problems

Write down the math in the blank fields to show how many objects or animals are left

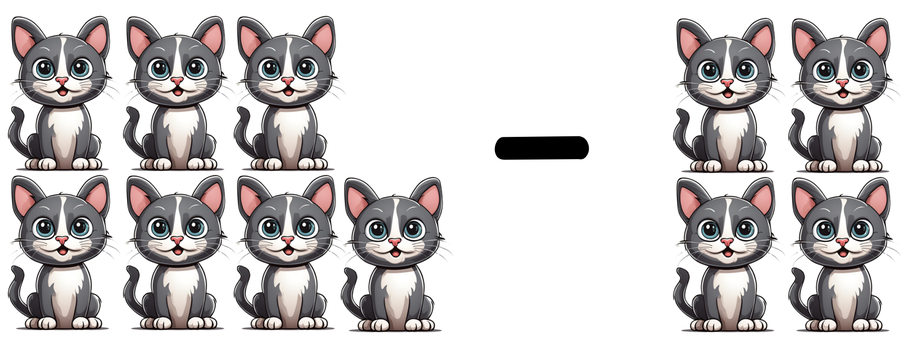

In the alley, there were 7 stray cats scavenging for food. 4 cats were lured away by a nearby fish market. How many stray cats are still in the alley?

____ - ____ = ____

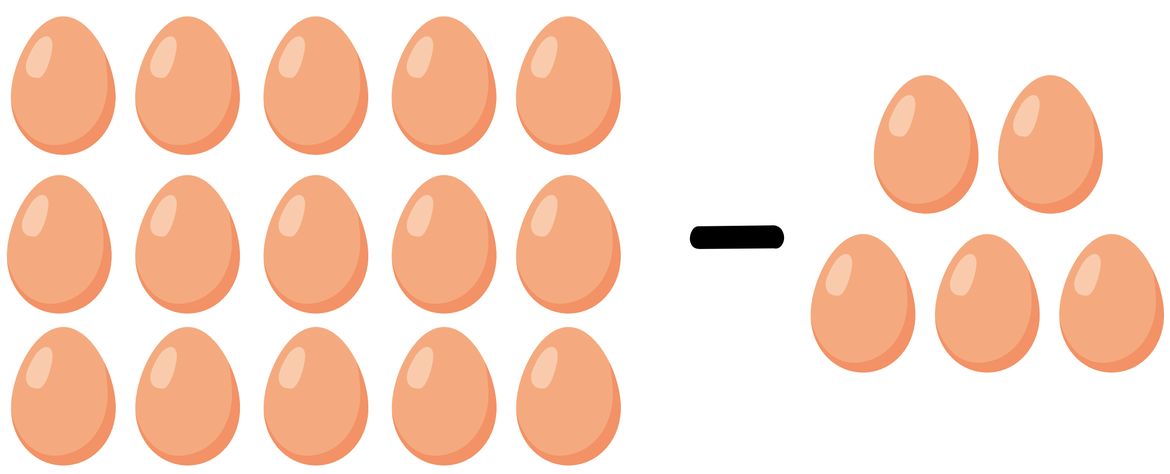

At the farm, Tom collects 15 eggs, but he eats 5 of them. How many eggs does he have left?

____ - ____ = ____

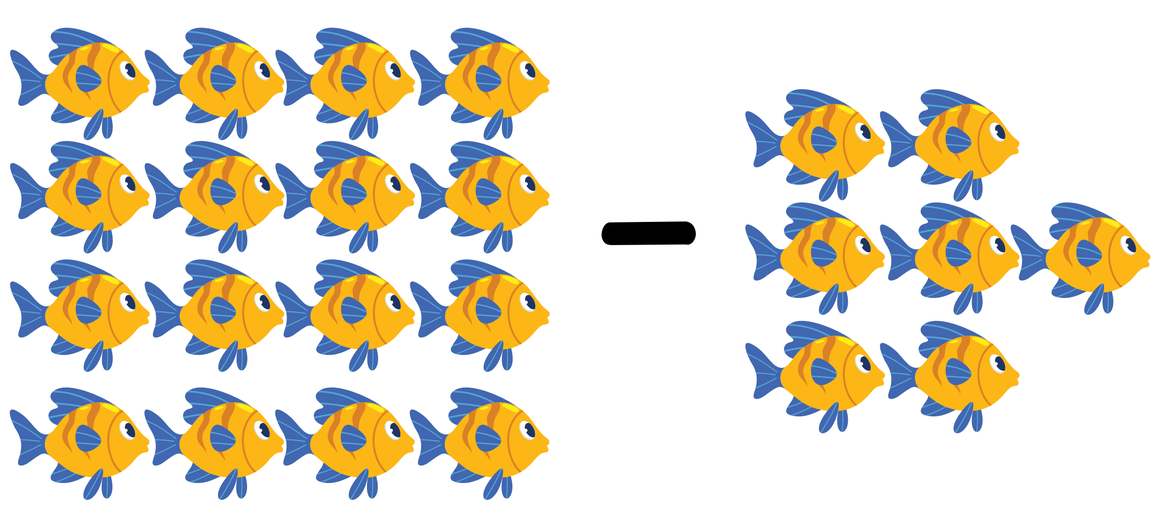

In the ocean, there's a school of 16 fish. A shark eats 7 of them. How many are left?

____ - ____ = ____

©SmartStoatWorksheets.com