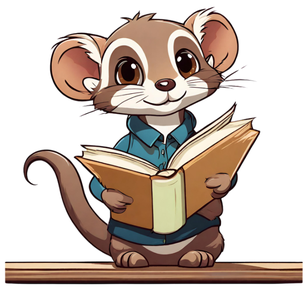

Subtraction Word Problems

Write down the math in the blank fields to show how many objects or animals are left

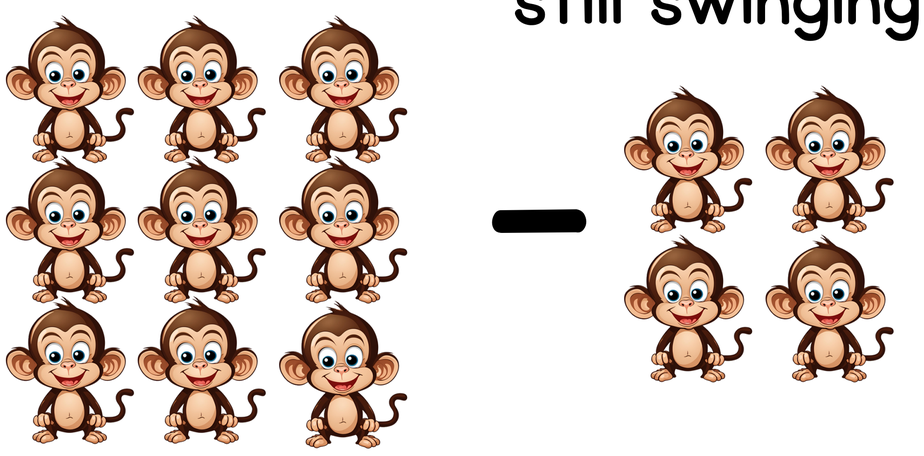

In the jungle, there were 9 apes swinging from tree to tree. 4 apes decided to rest in a shady spot. How many apes are still swinging in the jungle?

____ - ____ = ____

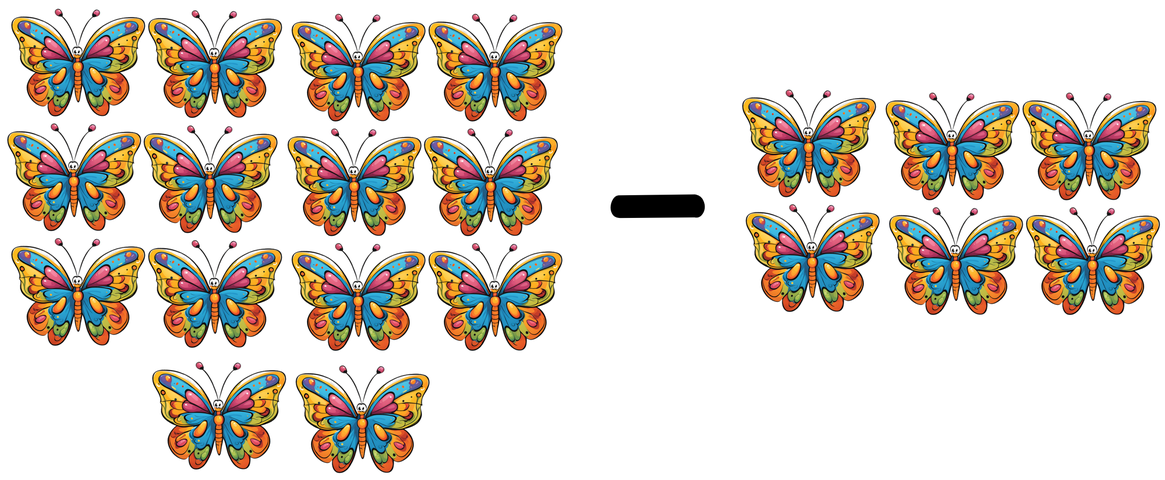

On a flower, there were initially 14 butterflies, but 6 have left. How many butterflies are there in total?

____ - ____ = ____

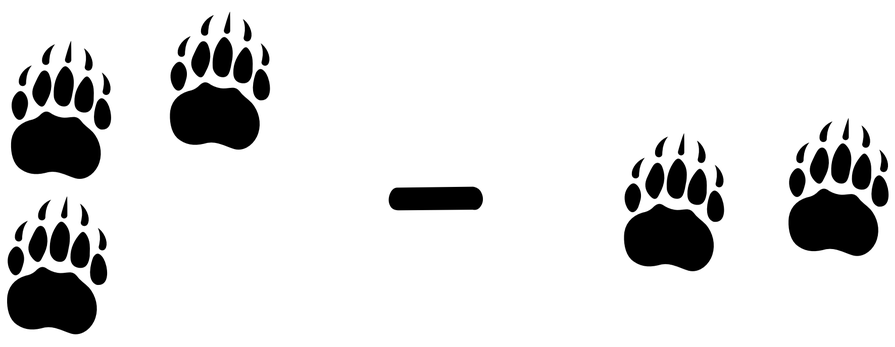

In the woods, Emily found 3 bear footprints. After it rained, 2 of the bear footprints were washed away. How many deer footprints are still visible?

____ - ____ = ____

©SmartStoatWorksheets.com