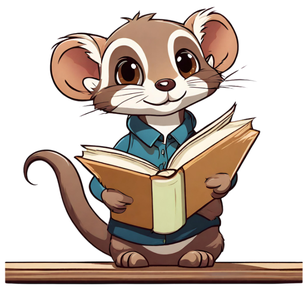

Subtraction Word Problems

Write down the math in the blank fields to show how many objects or animals are left

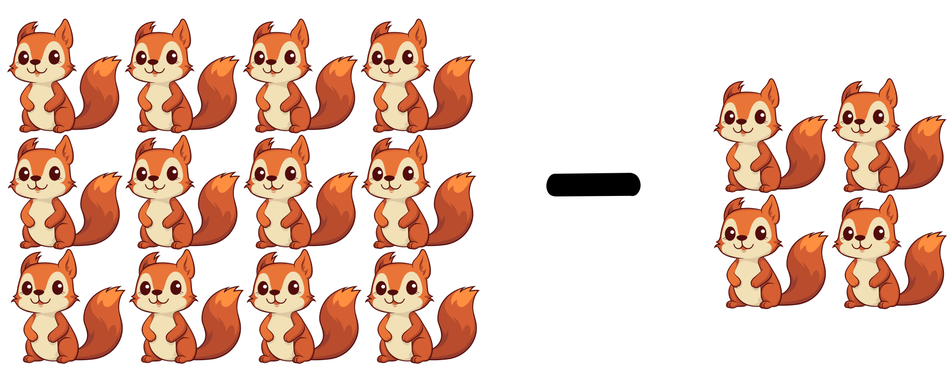

In the forest, there are 12 squirrels playing together. How many animals are still playing if 4 squirrels leave?

____ - ____ = ____

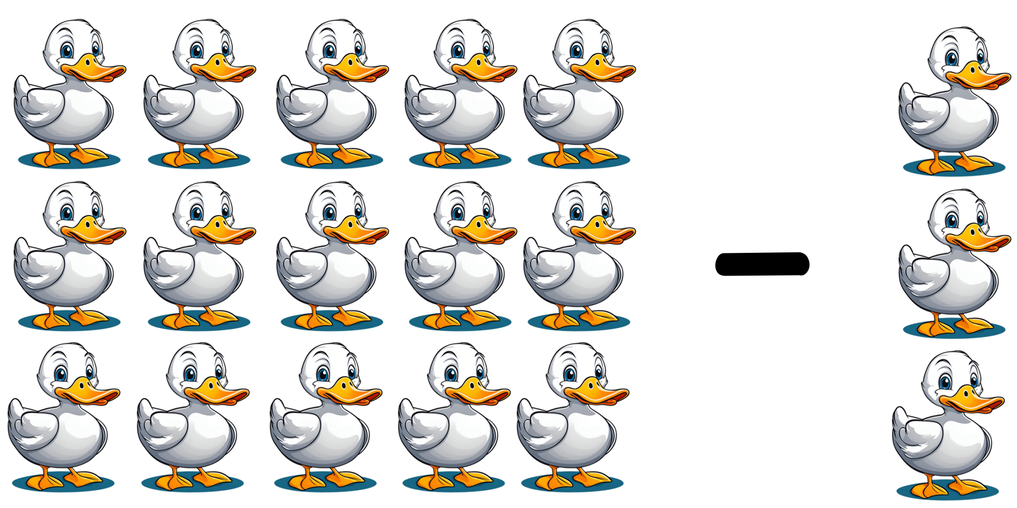

At the pond, there are 15 ducks swimming, but 3 are leaving. How many ducks are there in the pond now?

____ - ____ = ____

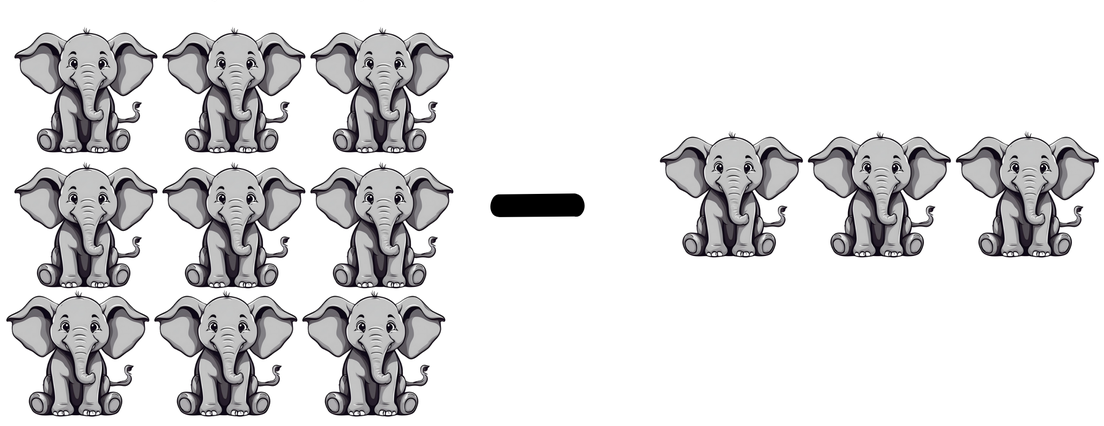

In the savannah, there were 9 elephants drinking water from a pond. 3 elephants walked away to find some food. How many elephants are still drinking water from the pond?

____ - ____ = ____

©SmartStoatWorksheets.com