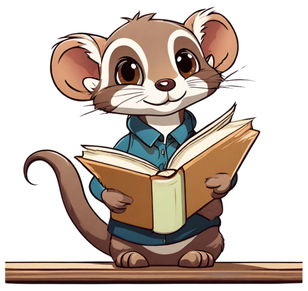

Subtraction Word Problems

Write down the math in the blank fields to show how many objects or animals are left

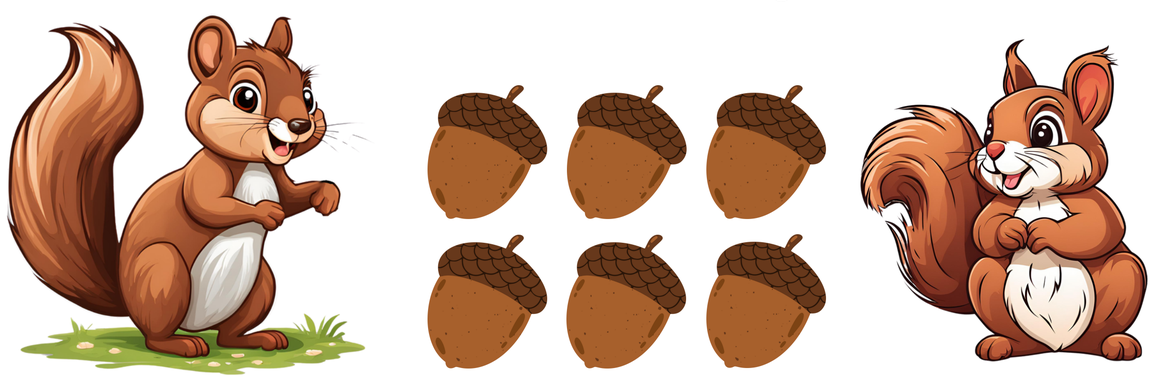

A squirrel collects 6 acorns from one tree and shares 3 with another squirrel. How many acorns does the squirrel have left?

____ - ____ = ____

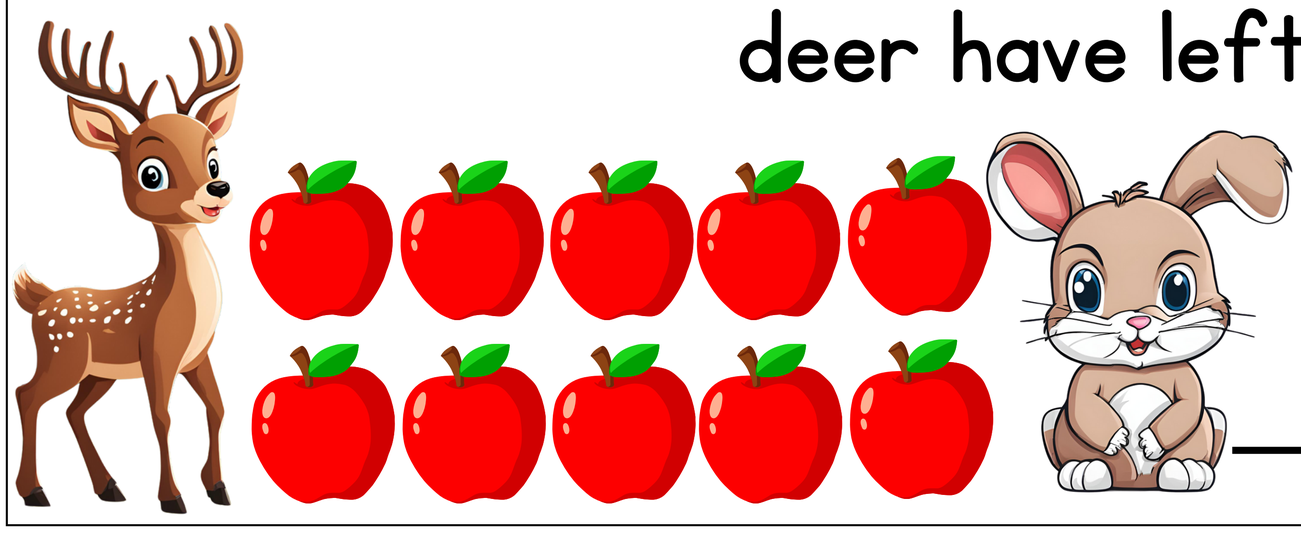

At the picnic, the deer brings 8 apples, but the rabbit steals 1 of them. How many apples does the deer have left?

____ - ____ = ____

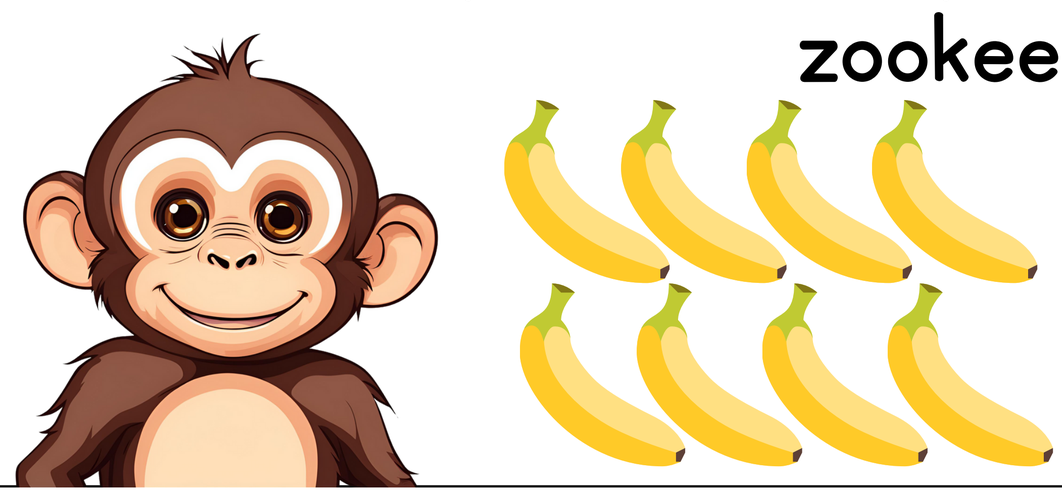

The zookeeper had 8 bananas. He fed 3 bananas to the monkeys. How many bananas are left with the zookeeper?

____ - ____ = ____

©SmartStoatWorksheets.com