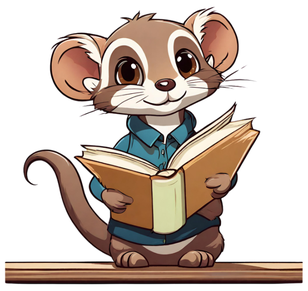

Subtraction Word Problems

Write down the math in the blank fields to show how many objects or animals are left

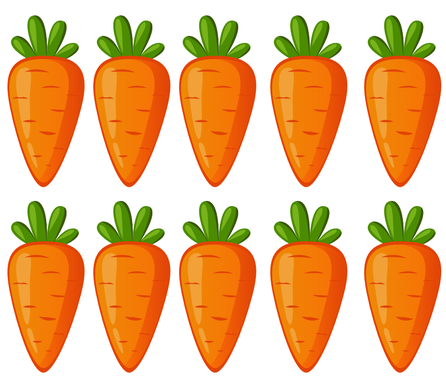

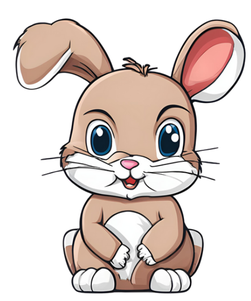

The zookeeper has 10 carrots. After feeding 5 to the rabbits, how many carrots does he have left?

____ - ____ = ____

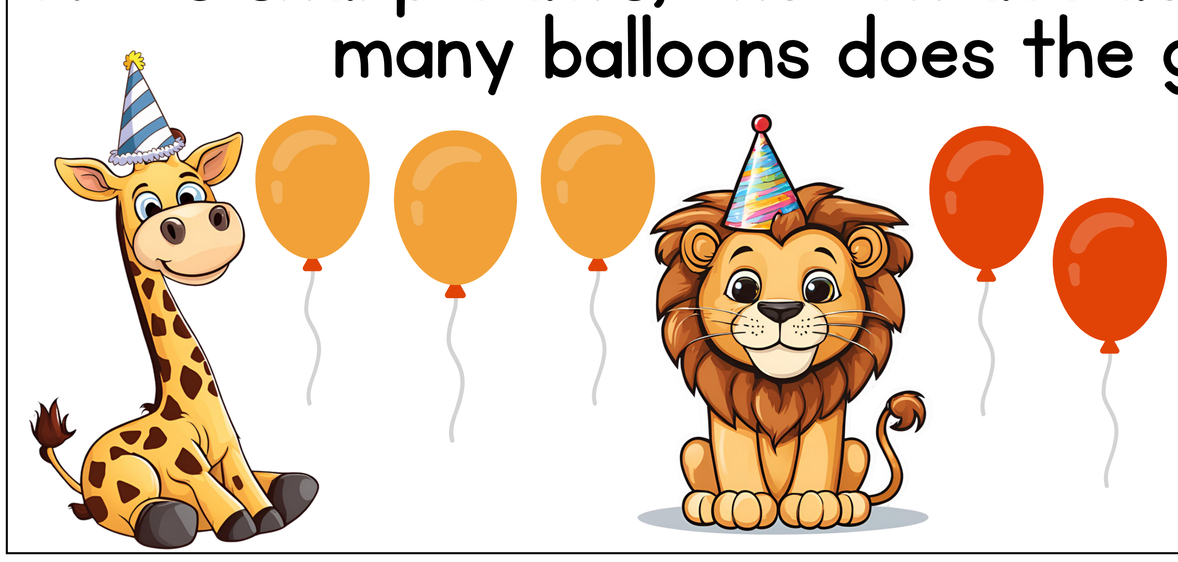

It's the giraffe's birthday! He got 5 balloons, but because of its sharp claws, the lion accidentally pops 3 balloons. How many balloons does the giraffe have left?

____ - ____ = ____

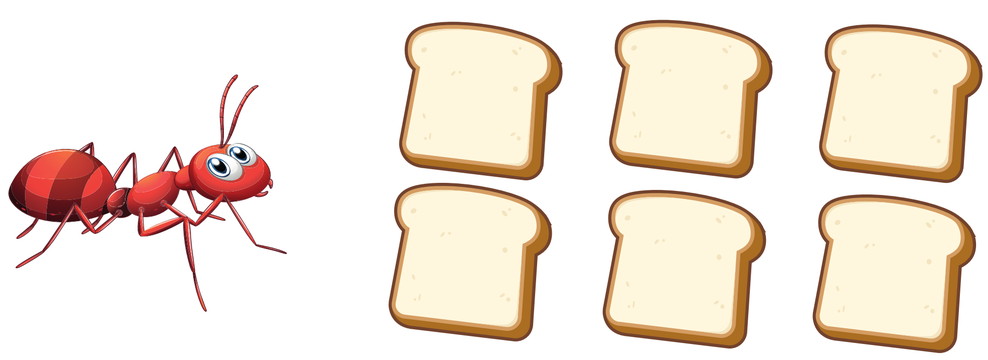

During the picnic, the ants found 6 pieces of bread. How much bread is left if they take 2 pieces with them?"

____ - ____ = ____

©SmartStoatWorksheets.com