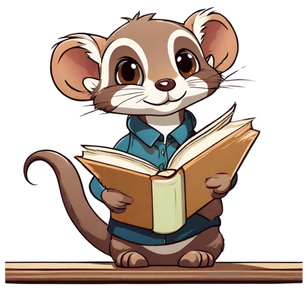

Subtraction Equation

Count the animals and write the subtraction equation in the blank fields.

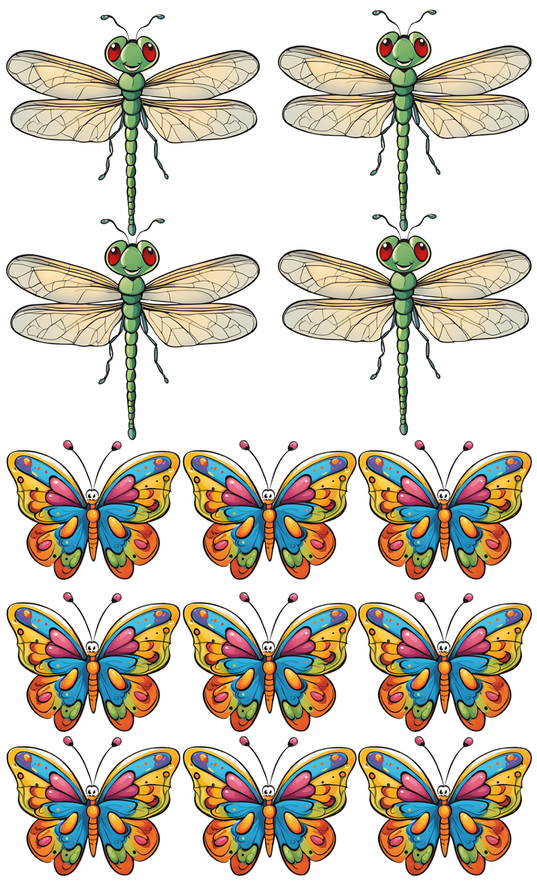

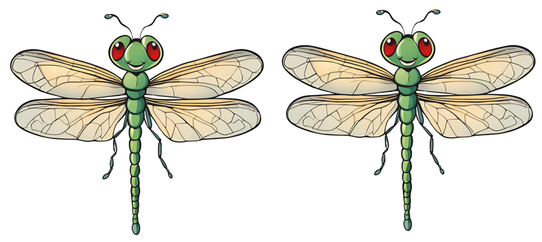

_____ - _____ = _____

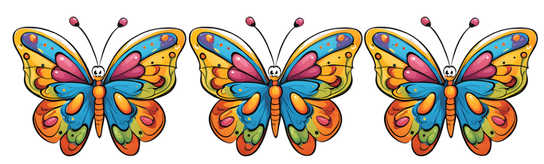

_____ - _____ = _____

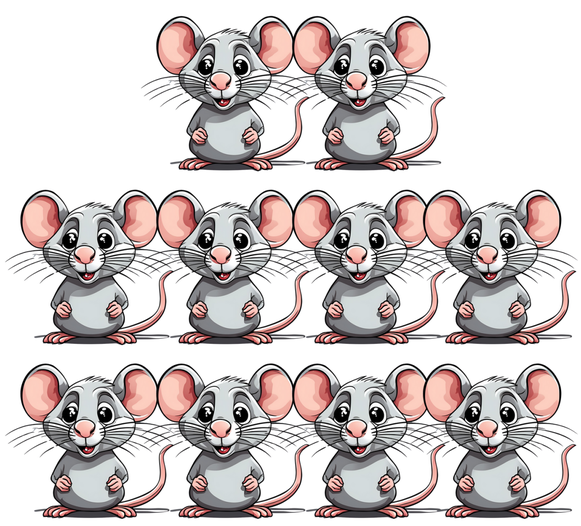

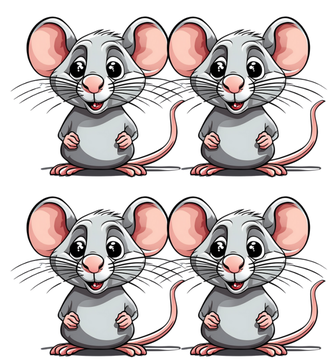

_____ - _____ = _____

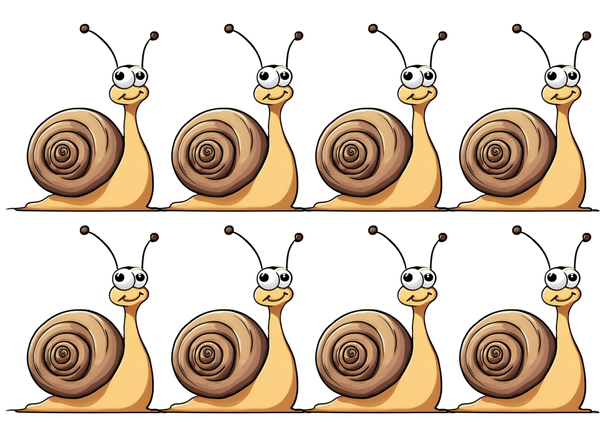

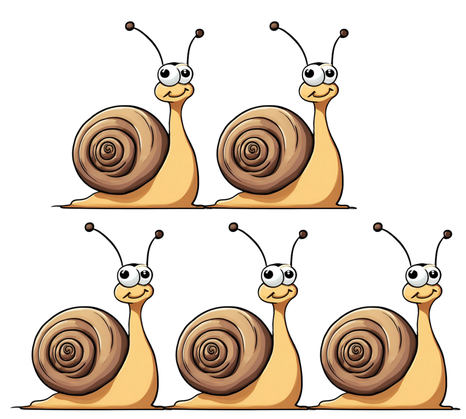

_____ - _____ = _____

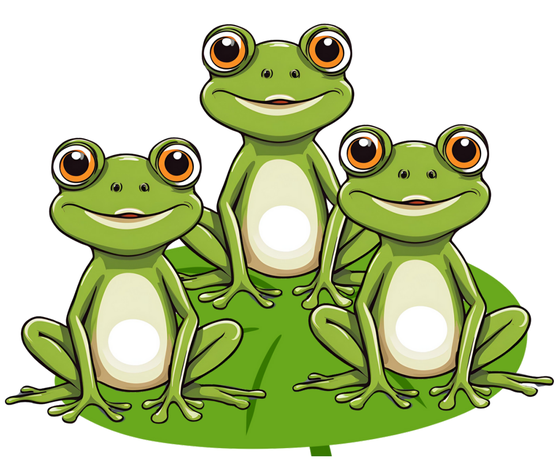

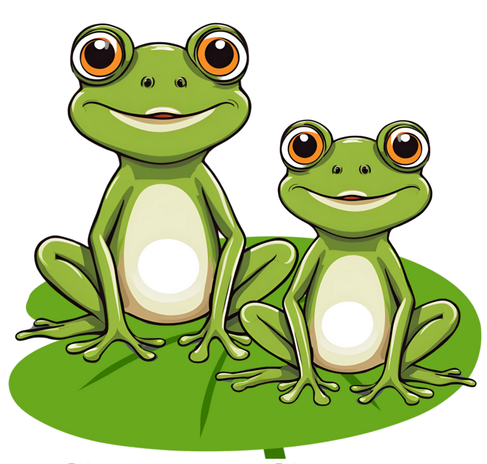

_____ - _____ = _____

©SmartStoatWorksheets.com