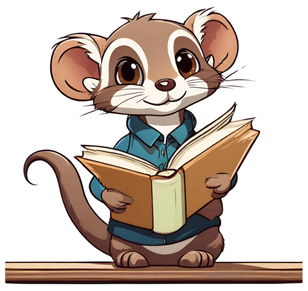

Subtraction Equation

Count the animals and write the subtraction equation in the blank fields.

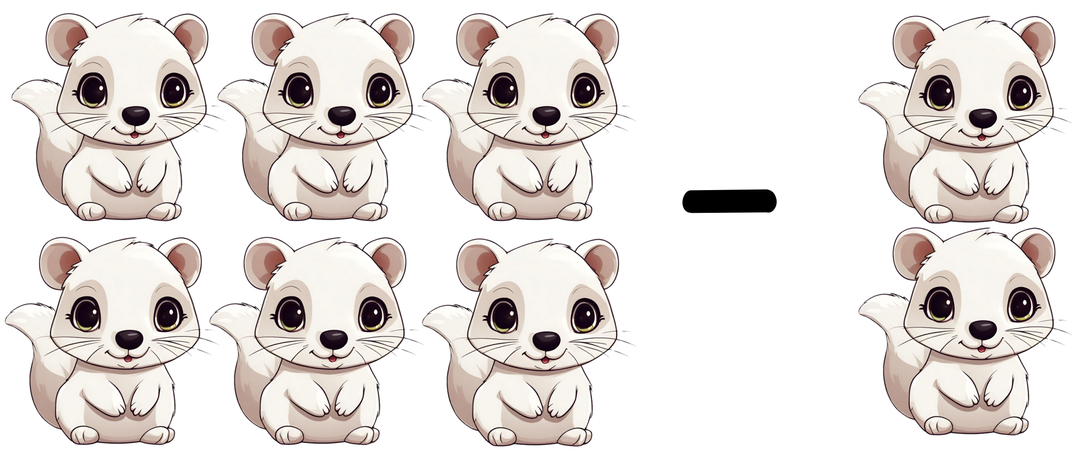

_____ − _____ = _____

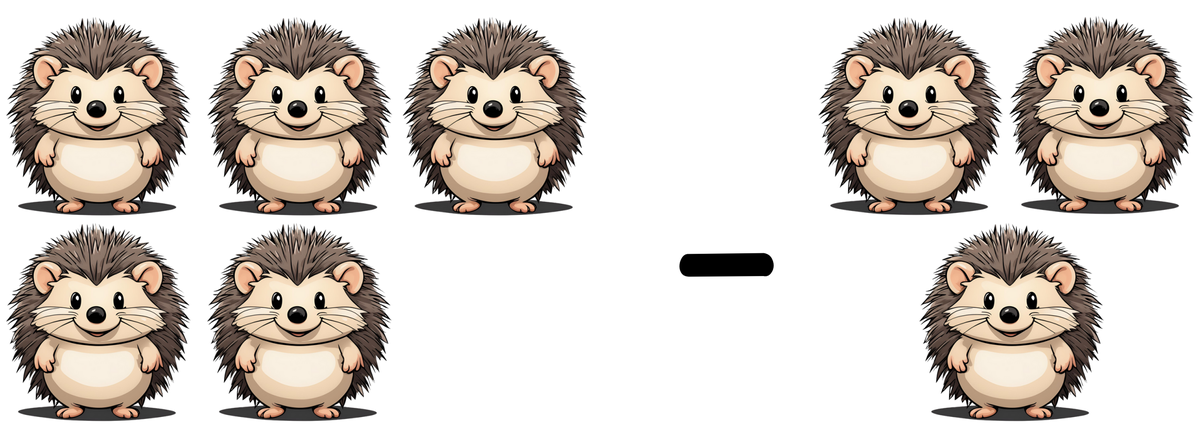

_____ − _____ = _____

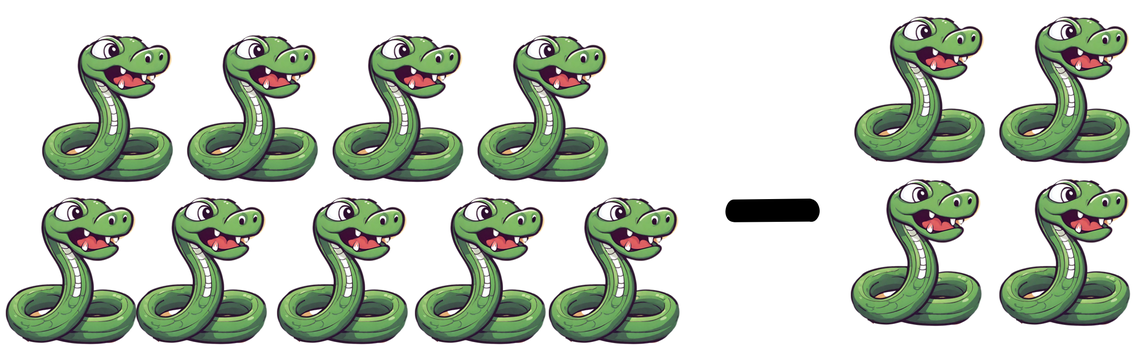

_____ − _____ = _____

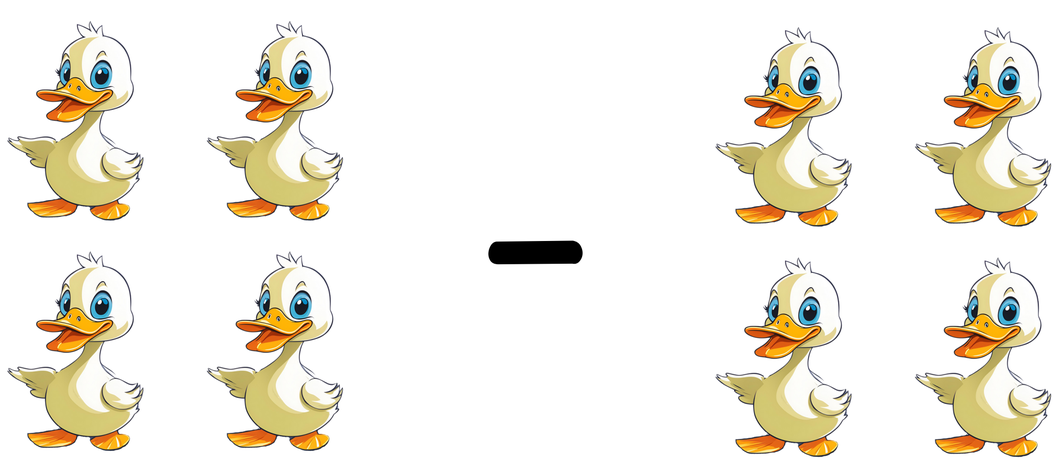

_____ − _____ = _____

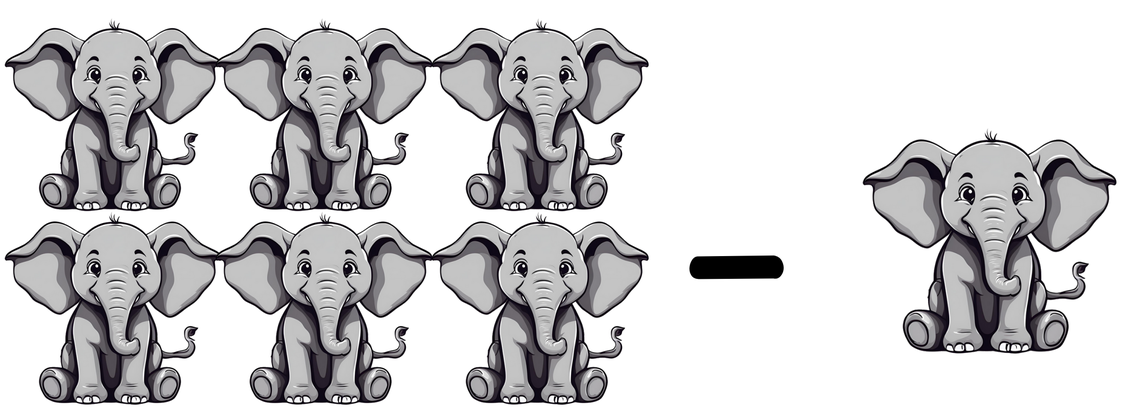

_____ − _____ = _____

©SmartStoatWorksheets.com