





# Subtraction Equation

Count the animals and write the subtraction equation in the blank fields.




$$2 - 1 =$$

\_\_\_\_\_




$$- =$$

\_\_\_\_\_




$$- =$$

\_\_\_\_\_



$$- =$$

\_\_\_\_\_



$$- =$$

\_\_\_\_\_