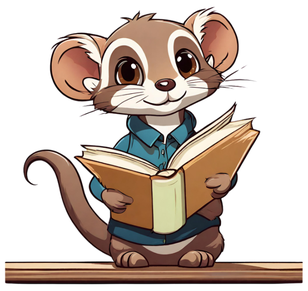

Count And Subtract

Count and subtract the animals. Write the remaining number below the line.

1) 5 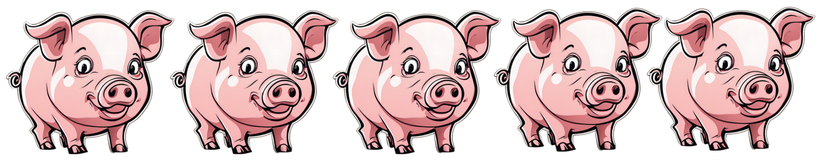

− 1 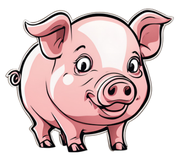

2) 5 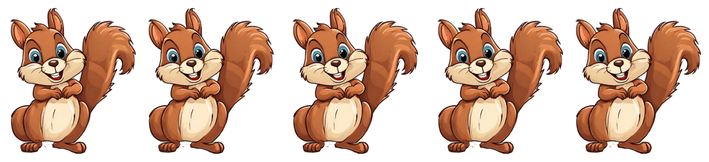

− 5 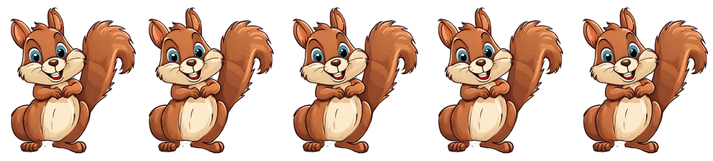

3) 5 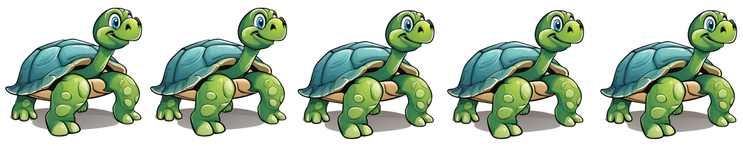

− 3 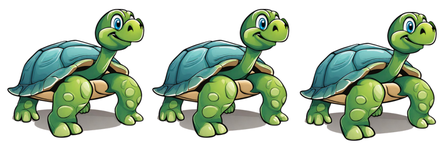

4) 2 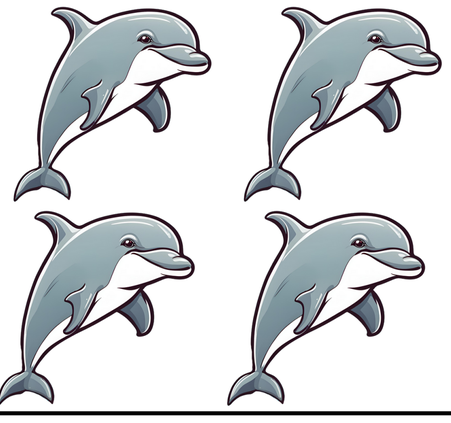

− 2

5) 4 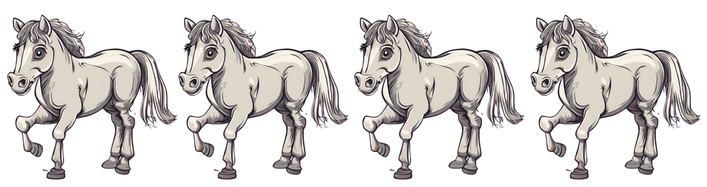

− 3 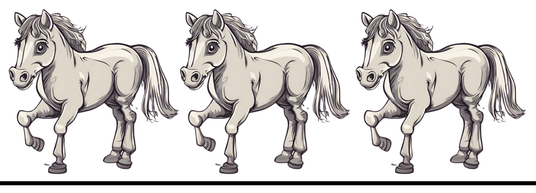

6) 2 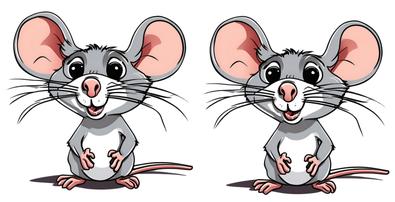

− 1 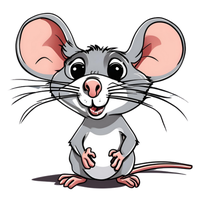

7) 8 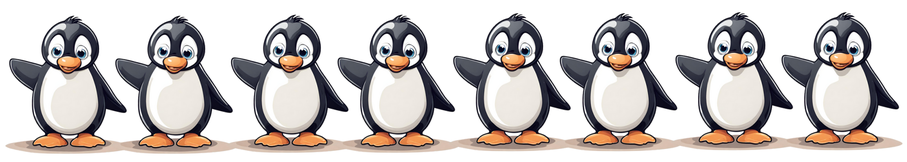

− 1 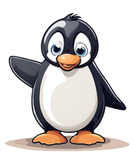

8) 5 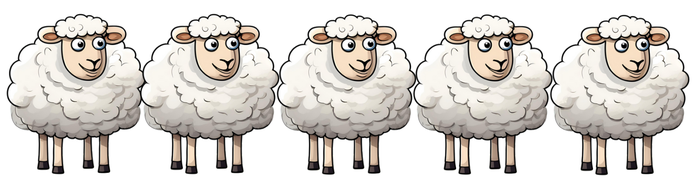

− 4 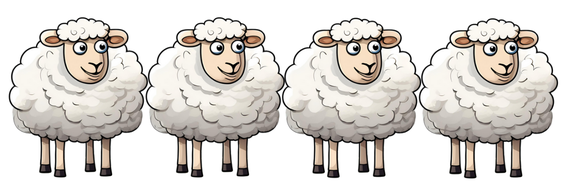

©SmartStoatWorksheets.com