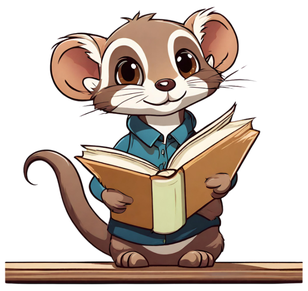

Count And Subtract

Count and subtract the animals. Write the remaining number below the line.

1) 4 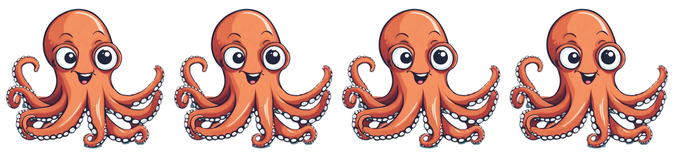

− 3 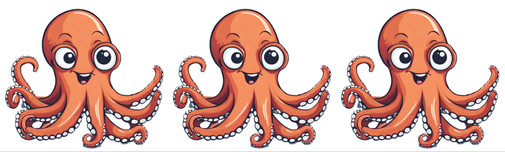

2) 7 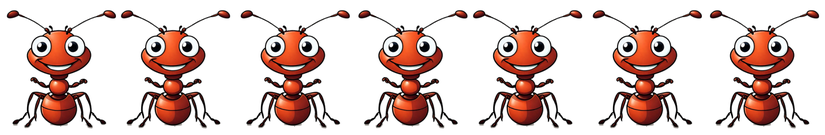

− 2 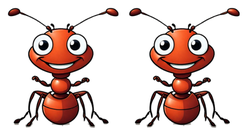

3) 3 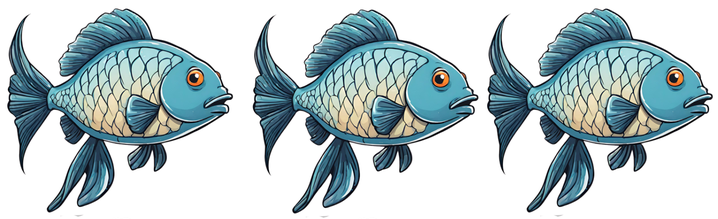

− 2 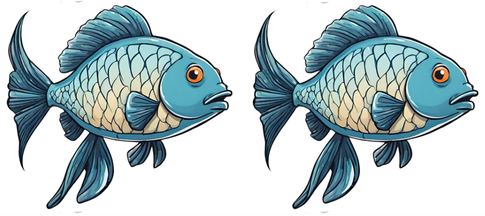

4) 6 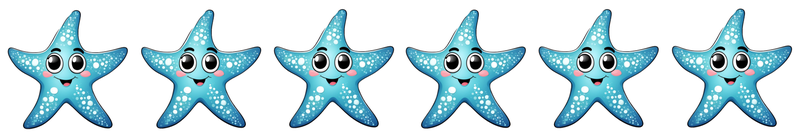

− 3 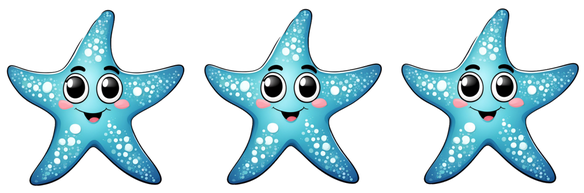

5) 4 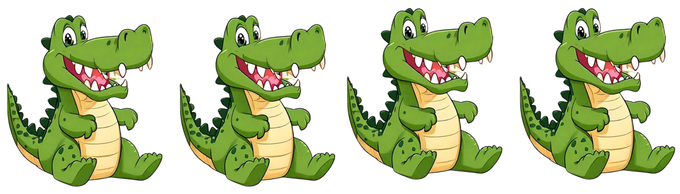

− 3 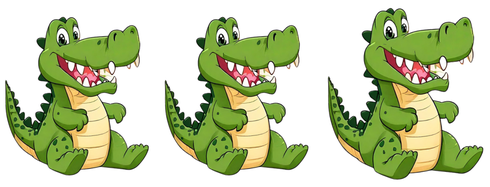

6) 4 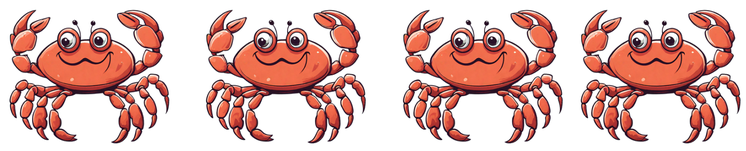

− 2 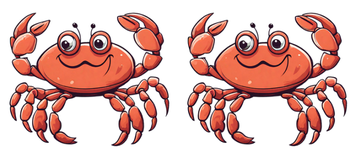

7) 10 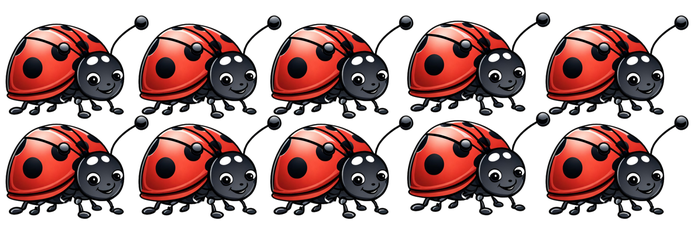

− 3 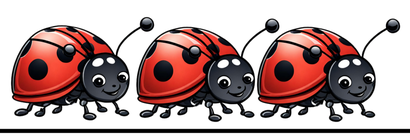

8) 3 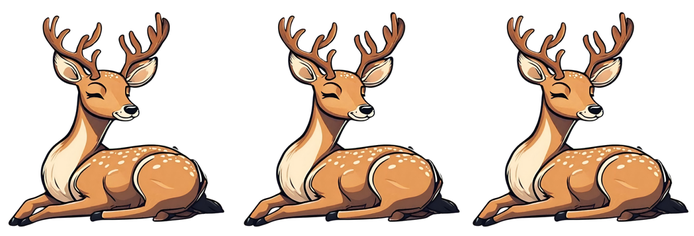

− 3 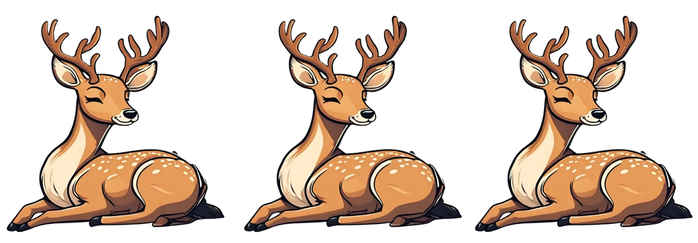

©SmartStoatWorksheets.com