©SmartStoatWorksheets.com

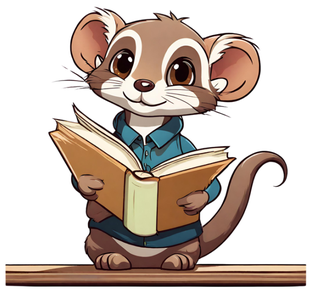

MEASUREMENT

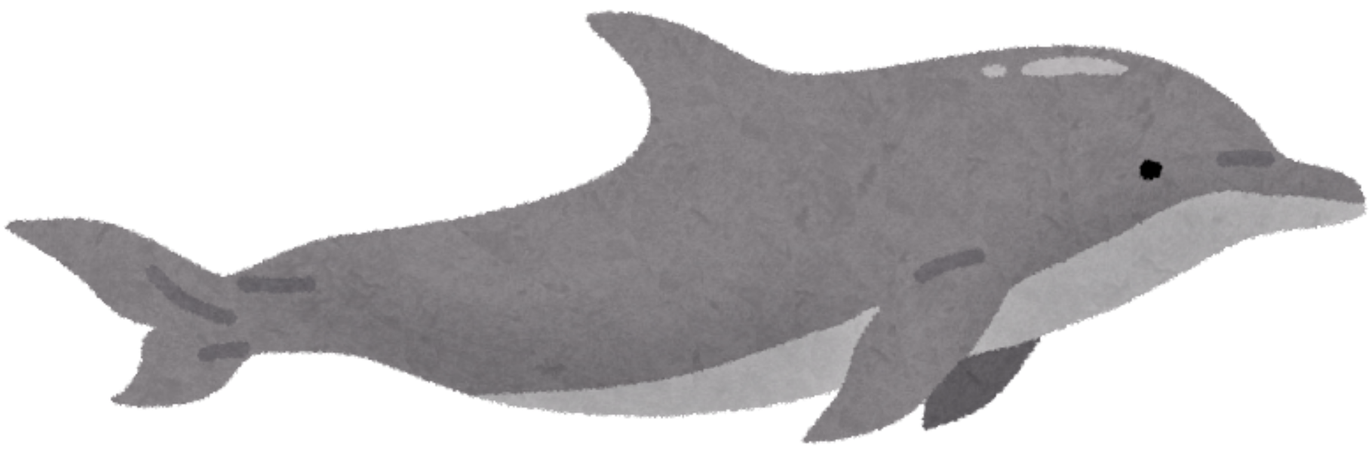

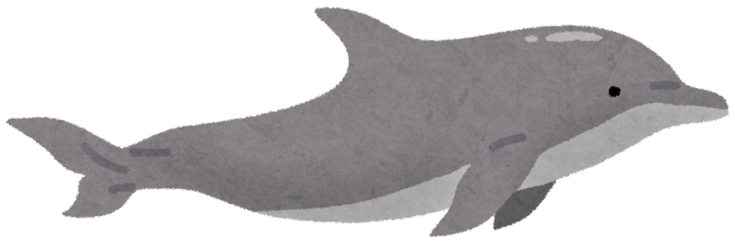

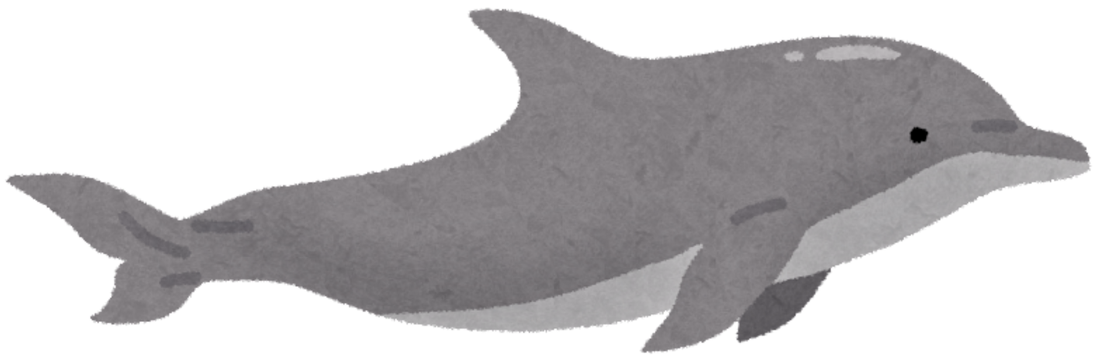

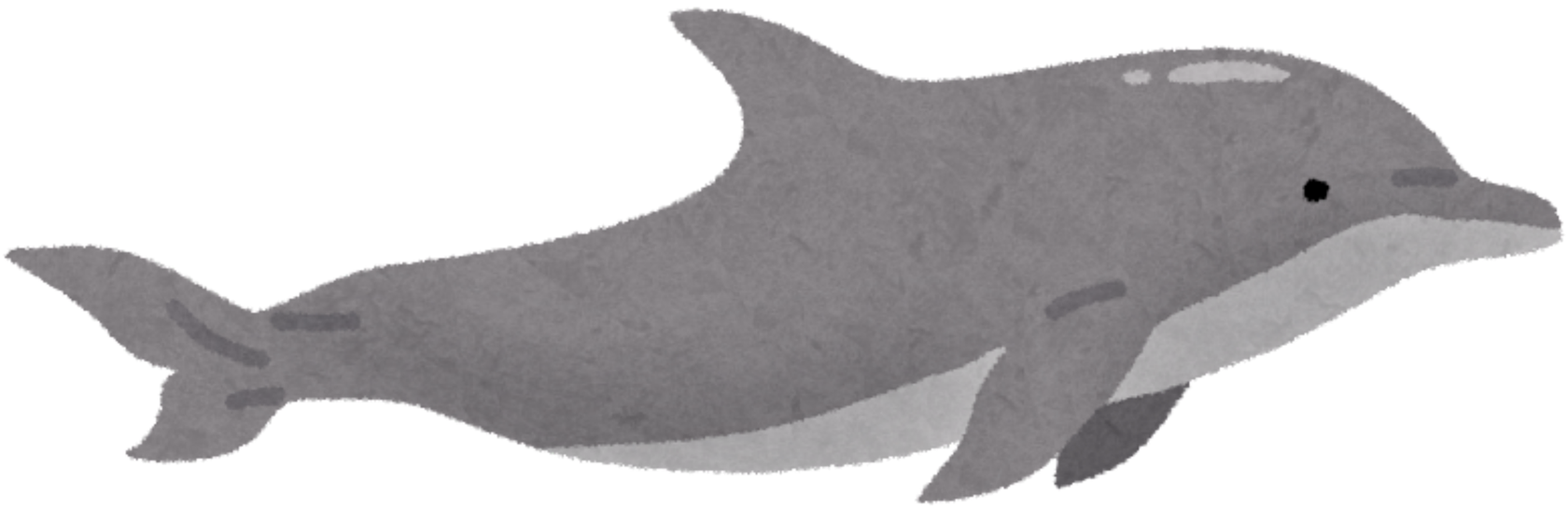

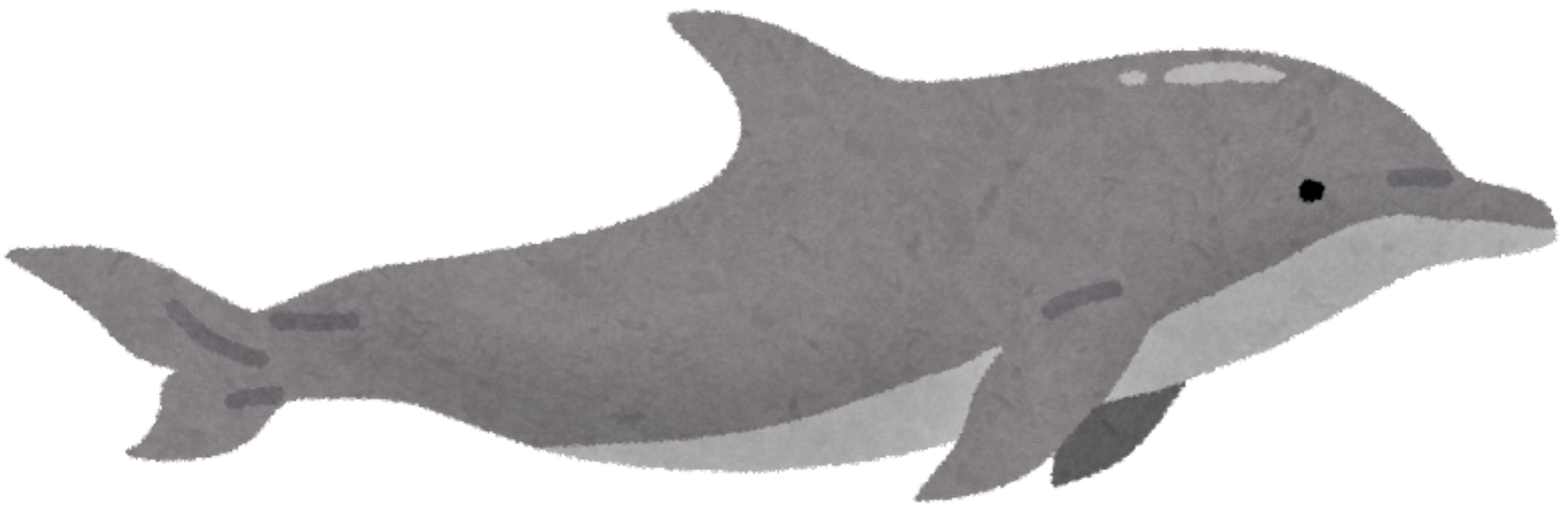

Cut out the cubes below. Use them to count how many cubes long each dolphin is. Write the number into the box.

1	2	3	4	5	6	7	8	9	10