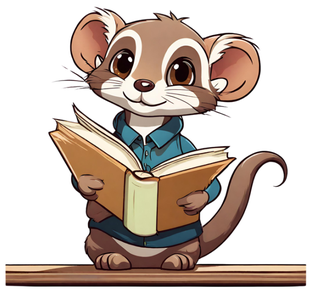

MEASUREMENT

Measure the length of each animal and write the number in the box.

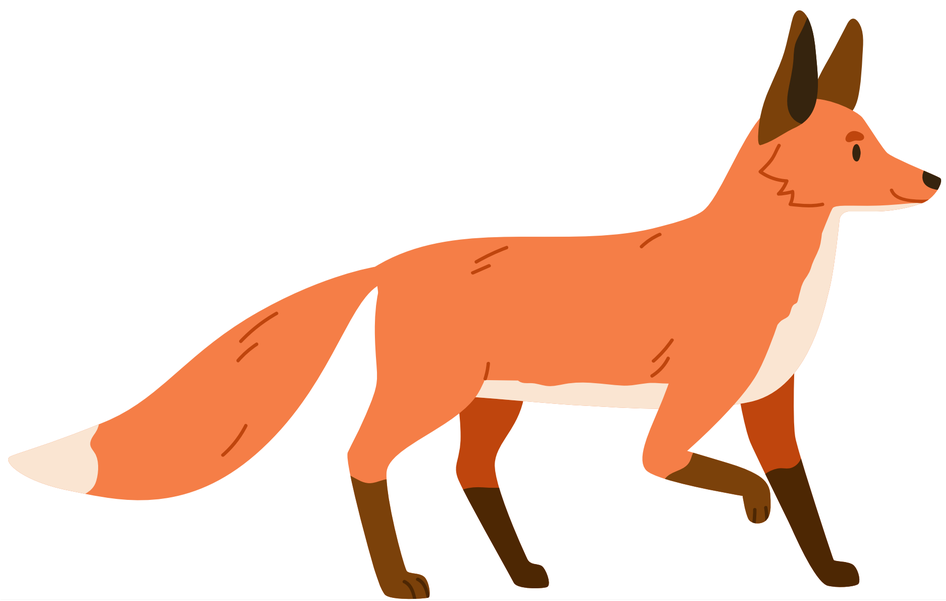

1	2	3	4	5	6	7	8	9	10

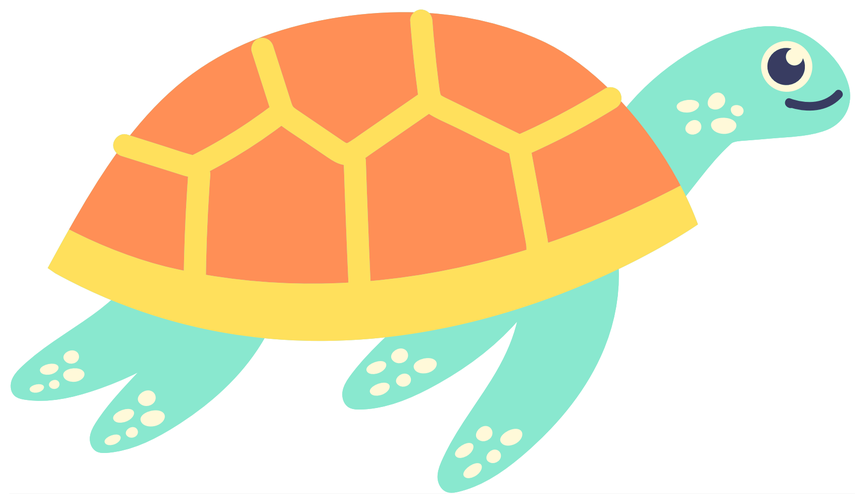

1	2	3	4	5	6	7	8	9	10

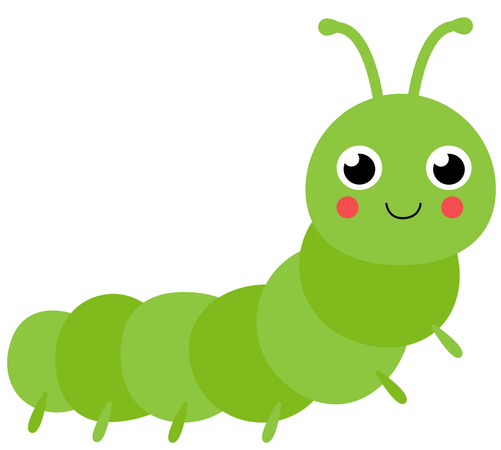

1	2	3	4	5	6	7	8	9	10

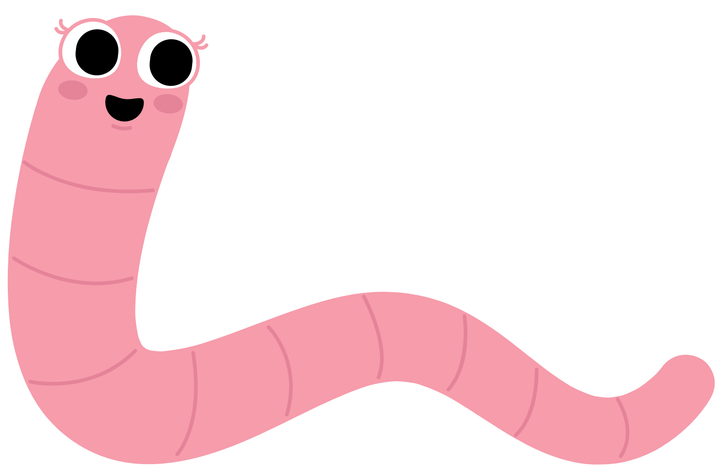

1	2	3	4	5	6	7	8	9	10

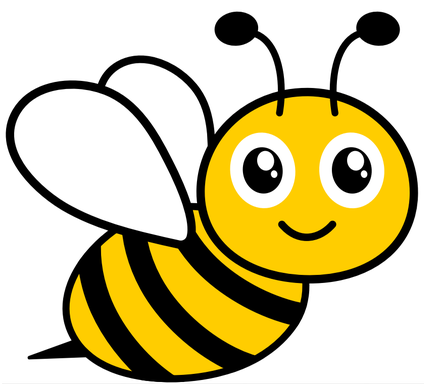

1	2	3	4	5	6	7	8	9	10

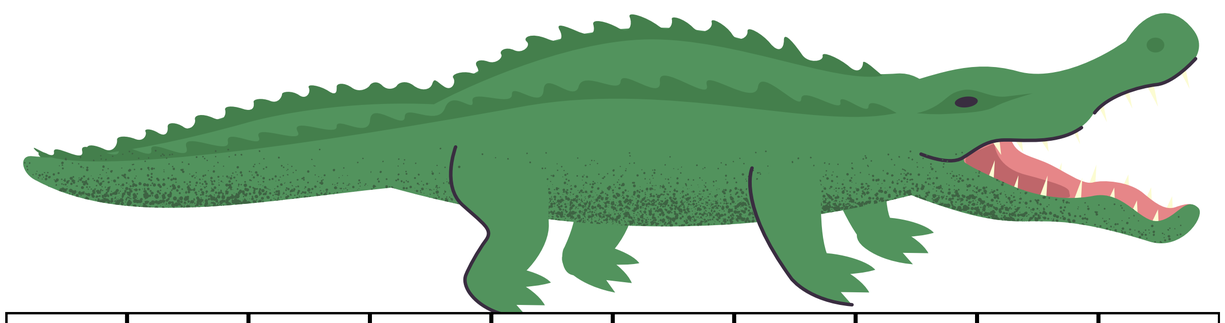

1	2	3	4	5	6	7	8	9	10

©SmartStoatWorksheets.com