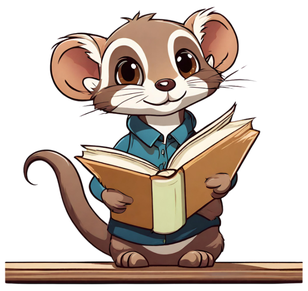

# Addition Problems

## Read each word problem. Count the pictures to find the sum.

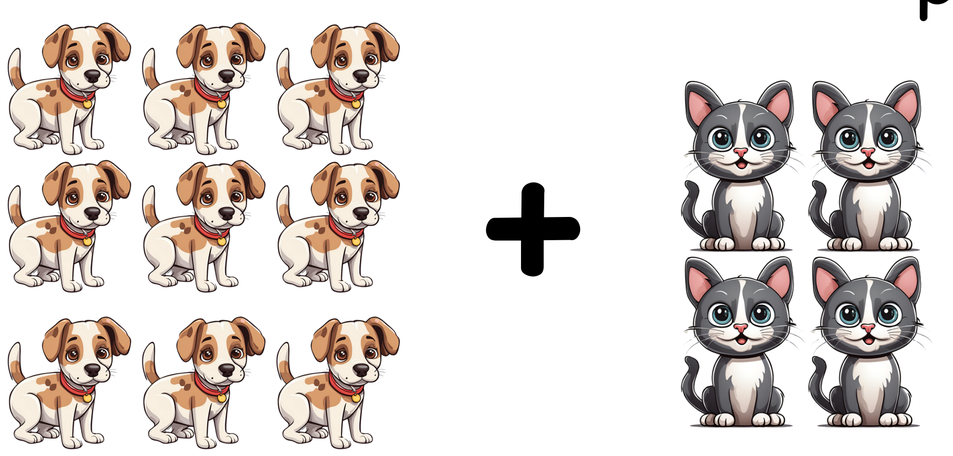

In the park, there are 9 dogs playing fetch and 4 cats chasing butterflies. How many animals are playing in the park?

____ + ____ = ____

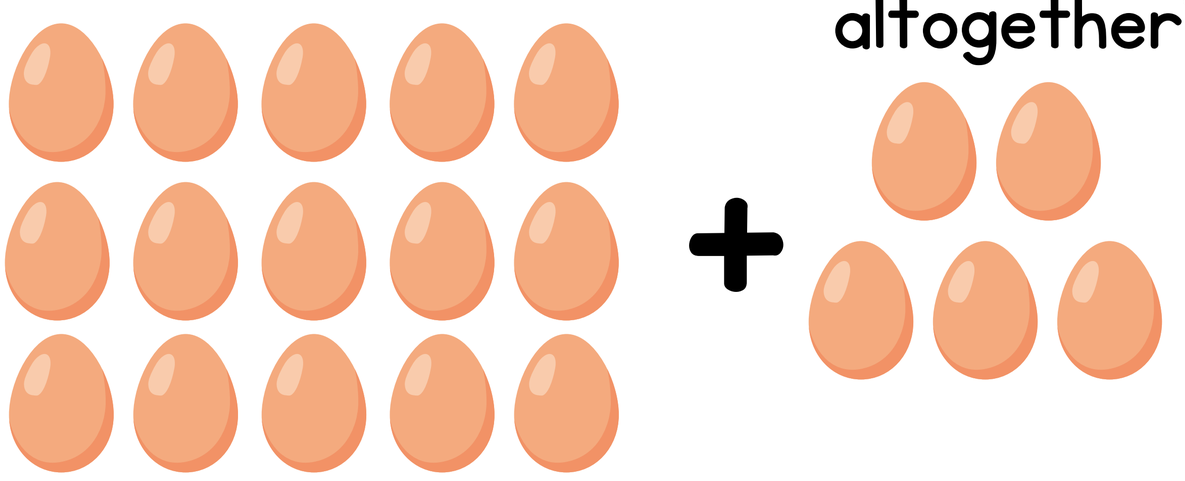

At the farm, Tom collects 15 eggs in the morning and finds 5 more eggs in the afternoon. How many eggs did Tom collect altogether?

____ + ____ = ____

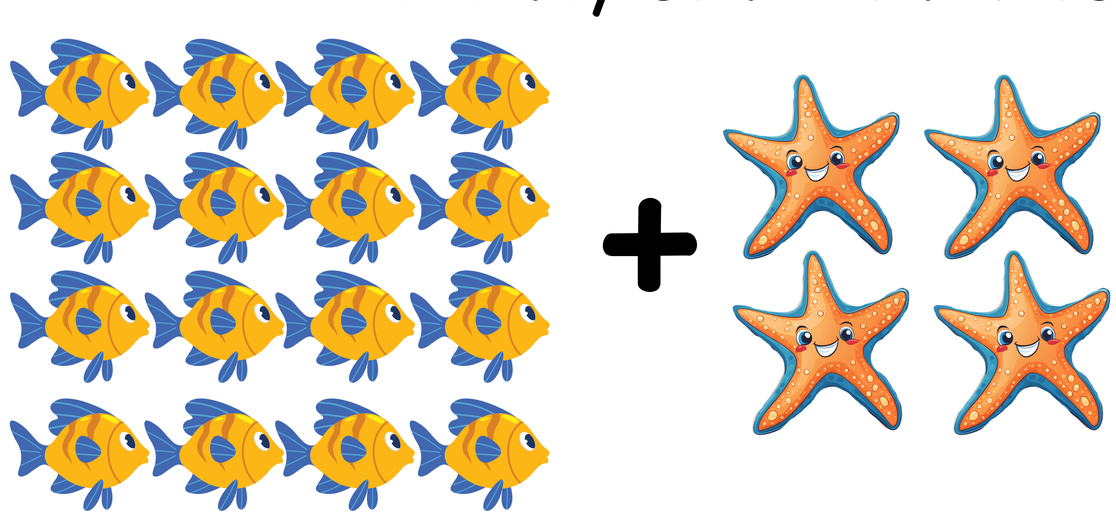

Exploring the ocean, there are 16 fish and 4 starfish. How many sea creatures are there in total?

____ + ____ = ____

©SmartStoatWorksheets.com