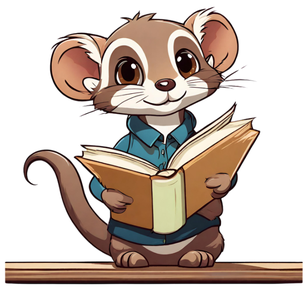

Addition Problems

Read each word problem. Count the pictures to find the sum.

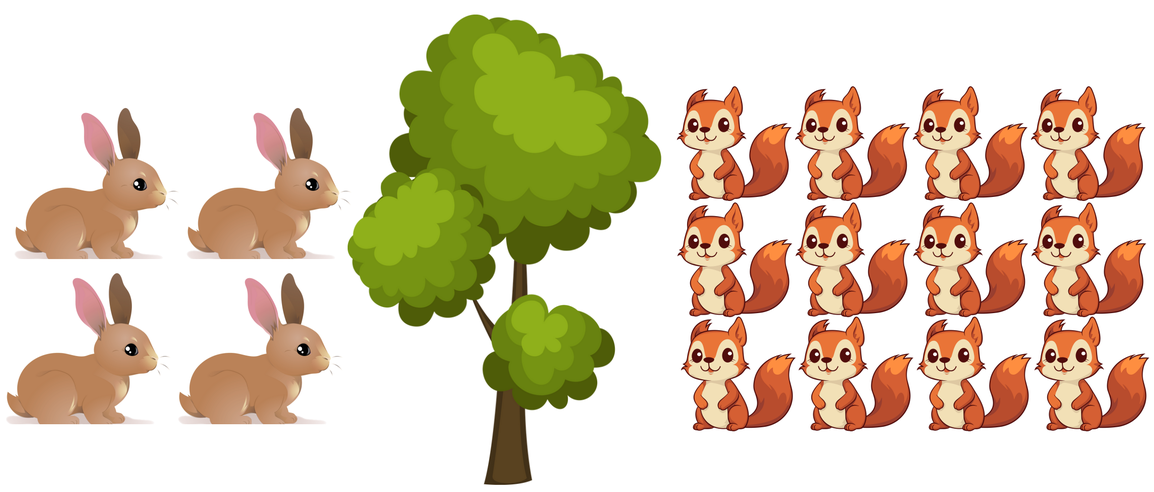

In the forest, there are 12 squirrels and 8 rabbits playing together. How many animals are there in the forest?

____ + ____ = ____

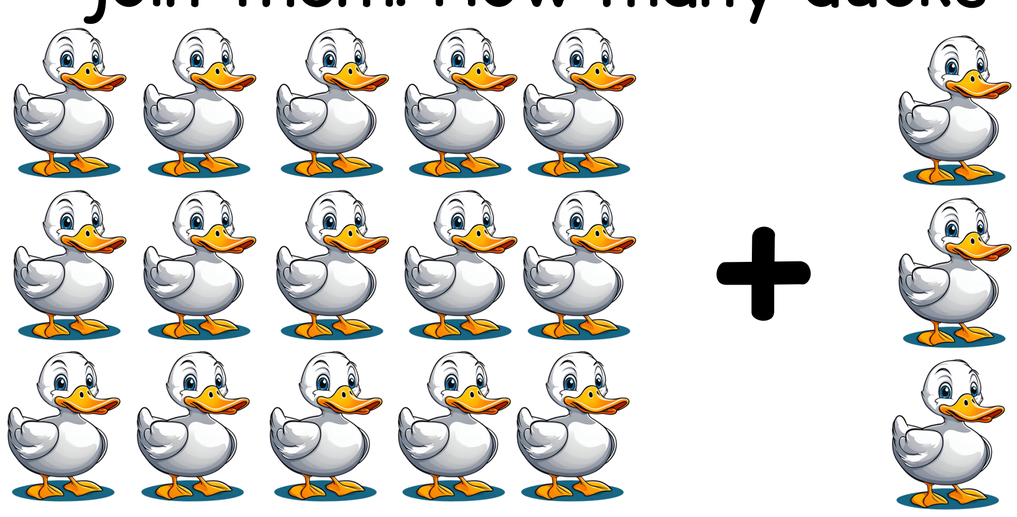

At the pond, there are 15 ducks swimming and 3 more ducks join them. How many ducks are there in the pond now?

____ + ____ = ____

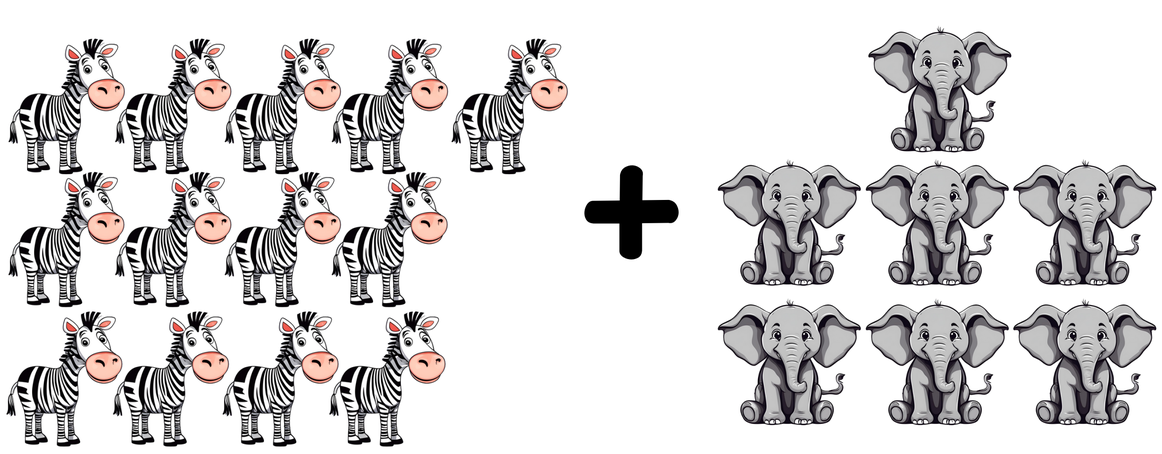

At the zoo, there are 13 zebras and 7 elephants. How many animals are there in total at the zoo?

____ + ____ = ____

©SmartStoatWorksheets.com