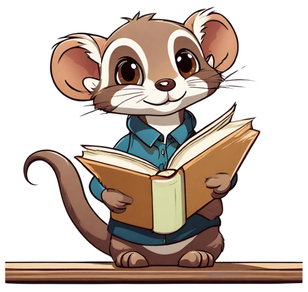

# Addition Problems

Read each word problem. Count the pictures to find the sum.

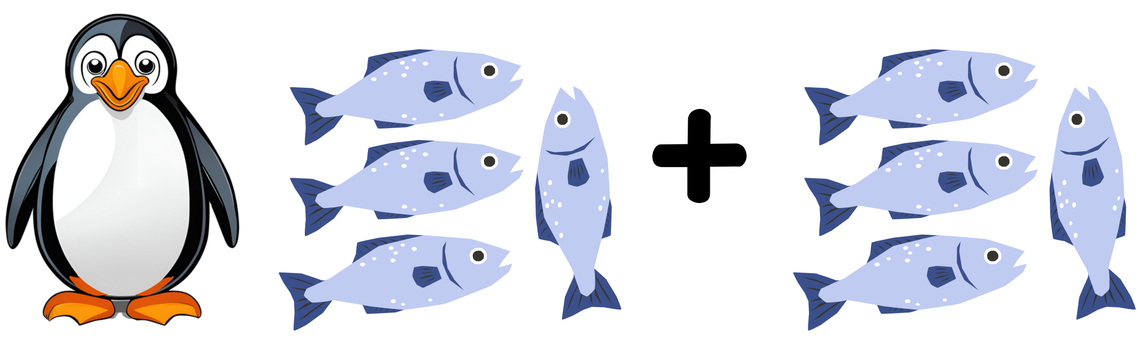

A penguin catches 4 fish in the morning and 4 fish in the afternoon. How many fish does the penguin catch in total?

____ + ____ = ____

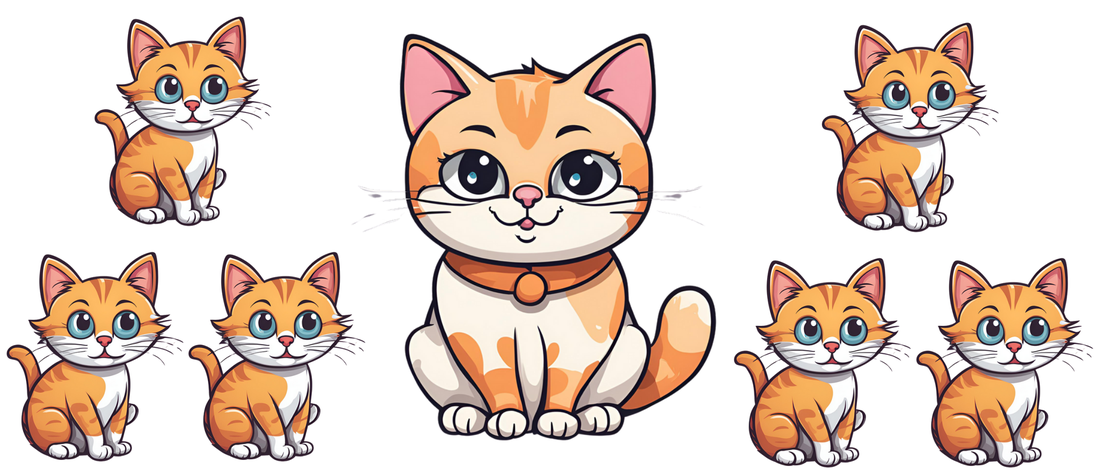

A cat has 3 kittens in one box and 3 kittens in another box. How many kittens does the cat have in total?

____ + ____ = ____

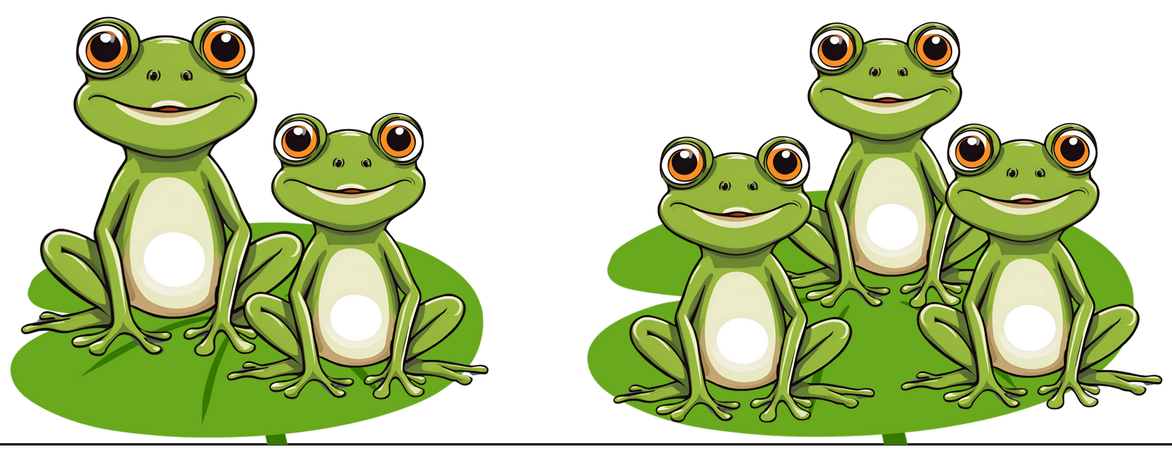

In a pond, there are 2 frogs on one lily pad and 3 frogs on another lily pad. How many frogs are there in the pond in total?

____ + ____ = ____

©SmartStoatWorksheets.com