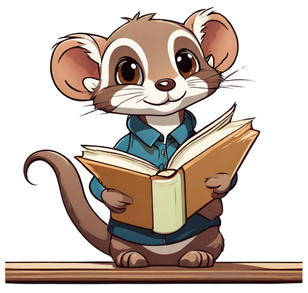

Count and add

Count and add the animals.

1) 4 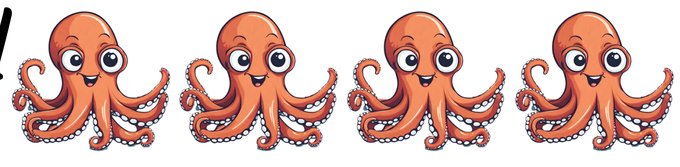

\+ 3 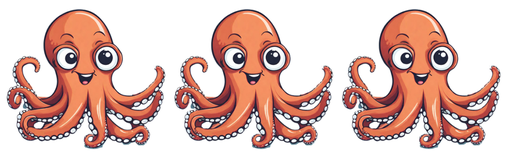

_____

2) 2 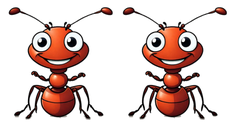

\+ 7 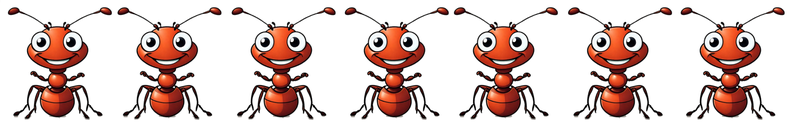

_____

3) 2 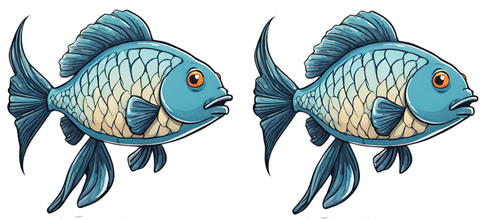

\+ 3 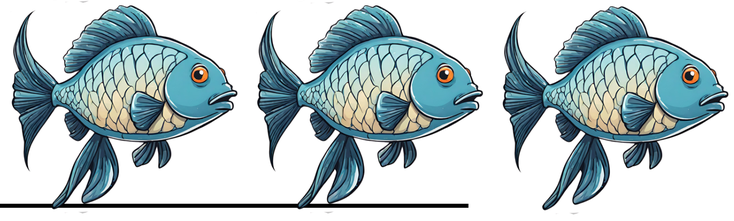

_____

4) 3 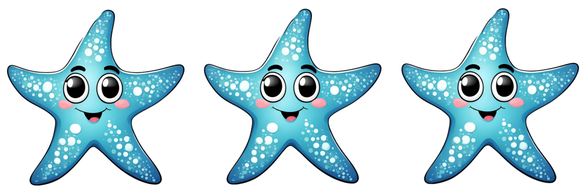

\+ 6 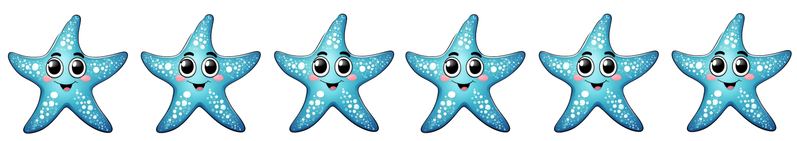

_____

5) 4 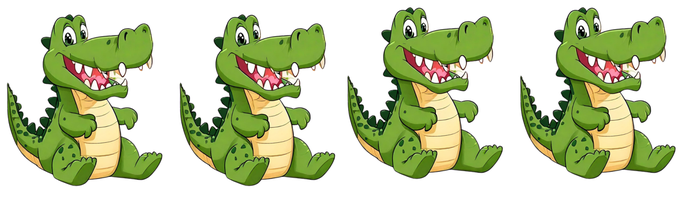

\+ 2 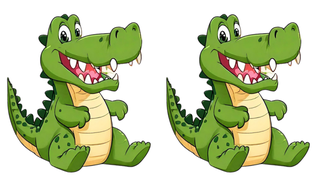

_____

6) 2 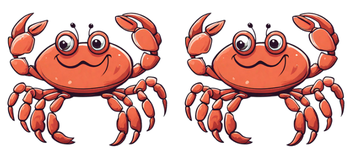

\+ 4 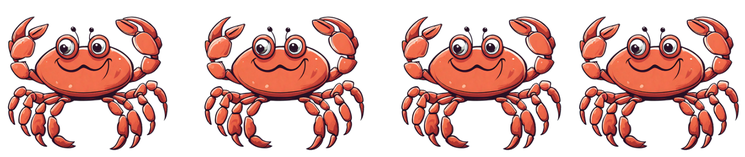

_____

7) 6 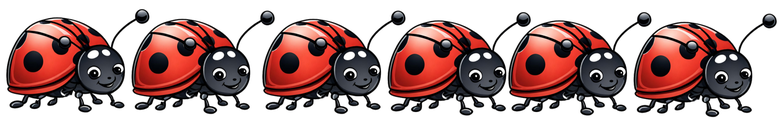

\+ 3 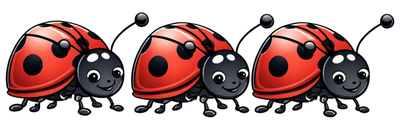

_____

8) 3 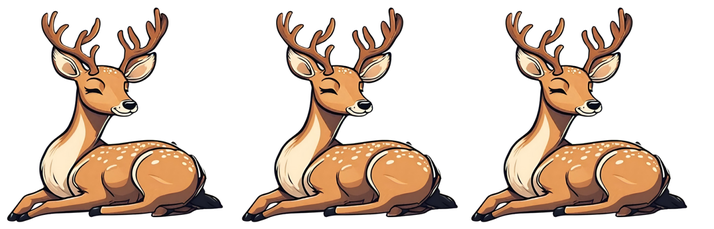

\+ 3 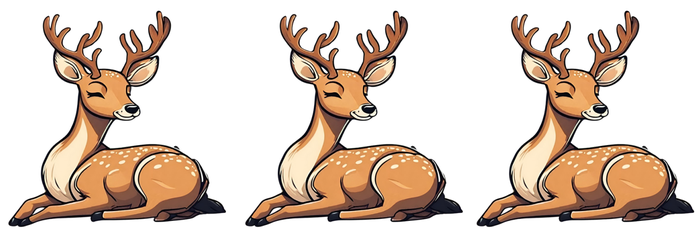

_____

©SmartStoatWorksheets.com