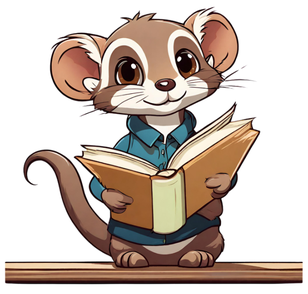

Count and add

Count and add the animals.

1)

5 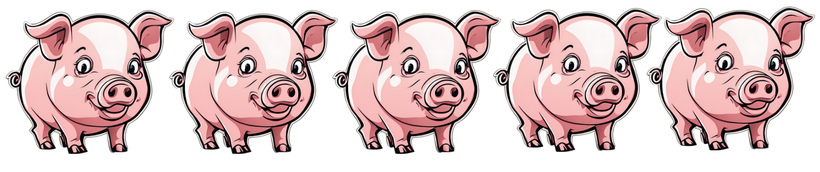

+ 1 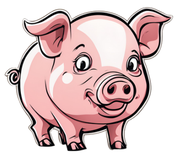

_____

2)

5 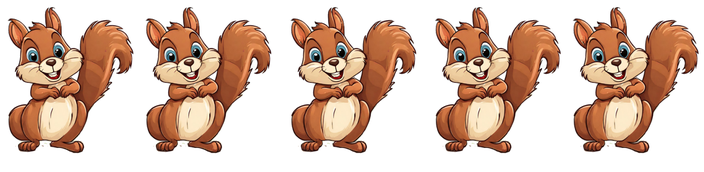

+ 5 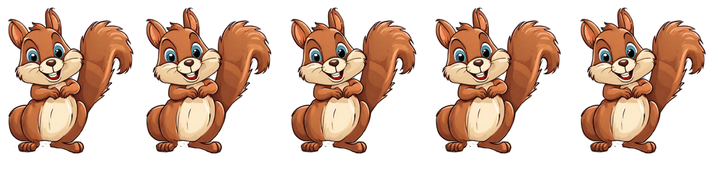

_____

3)

5 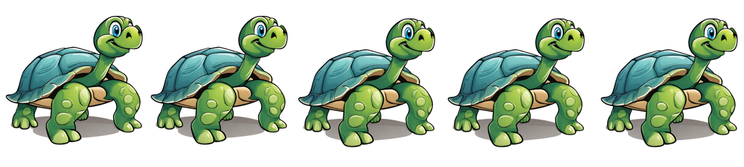

+ 3 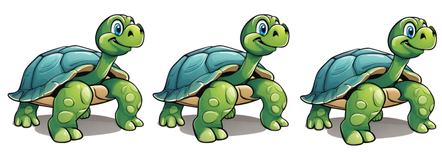

_____

4)

2 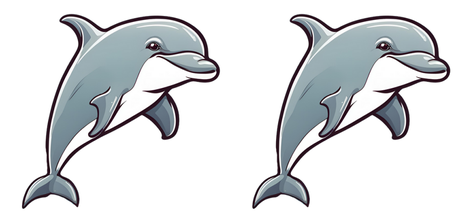

+ 2 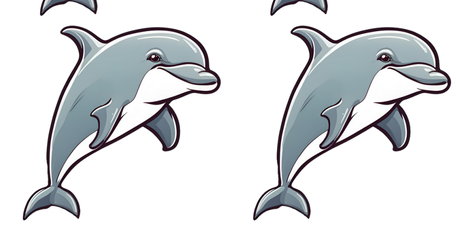

_____

5)

3 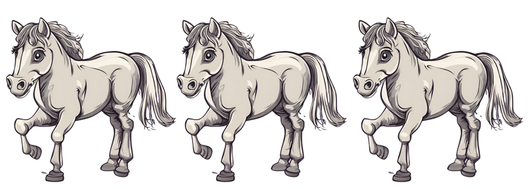

+ 4 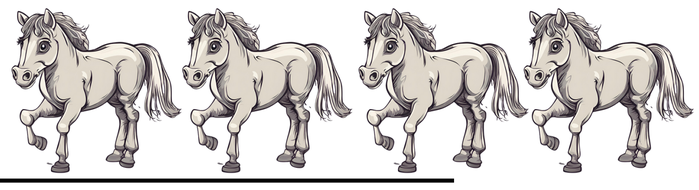

_____

6)

1 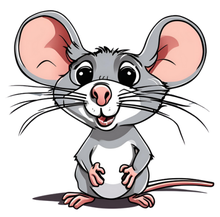

+ 2 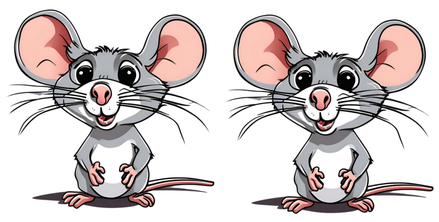

_____

7)

1 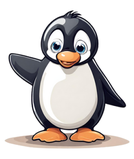

+ 8 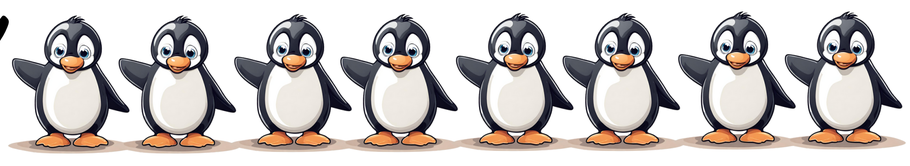

_____

8)

4 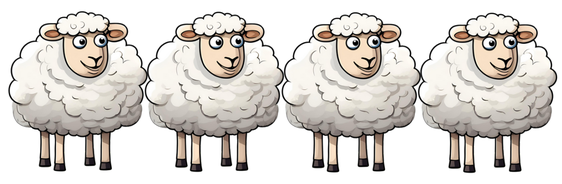

+ 5 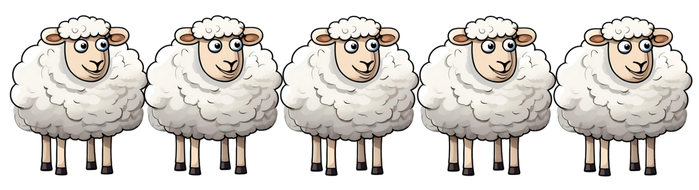

_____

©SmartStoatWorksheets.com