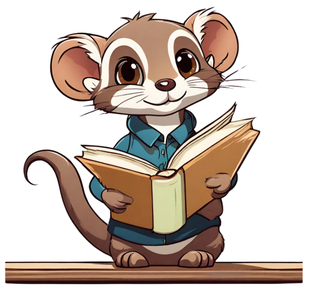

Addition

Count the animals in each group and add the numbers together. Write the total number of animals in the box.

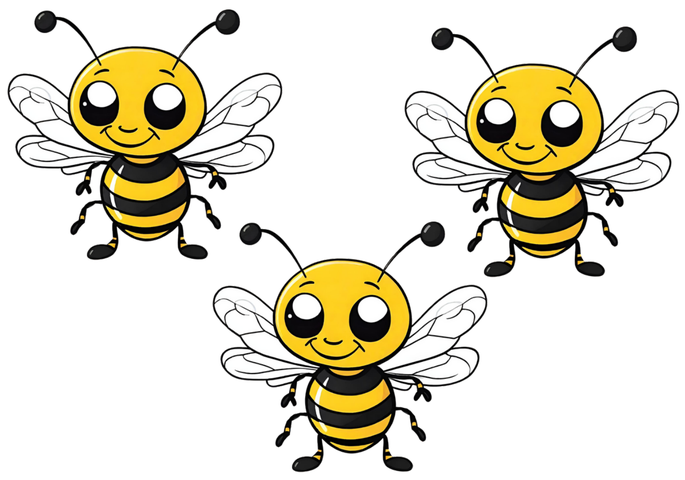

+

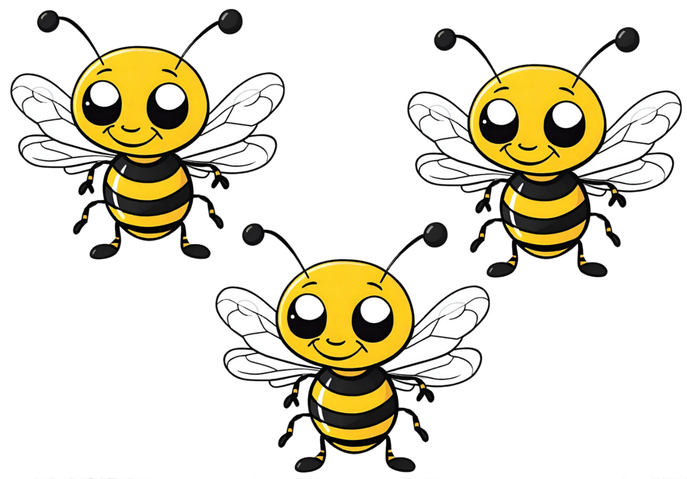

= ☐

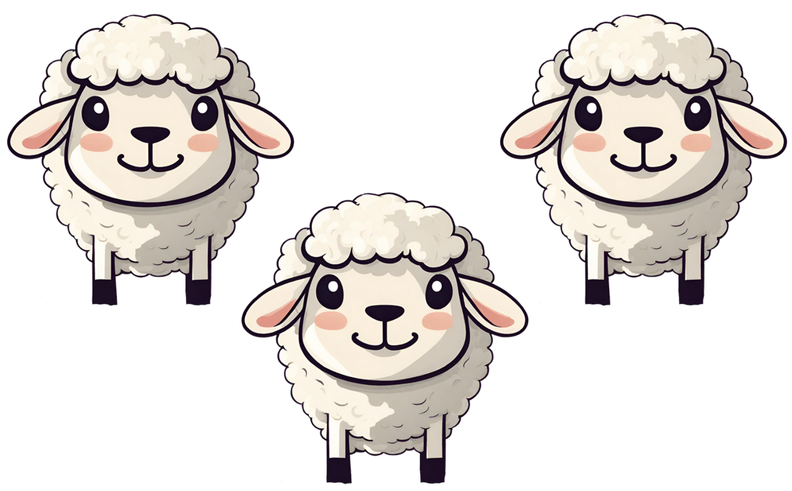

+

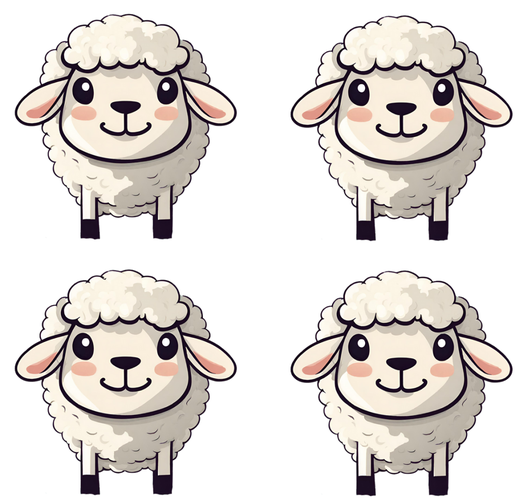

= ☐

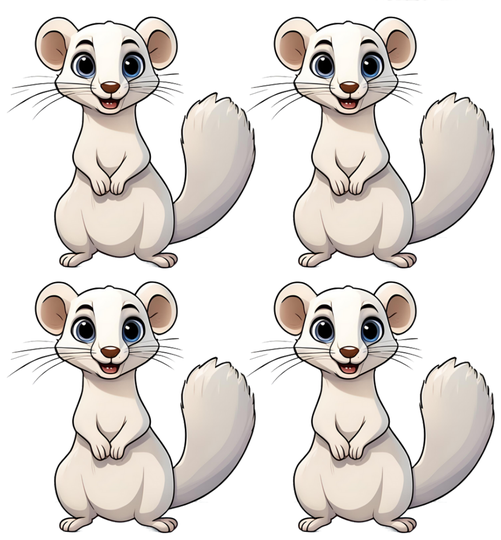

+

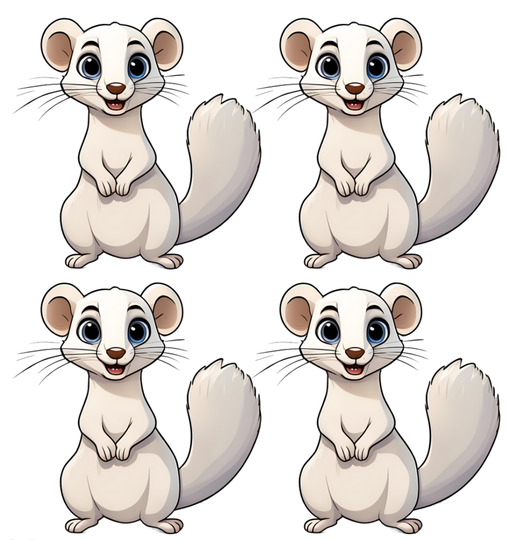

= ☐

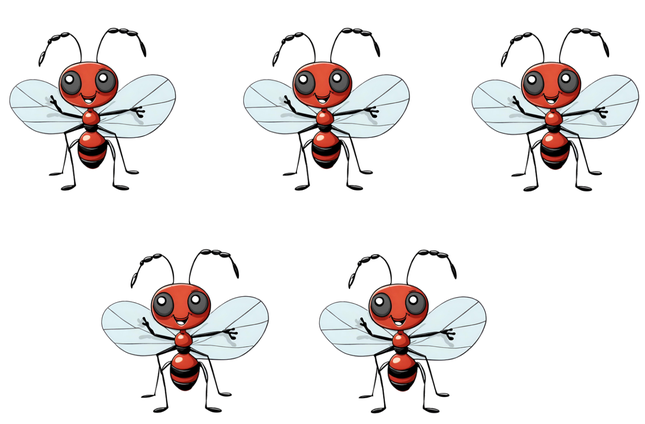

+

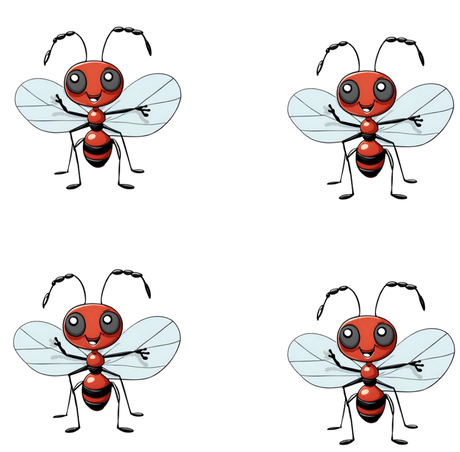

= ☐

©SmartStoatWorksheets.com